Final Term Progressive Assessment

幼儿数学
Nursery Maths

姓名 Name: _____

班级 Class: _____

/ 50

© Dickens Publishing Ltd

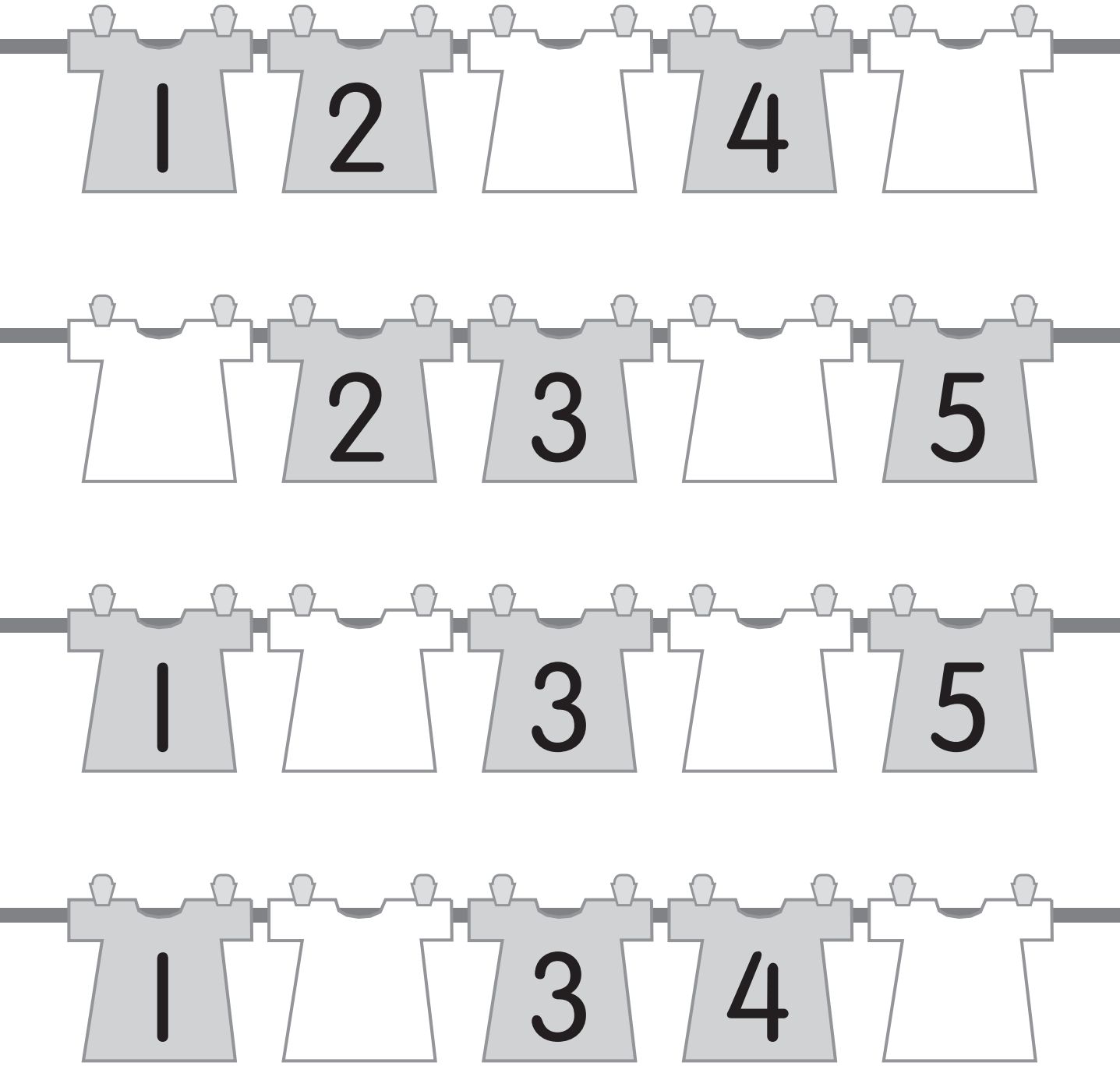

A. 缺少的数字是什么？写一写。

What are the missing numbers? Write.

/ 8

© Dickens Publishing Ltd

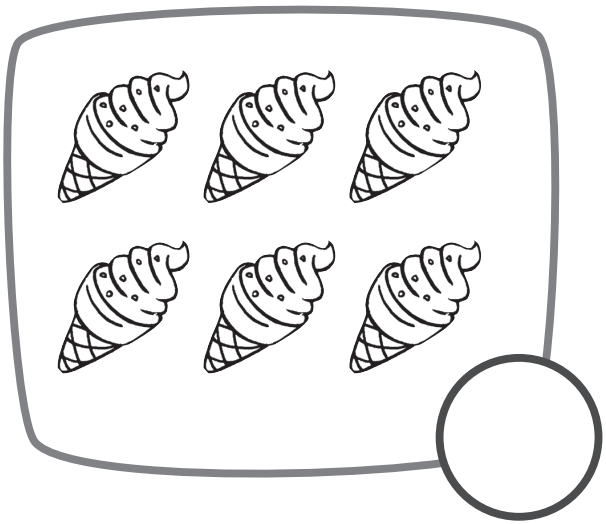

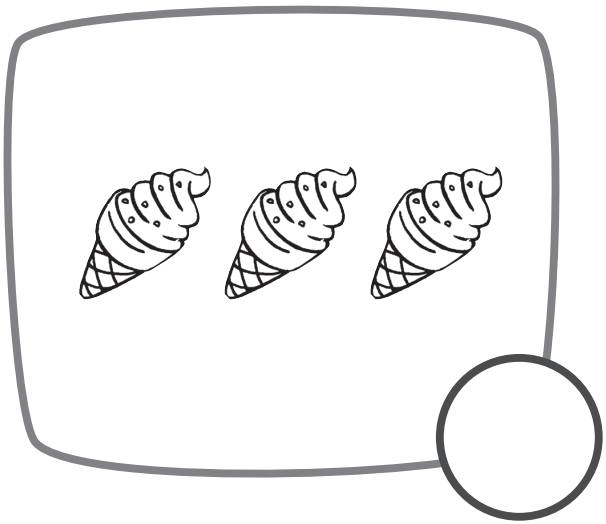

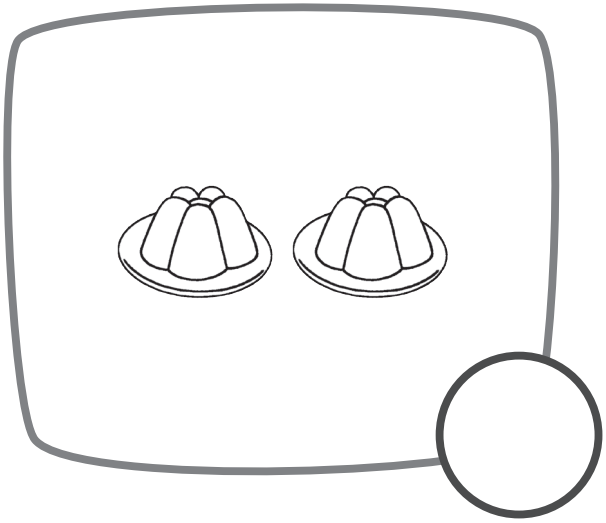

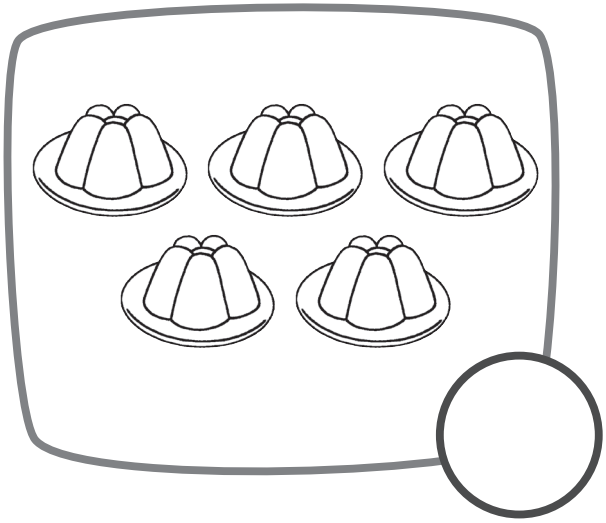

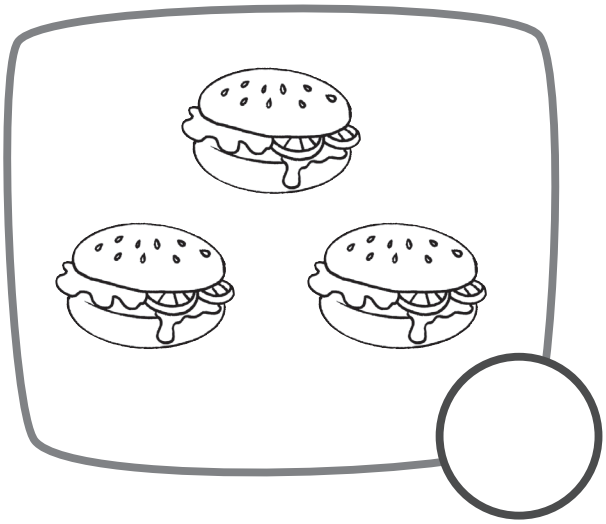

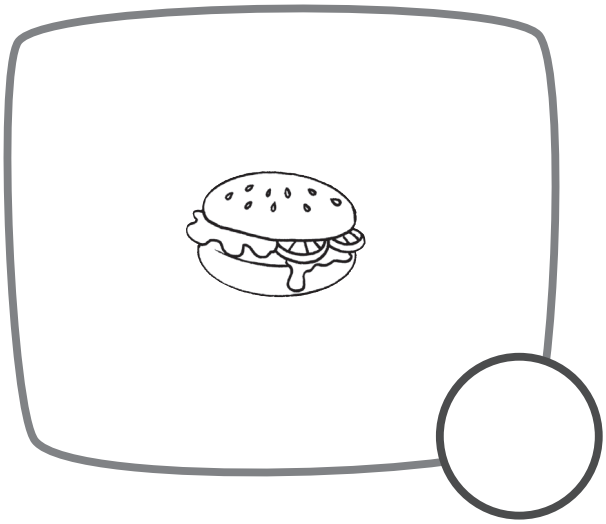

B. 哪一组的东西比较多？打（√）。
Which set has more things?
Put a tick (√).

/ 6

© Dickens Publishing Ltd

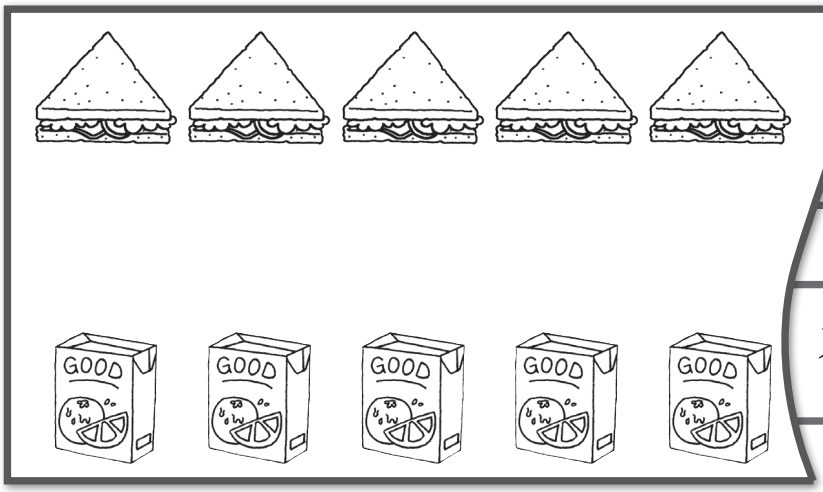

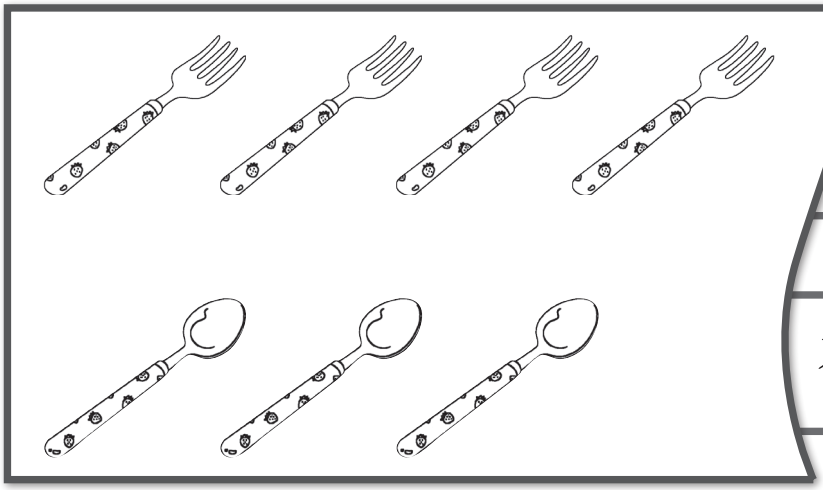

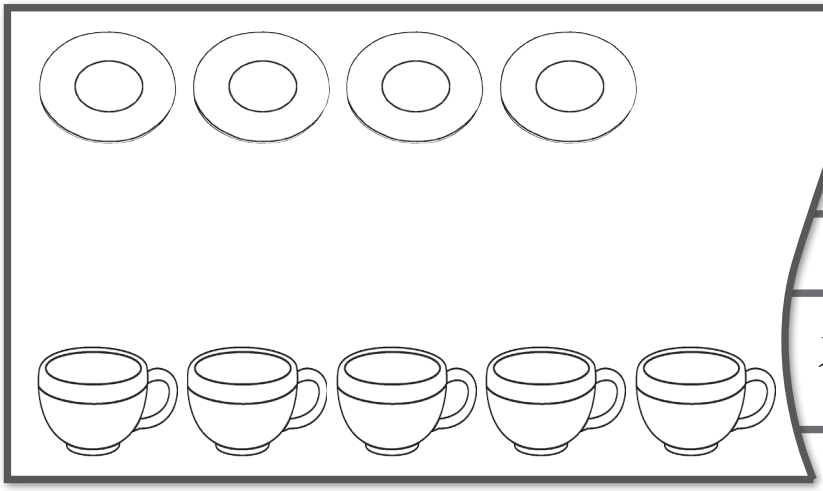

C. 一个对一个连起来。然后，为正确答案上色。

Match one to one. Then, colour the correct answer.

/ 6

相等 equal

不相等 not equal

相等 equal

不相等 not equal

相等 equal

不相等 not equal

© Dickens Publishing Ltd

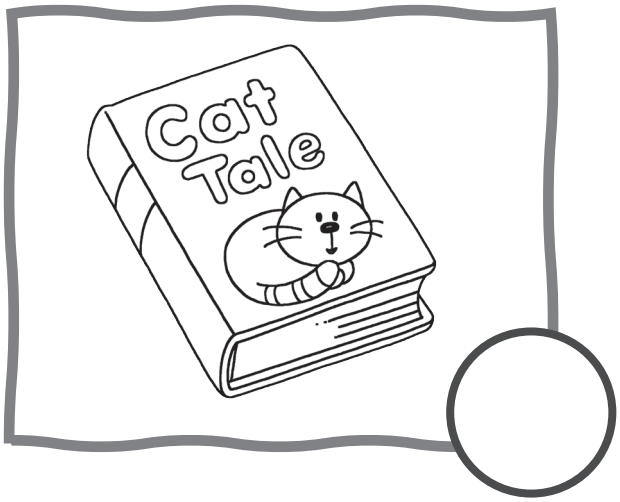

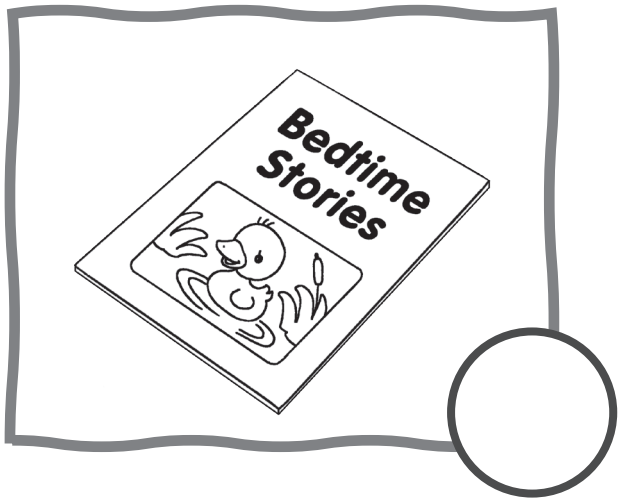

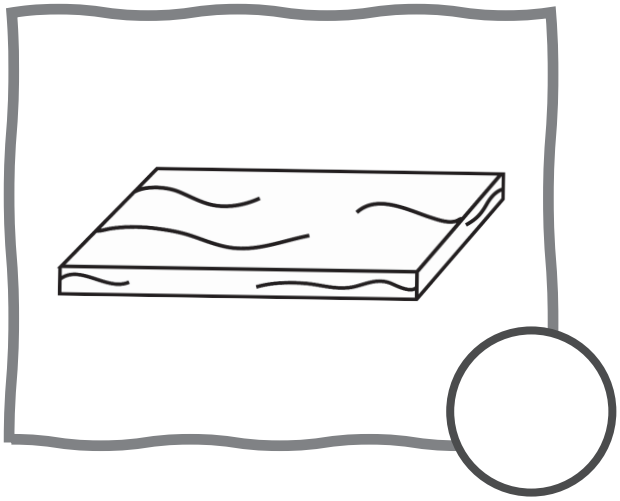

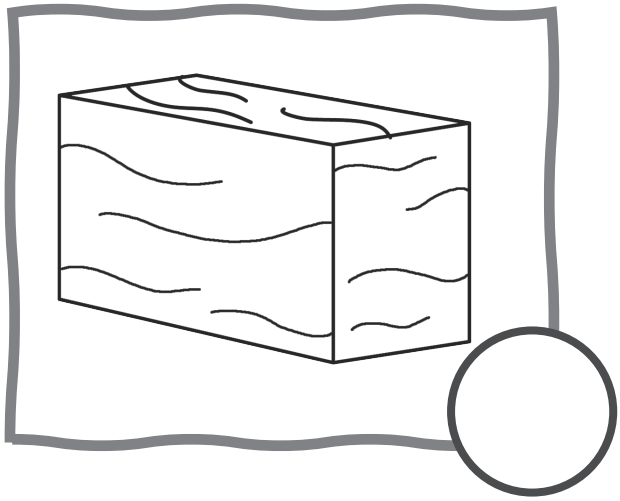

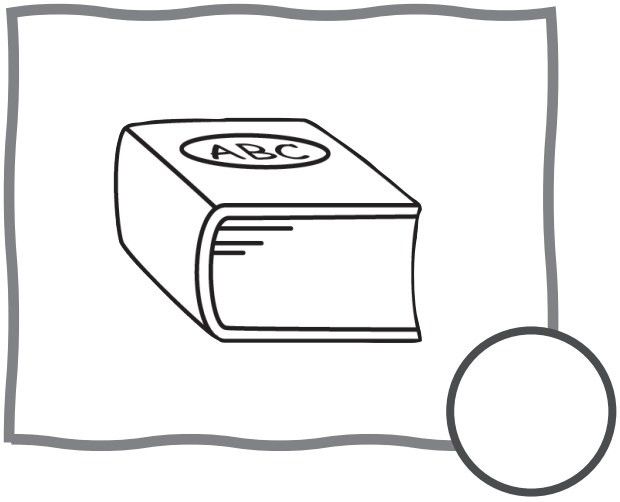

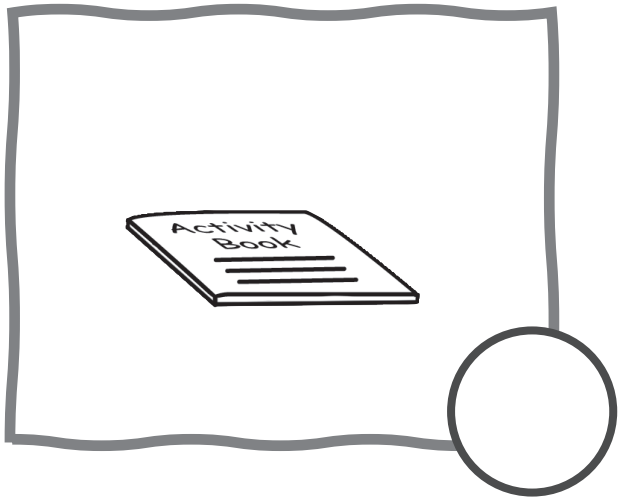

D. 画（×）厚的东西。

Cross out (×) the one that is thick.

/ 6

© Dickens Publishing Ltd

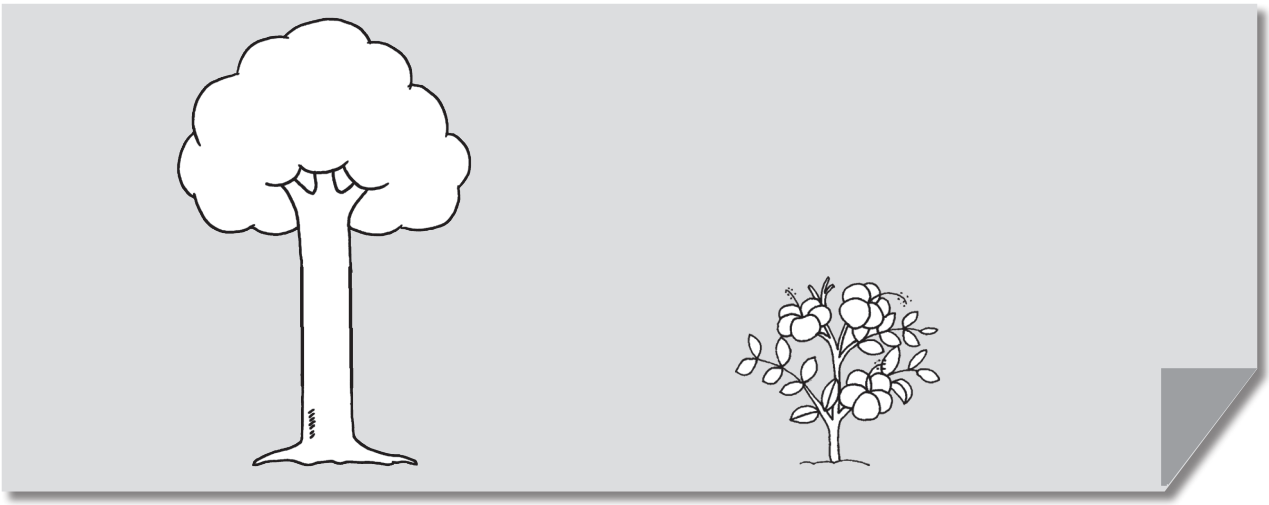

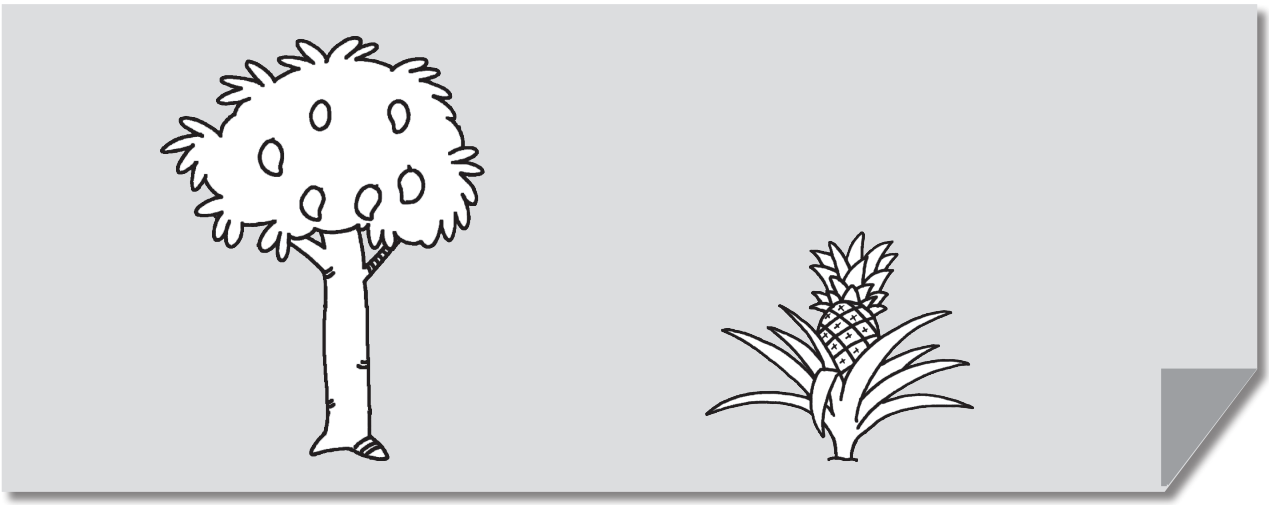

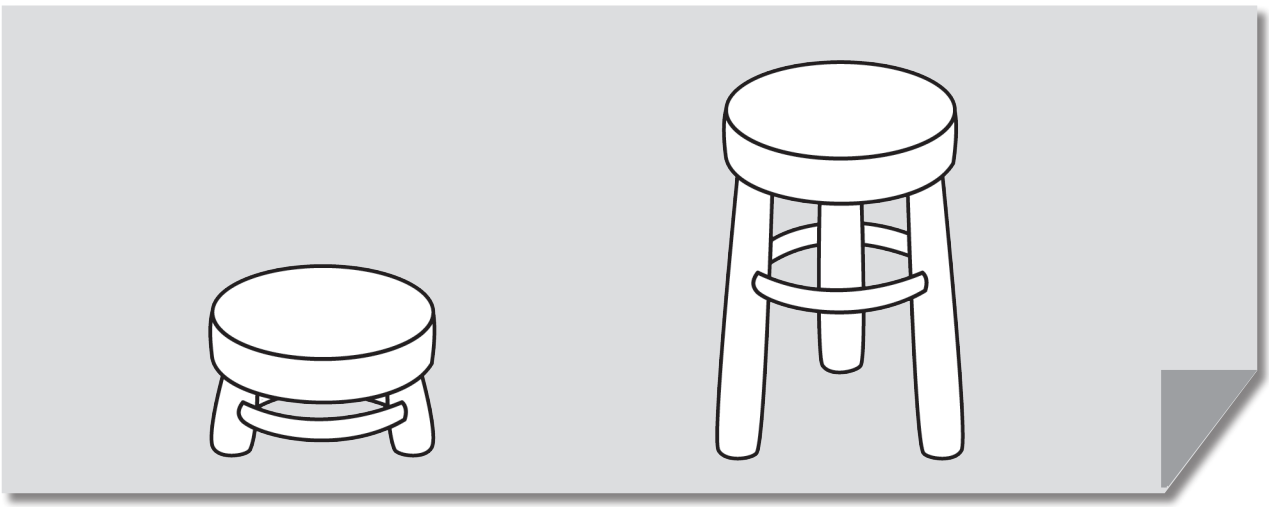

E. 哪个矮？圈一圈。

Which one is short? Circle.

/ 6

© Dickens Publishing Ltd

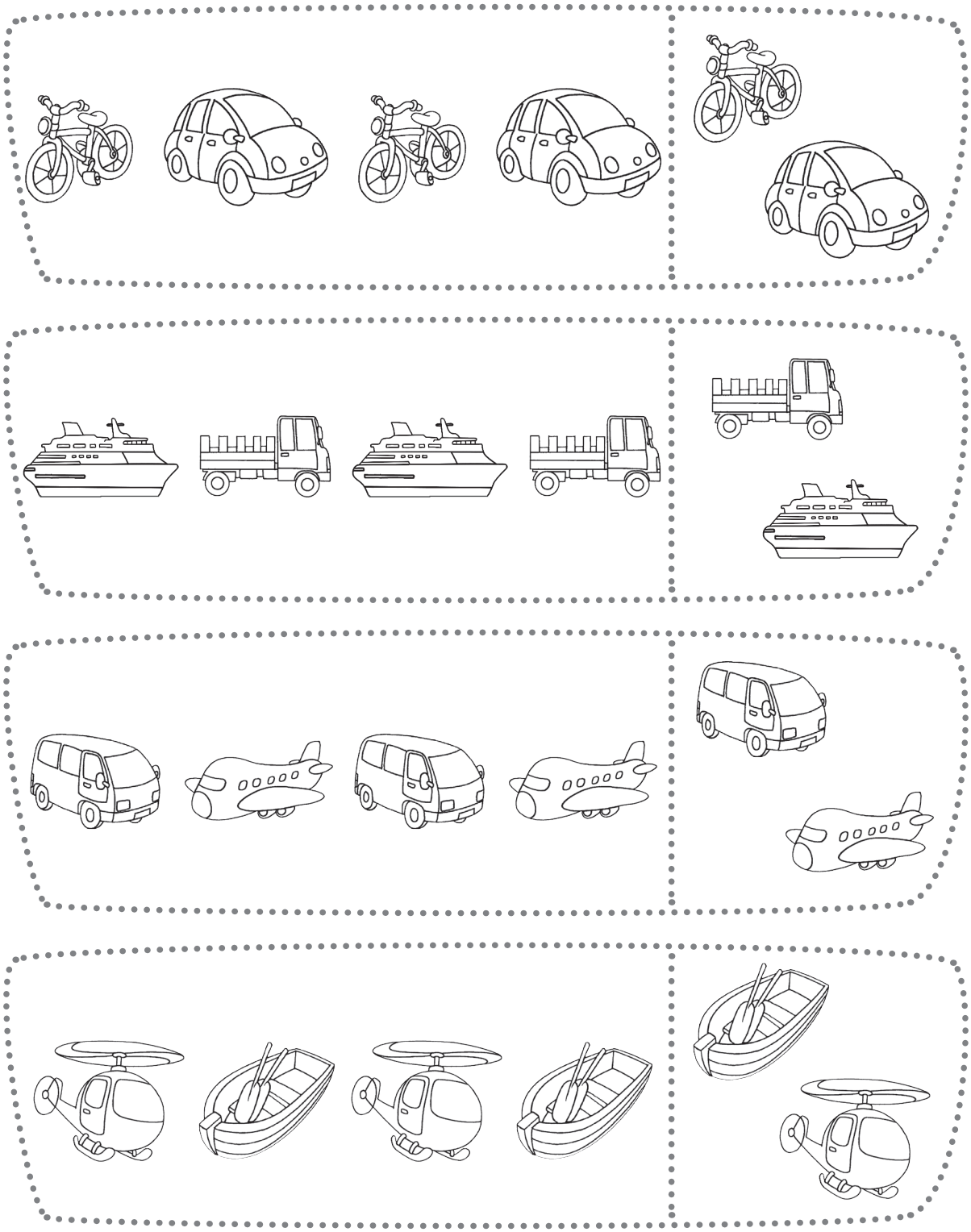

F. 完成每个模式。为下一个东西上色。

Complete each pattern. Colour the one that comes next.

/ 8

© Dickens Publishing Ltd

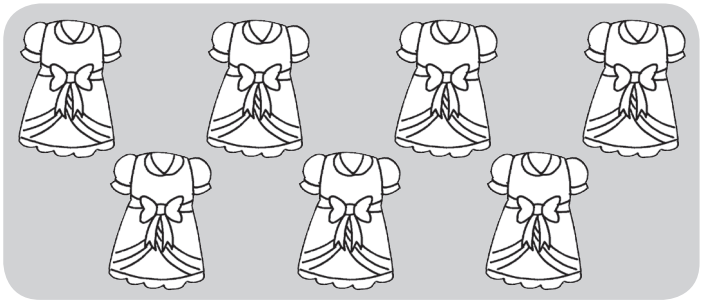

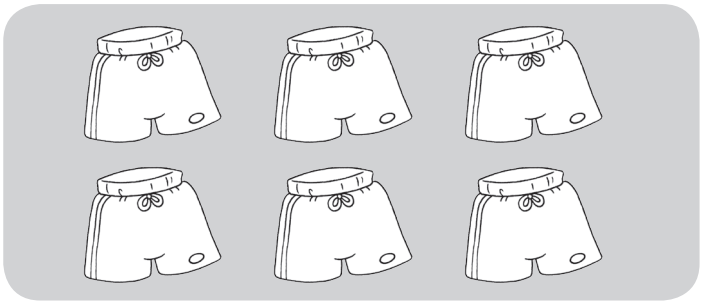

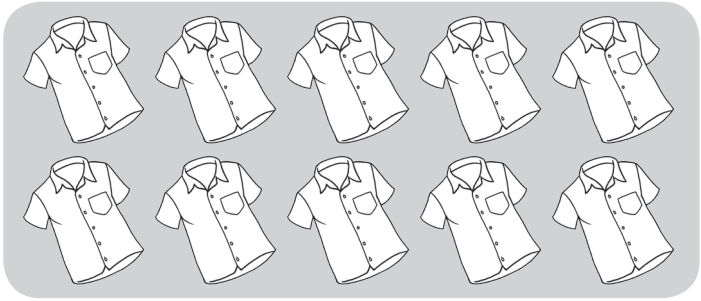

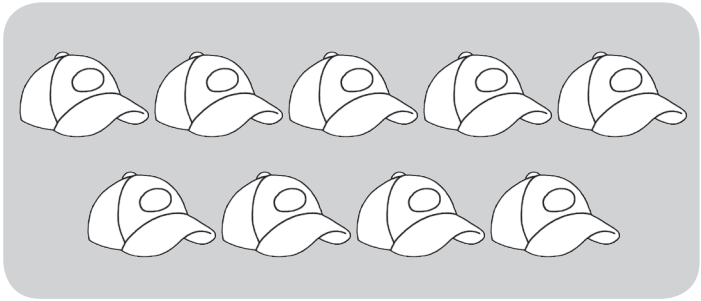

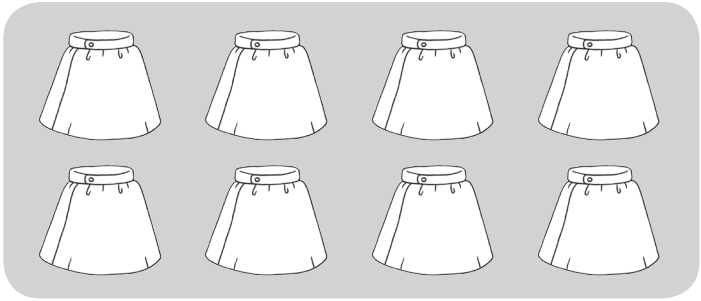

G. 数一数衣服数量。连一连。

Count the items of clothing. Match.

/10

6

7

8

9

10

© Dickens Publishing Ltd