Midterm Progressive Assessment

KI Maths

Name: _____

Class: _____

/100

© Dickens Publishing Ltd

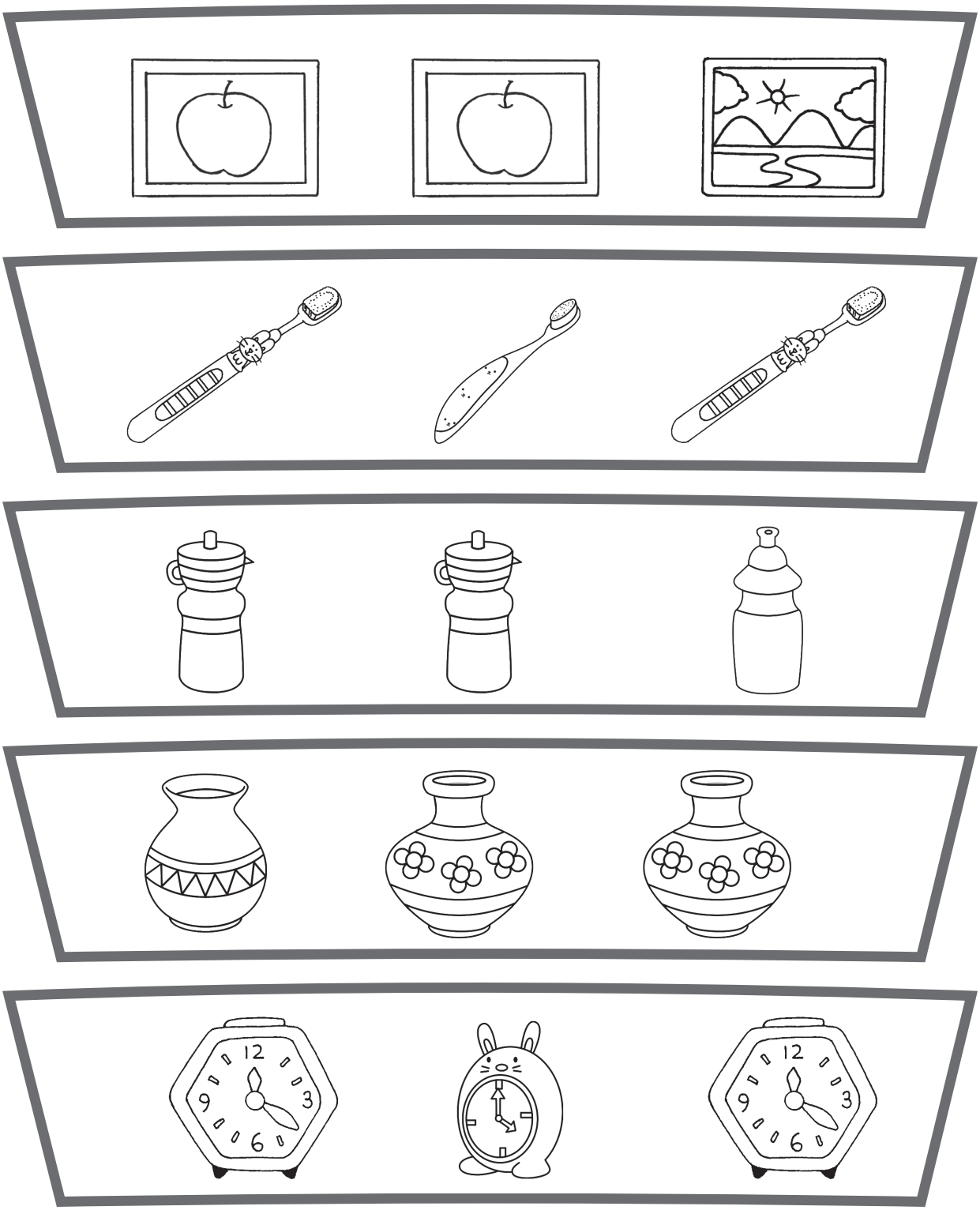

A. Circle the ones that are the same in each group. Then, cross out (x) the one that is not the same.

/10

© Dickens Publishing Ltd

B. Which things go together?
Match correctly.

4

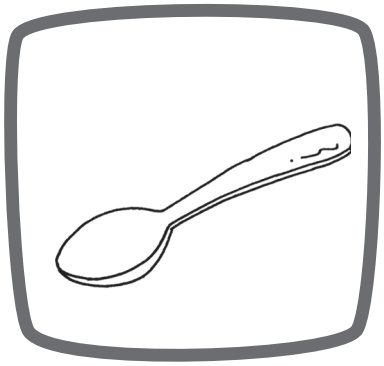

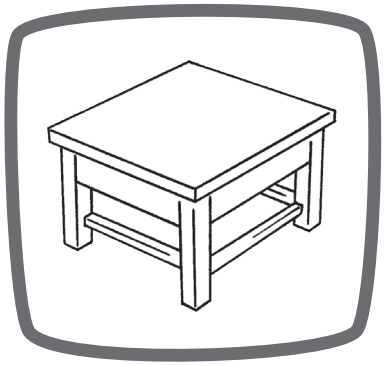

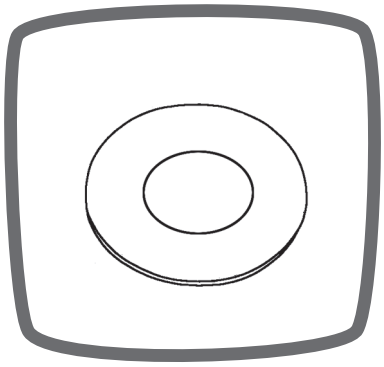

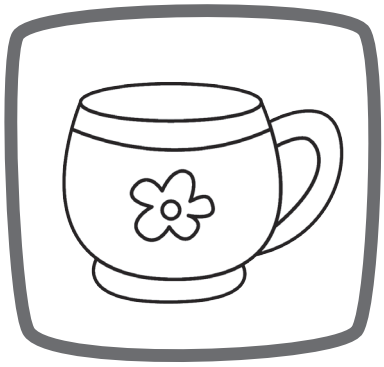

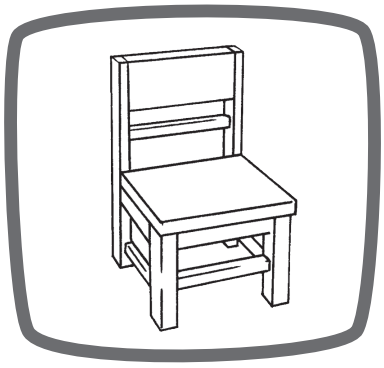

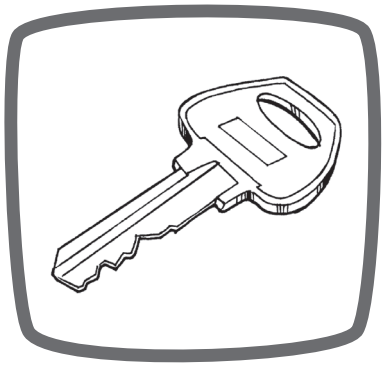

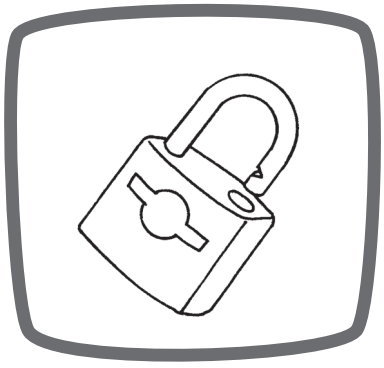

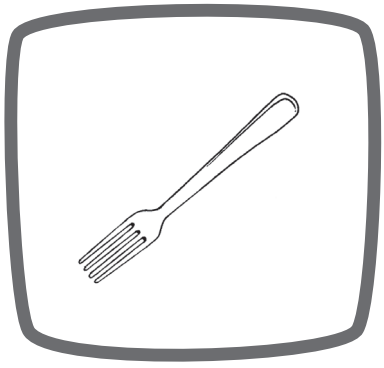

© Dickens Publishing Ltd

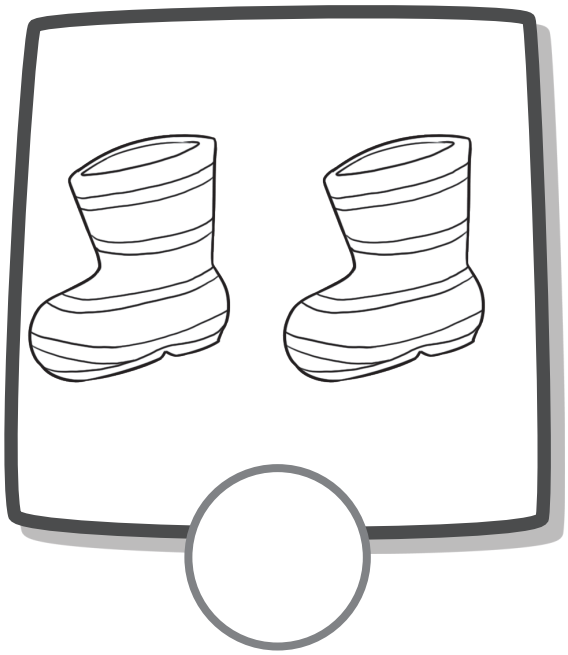

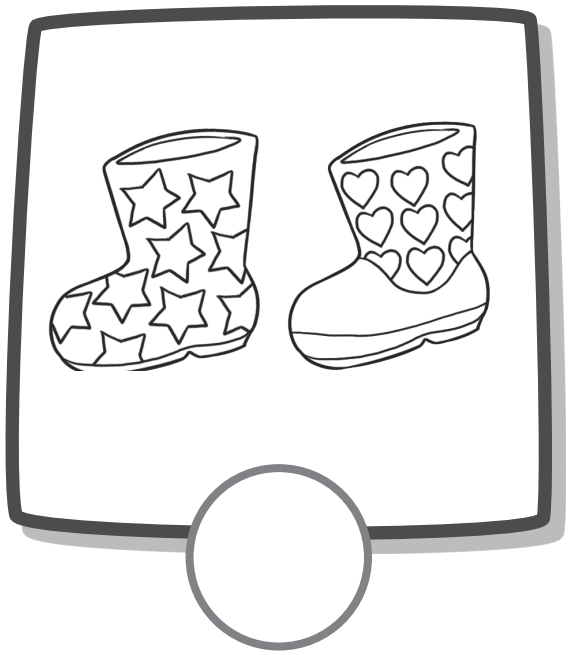

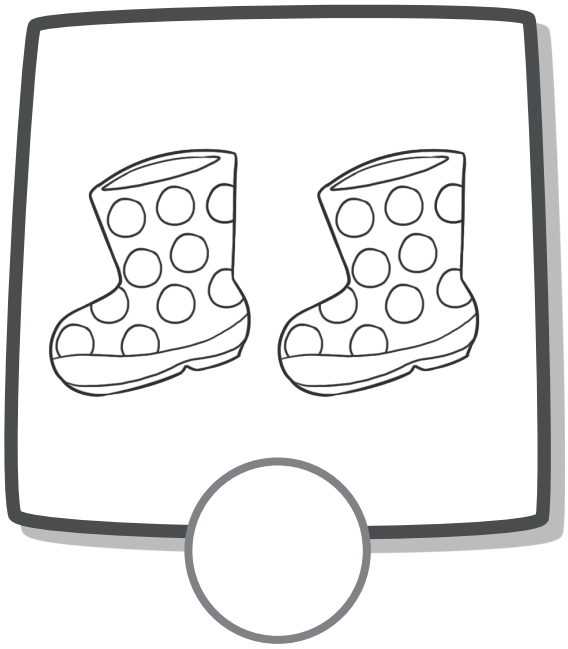

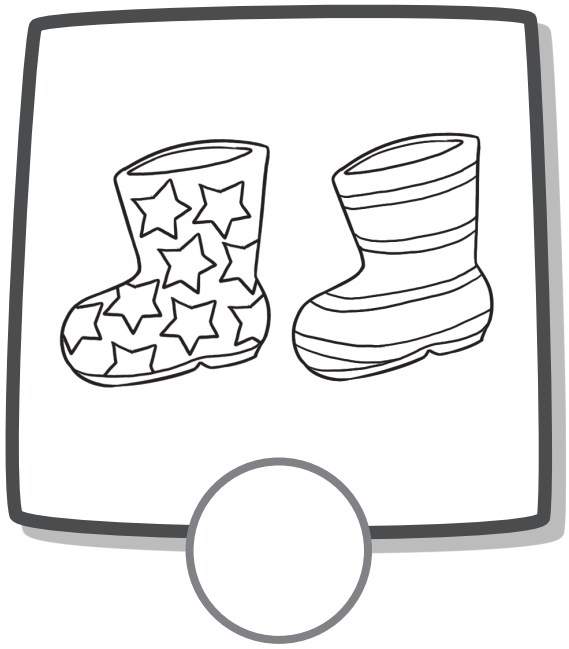

C. Do the things come in pairs?
Colour the circle if `Yes'.

/10

© Dickens Publishing Ltd

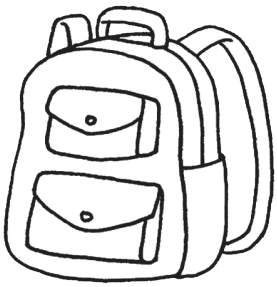

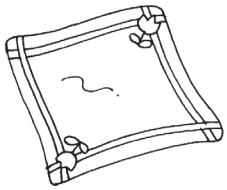

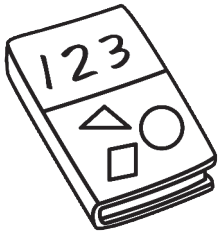

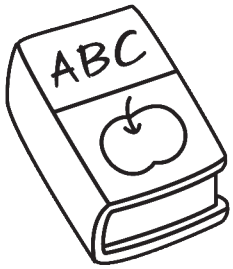

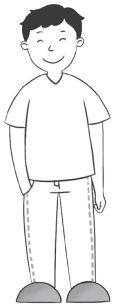

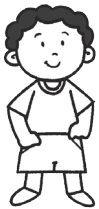

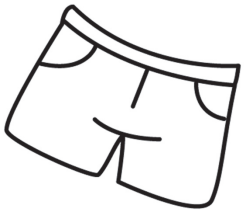

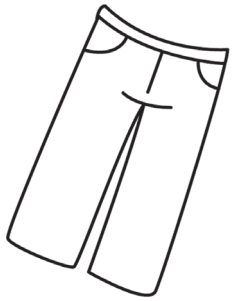

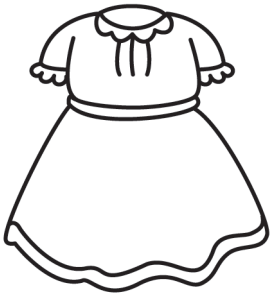

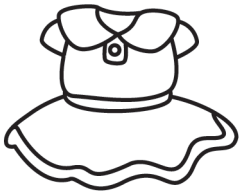

D. Match correctly.

/10

big

small

thick

thin

tall

short

long

short

big

small

© Dickens Publishing Ltd

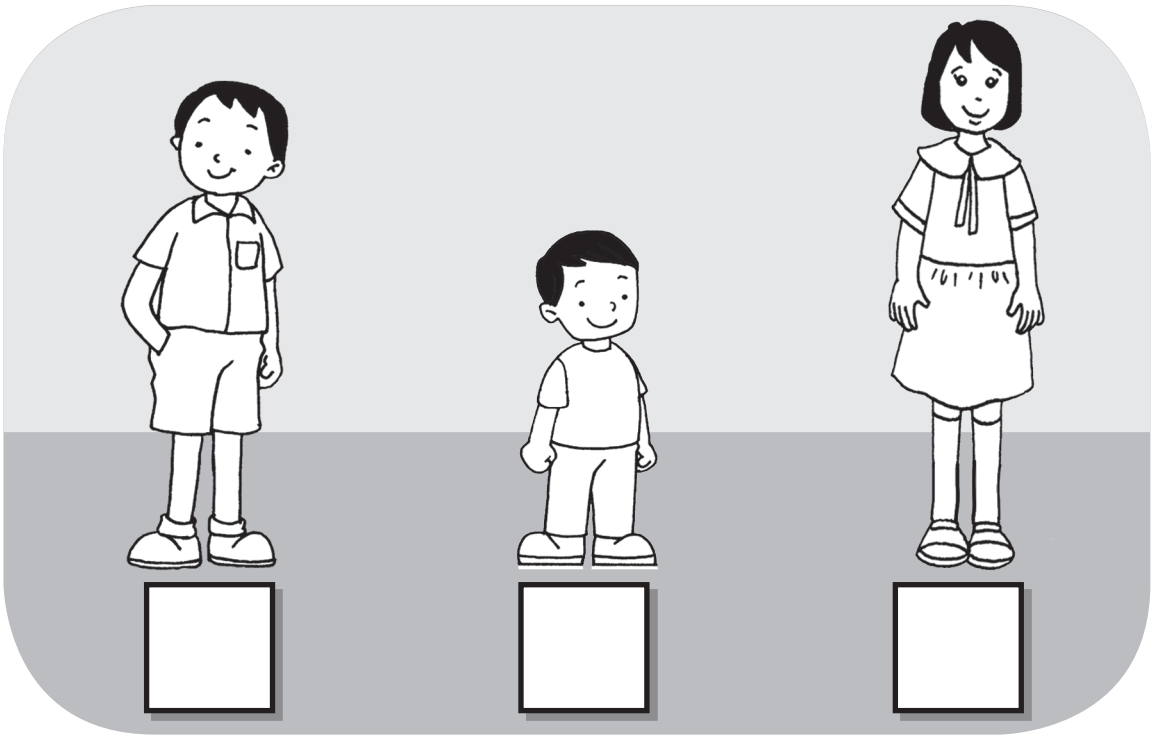

E. Arrange the people from the shortest to the tallest.
Write 1, 2 or 3 in each box.

/ 3

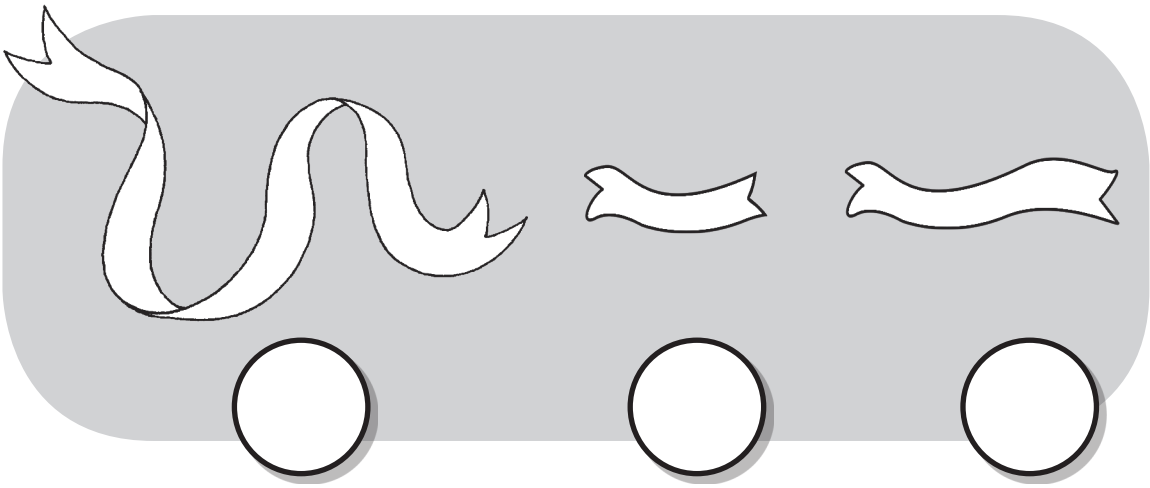

F. Arrange the pencils from the longest to the shortest.
Write 1, 2, or 3 in each circle.

/ 3

© Dickens Publishing Ltd

G. Look at the numbers given.
Cross out (x) the extra things to show the numbers.

/10

3

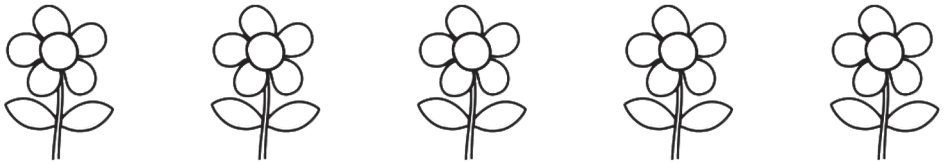

2

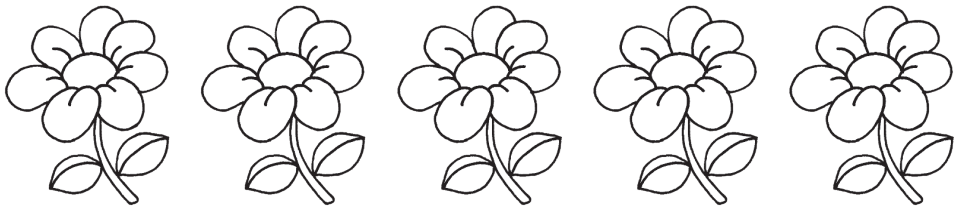

5

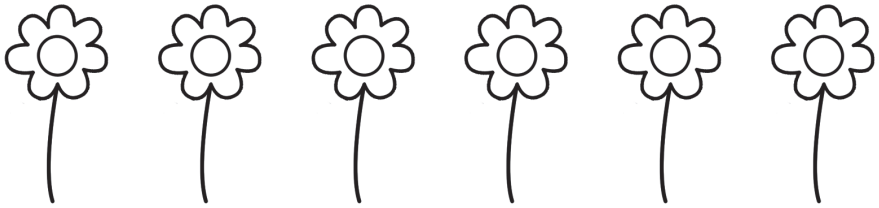

1

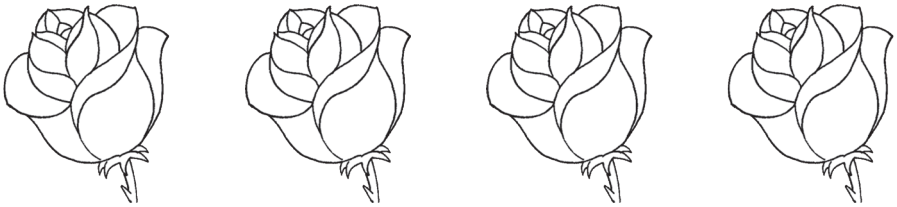

4

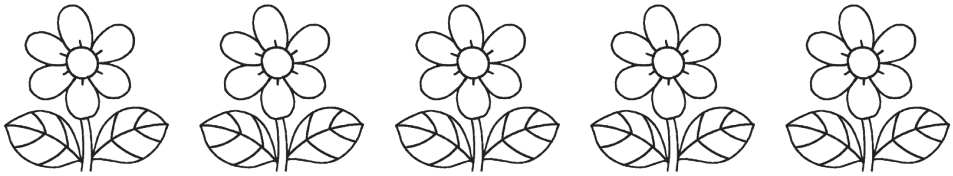

© Dickens Publishing Ltd

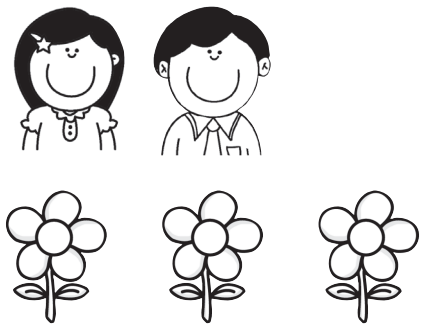

H. Match one to one. Then, underline the correct answer.

/ 8

equal

not equal

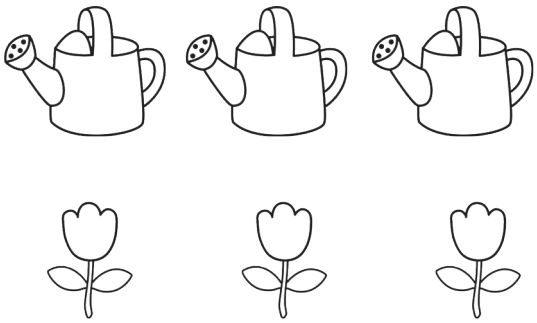

equal

not equal

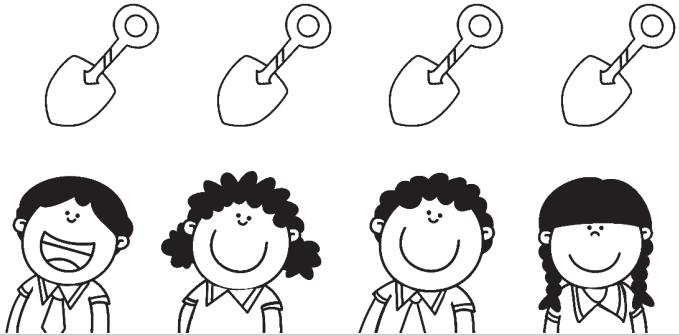

equal

not equal

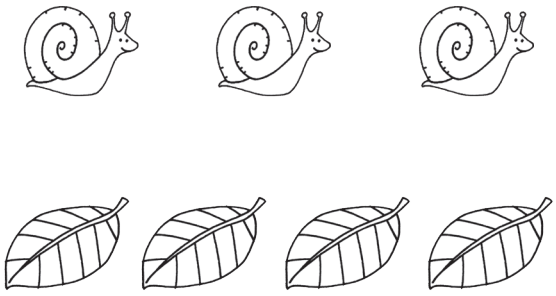

equal

not equal

© Dickens Publishing Ltd

I.

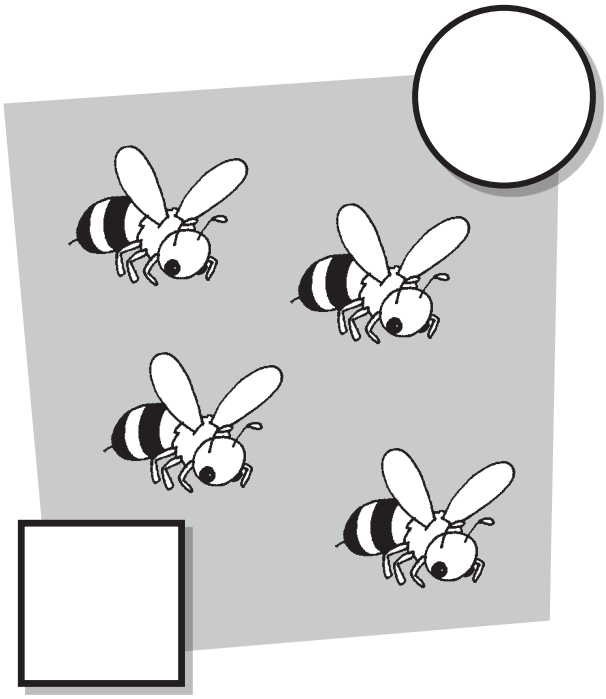

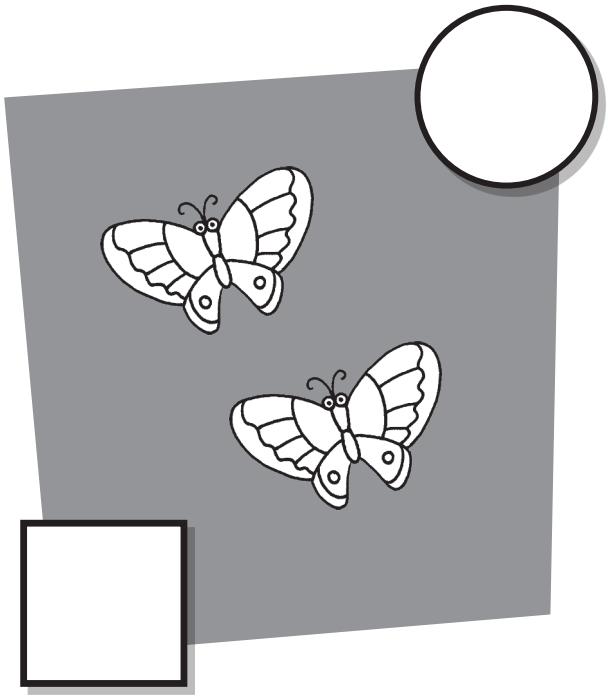

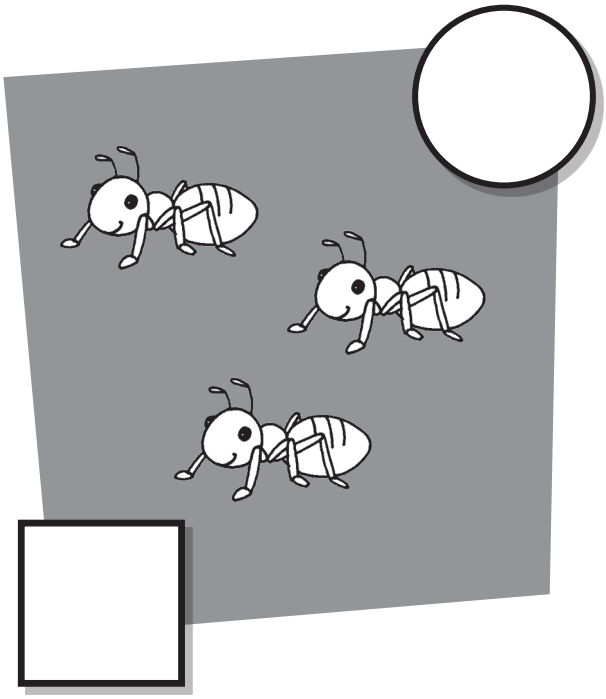

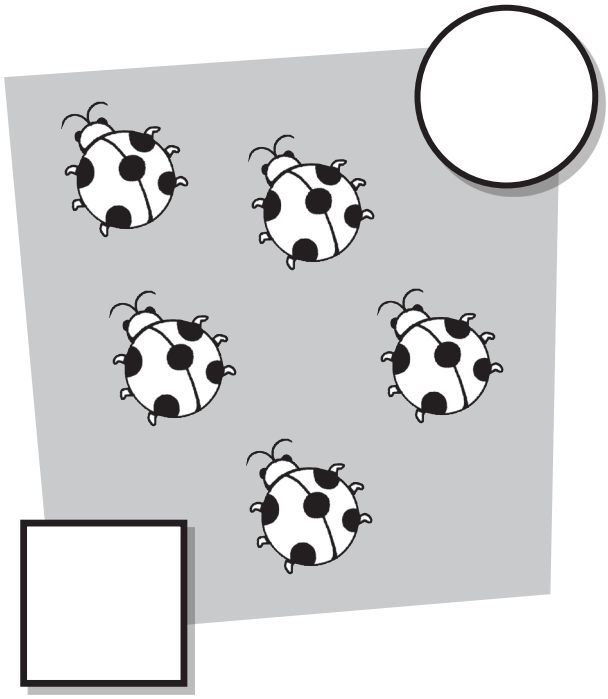

Count and write the number in each circle. Which set has more? Write `M' in the box. Which set has less? Write `L' in the box.

/ 8

© Dickens Publishing Ltd

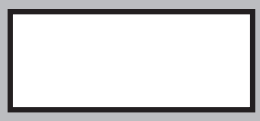

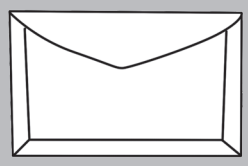

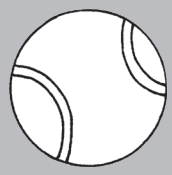

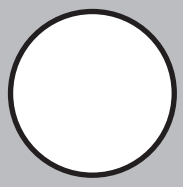

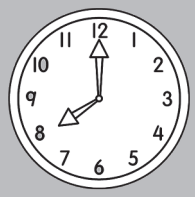

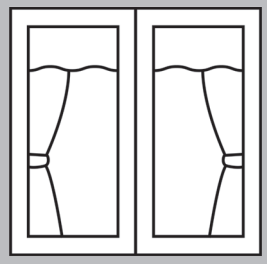

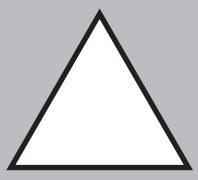

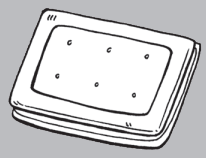

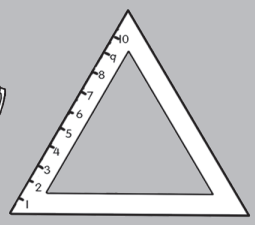

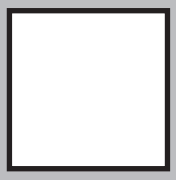

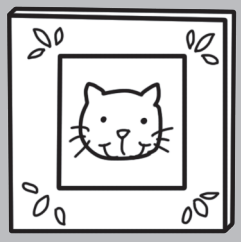

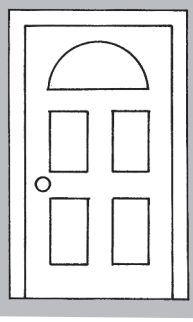

J. What are the shapes given? Colour the names. Then, circle the things that are of the given shapes.

/ 8

square

rectangle

circle

triangle

rectangle

triangle

square

rectangle

© Dickens Publishing Ltd

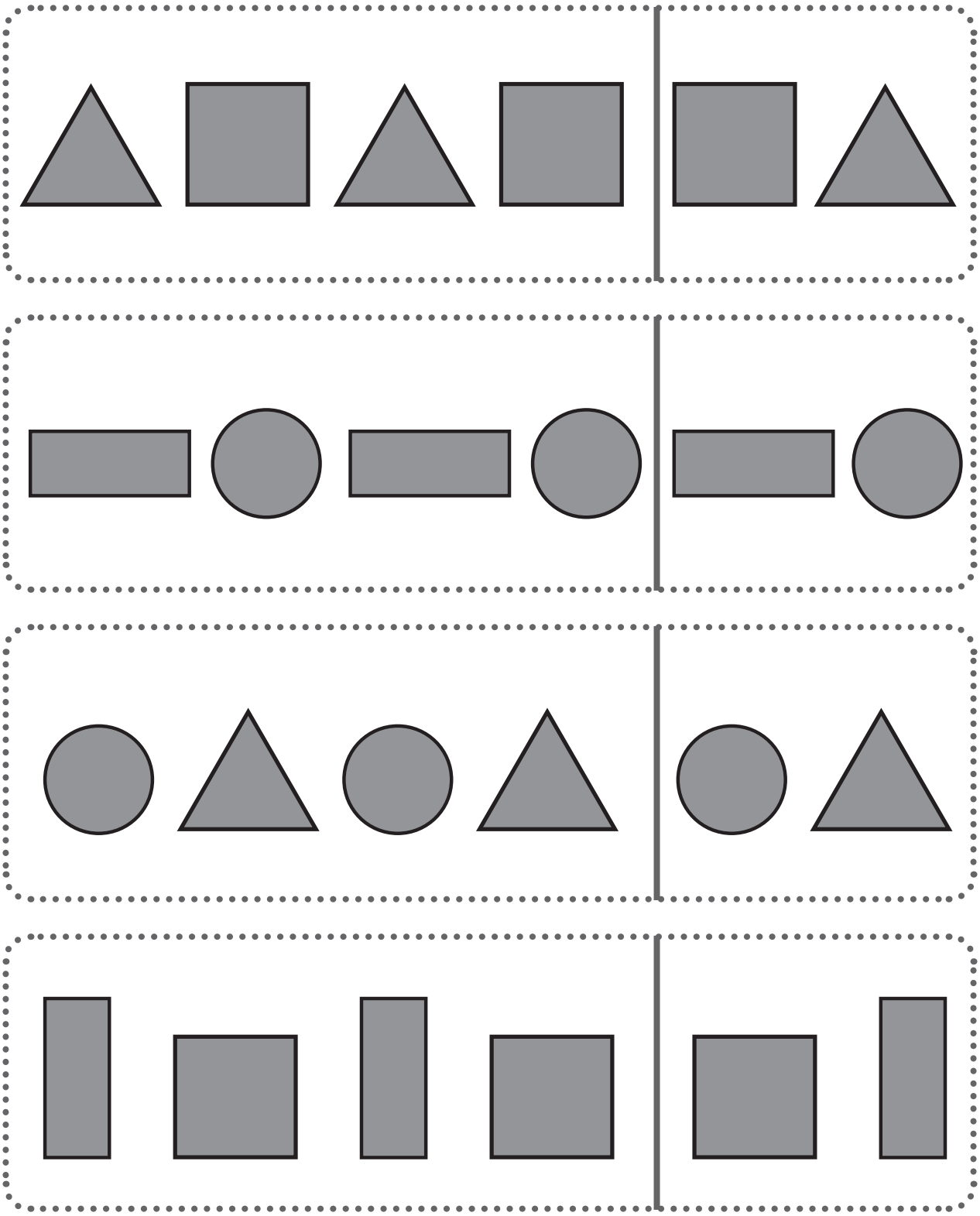

K. Complete each pattern. Circle the one that comes next.

/ 8

© Dickens Publishing Ltd

L. Count and trace the correct numbers.

/5

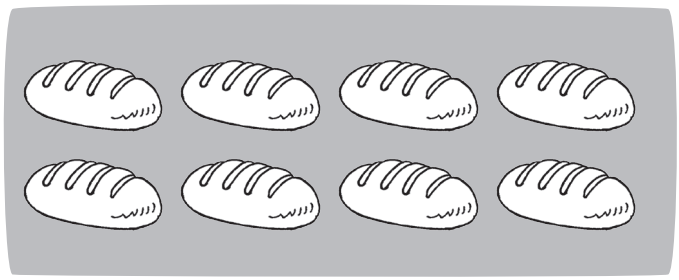

7 8

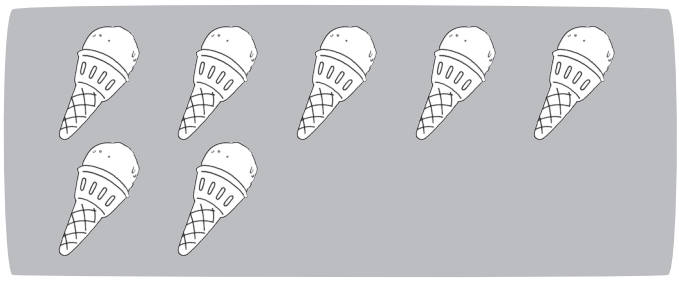

6 7

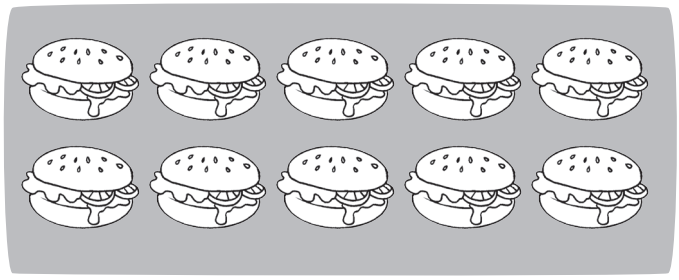

9 10

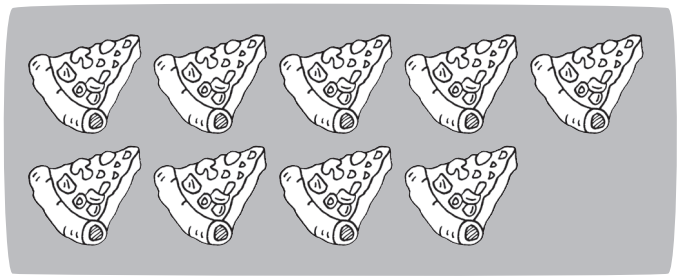

8 9

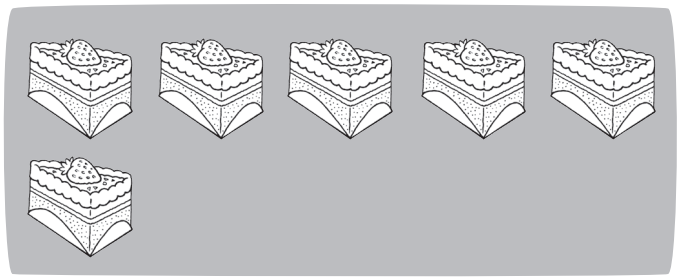

6 7

© Dickens Publishing Ltd

M. Circle the correct number of things based on the number given.

/ 5

10

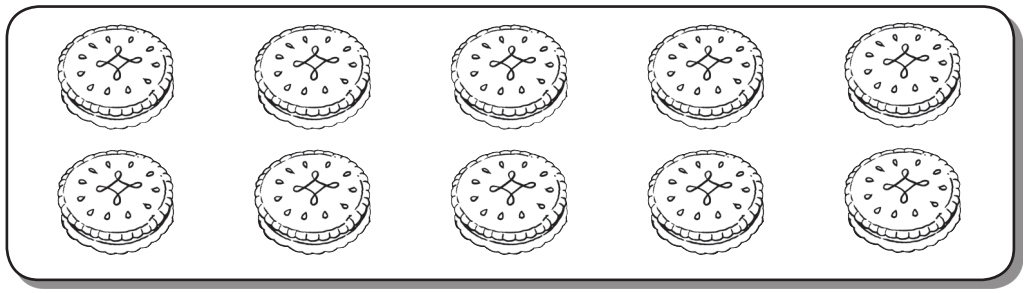

7

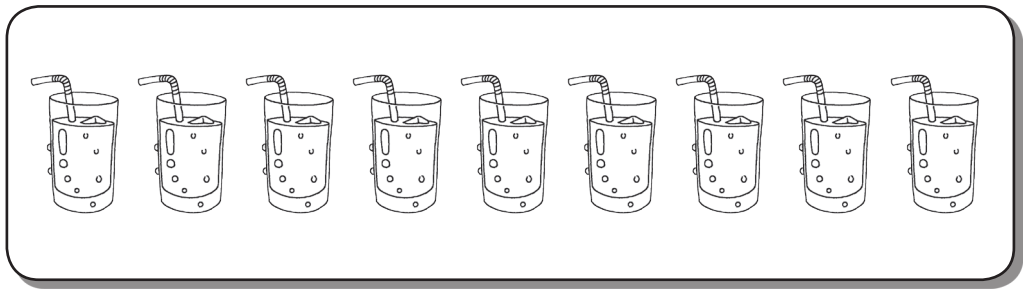

6

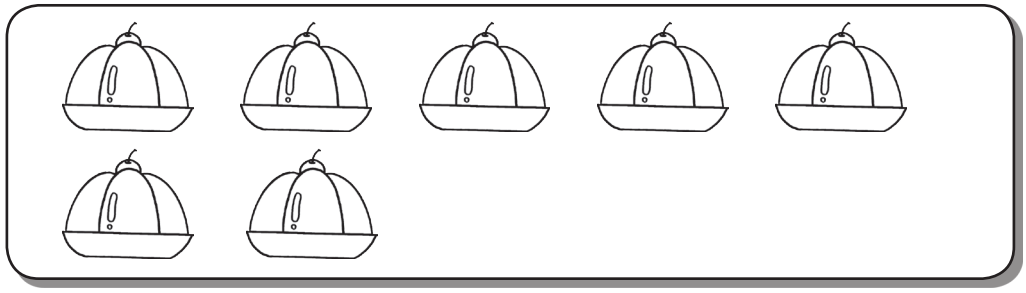

9

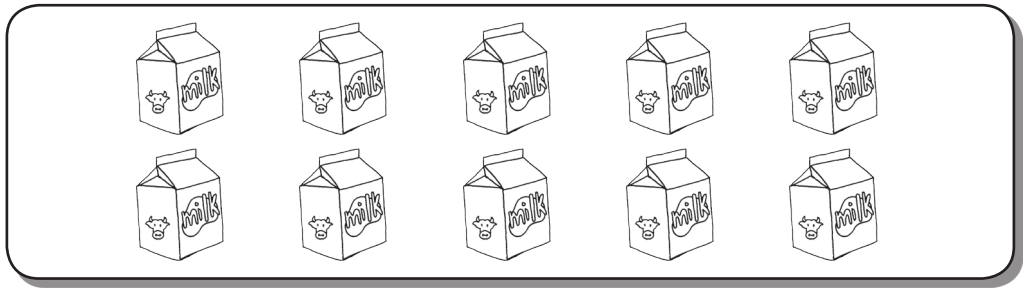

8

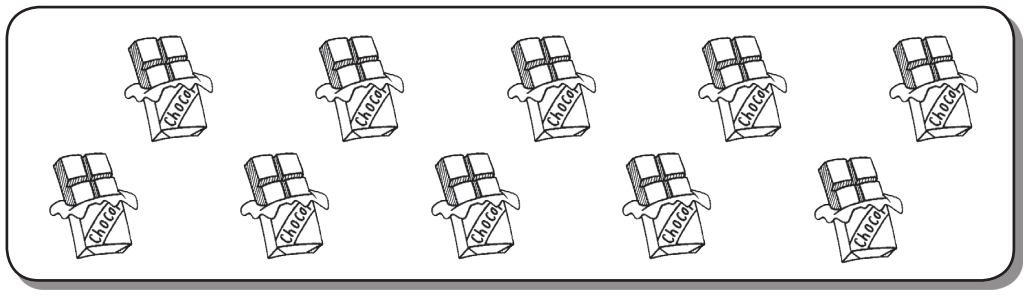

© Dickens Publishing Ltd

N. What number comes next? Write.

/ 4

9	
8	
6	
0	

O. What number comes before? Write.

/ 4

	5
	8
	6
	10

© Dickens Publishing Ltd