Midterm Progressive Assessment

KI 数学
KI Maths

姓名 Name: _____

班级 Class: _____

/100

© Dickens Publishing Ltd

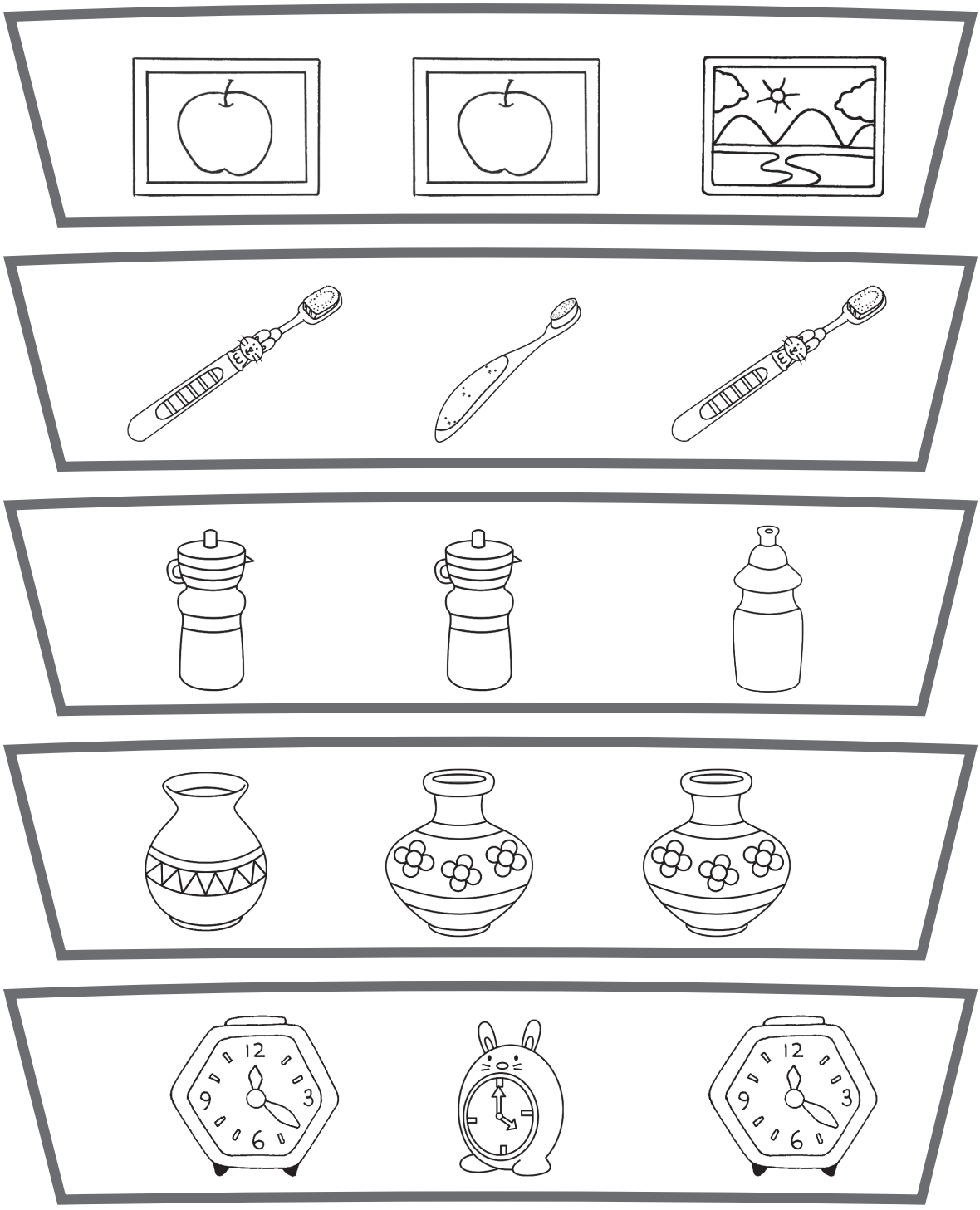

A. 圈出每组中相同的东西。然后，画（×）不相同的东西。

Circle the ones that are the same in each group. Then, cross out (×) the one that is not the same.

/10

© Dickens Publishing Ltd

B. 哪些东西是相关的？连一连。

Which things go together? Match correctly.

4

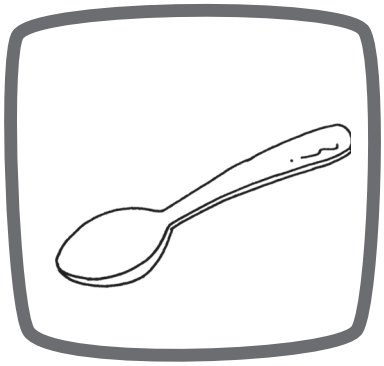

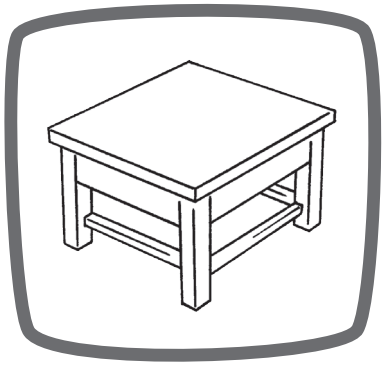

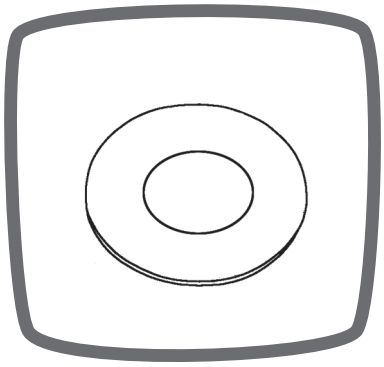

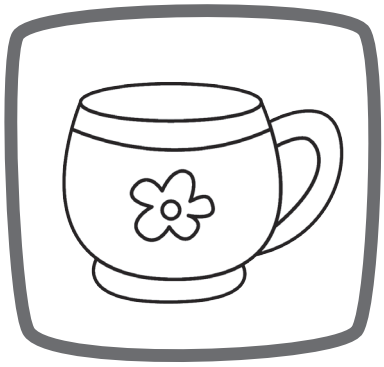

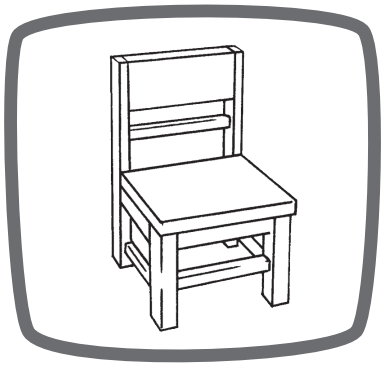

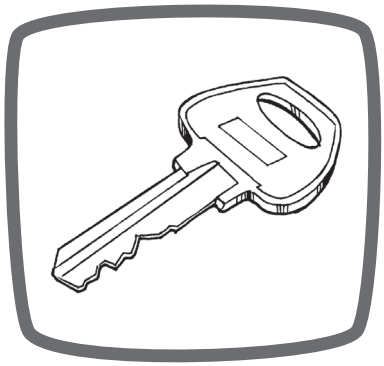

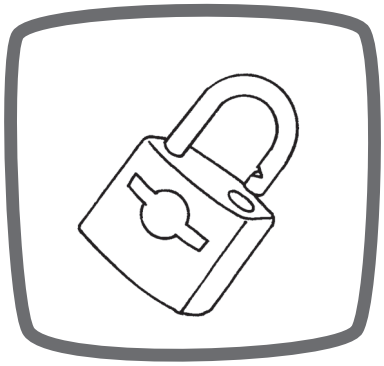

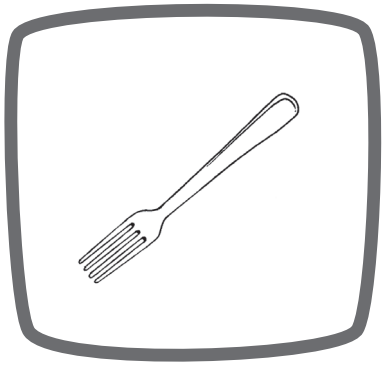

© Dickens Publishing Ltd

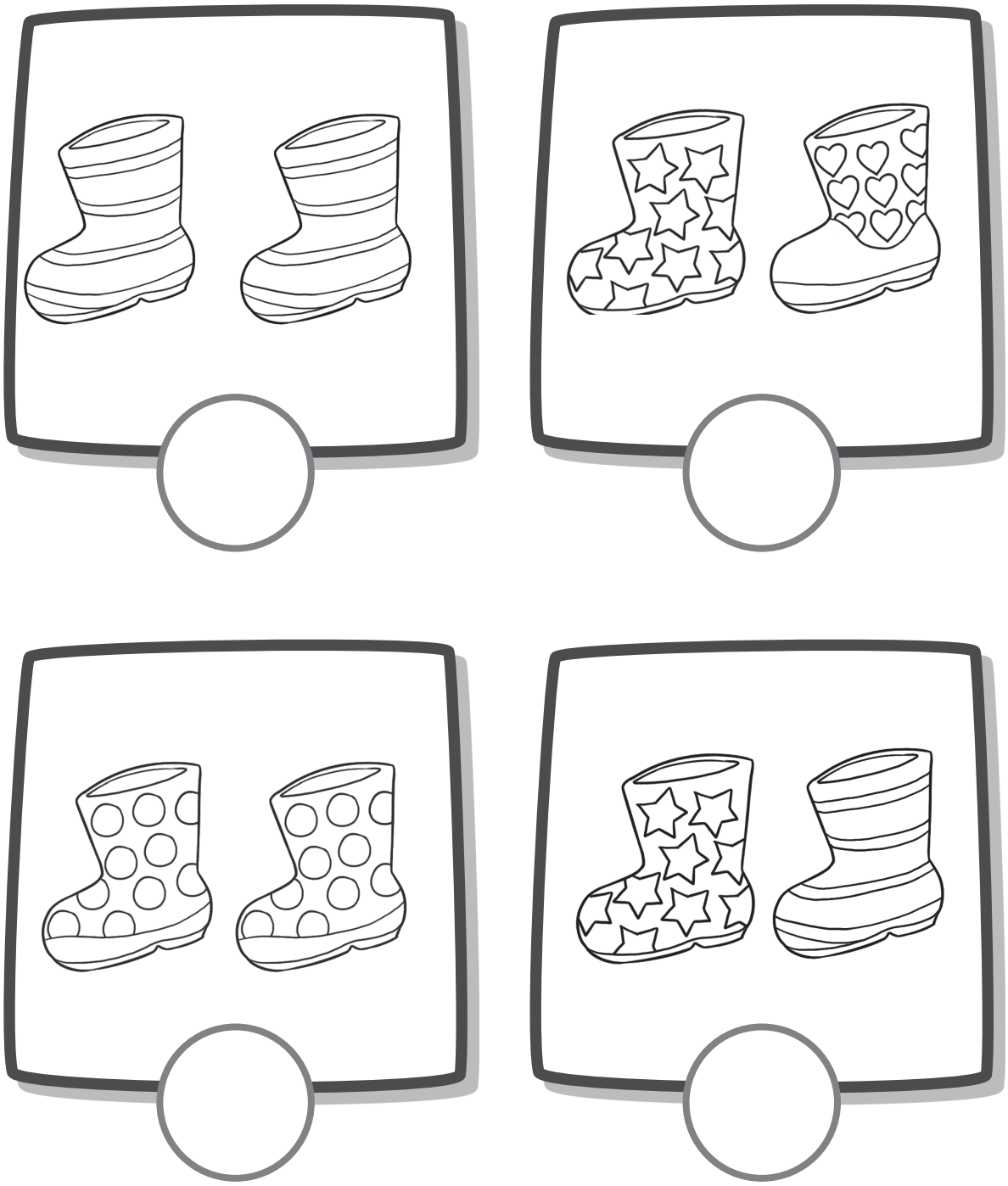

C. 这些东西是成双的吗？如果“是”，为圆圈上色。

Do the things come in pairs? Colour the circle if 'Yes'.

/10

© Dickens Publishing Ltd

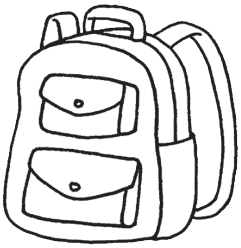

D. 连一连。

Match correctly.

/10

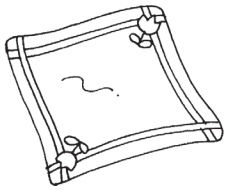

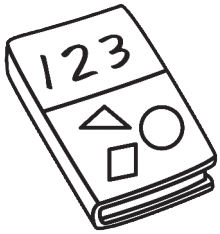

大 big

小 small

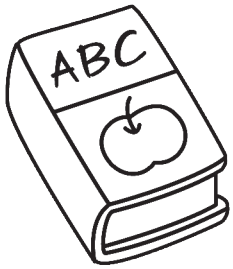

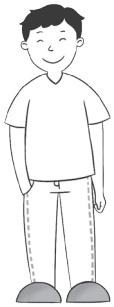

厚 thick

薄 thin

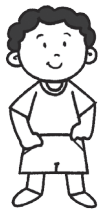

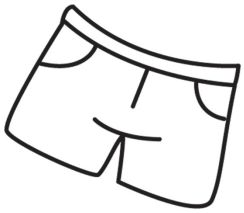

高 tall

矮 short

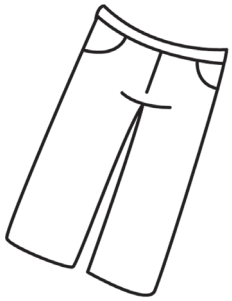

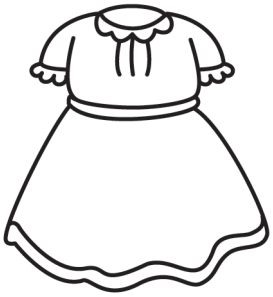

长 long

短 short

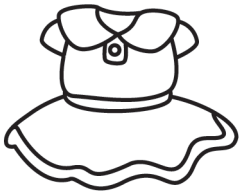

大 big

小 small

© Dickens Publishing Ltd

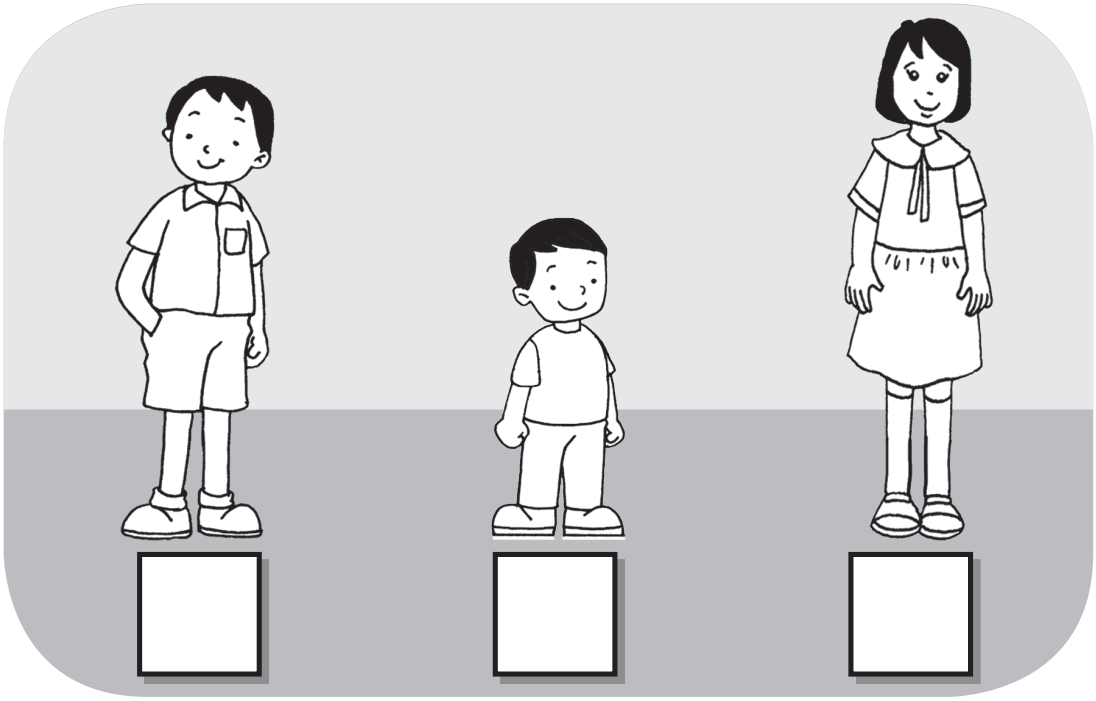

E. 将他们从最矮到最高排列。在每个空格中写下 1、2 或 3。

Arrange the people from the shortest to the tallest. Write 1, 2 or 3 in each box.

/ 3

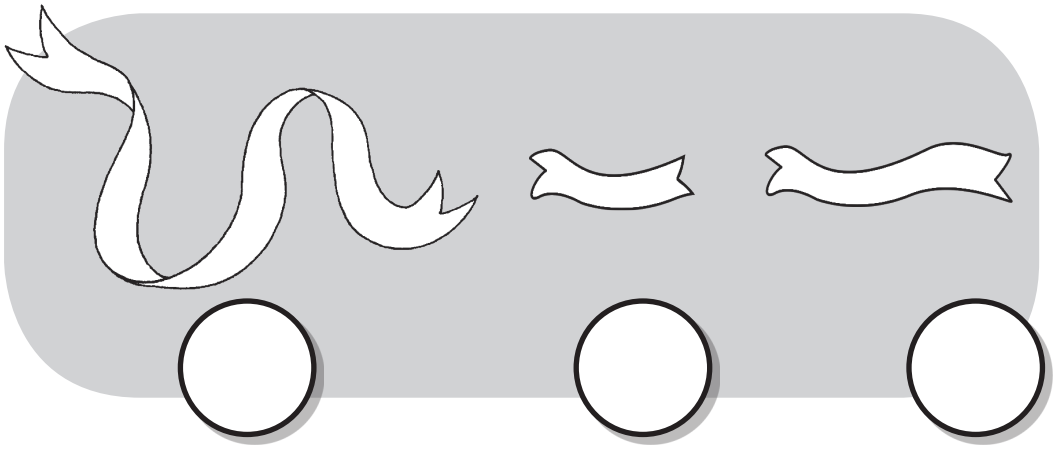

F. 将丝带从最长到最短排列。在每个圆圈中写下1、2或3。

Arrange the ribbons from the longest to the shortest. Write 1, 2, or 3 in each circle.

/ 3

© Dickens Publishing Ltd

G. 看看所给的数字。将多余的东西画（×），以符合所给的数字。

Look at the numbers given. Cross out (×) the extra things to show the numbers.

/10

3

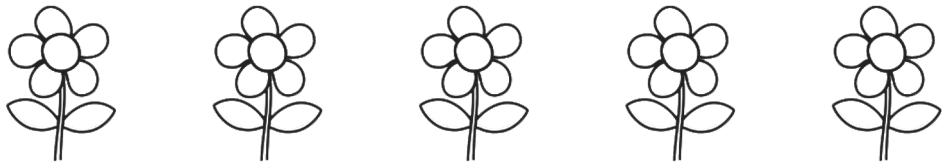

2

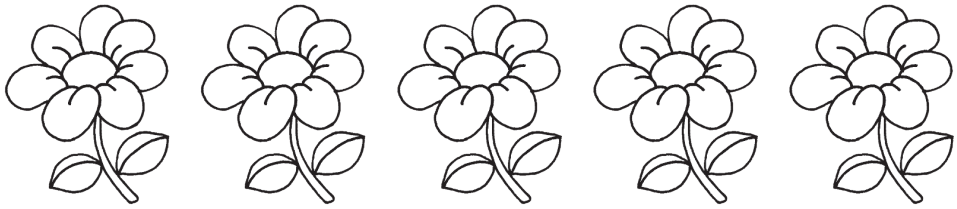

5

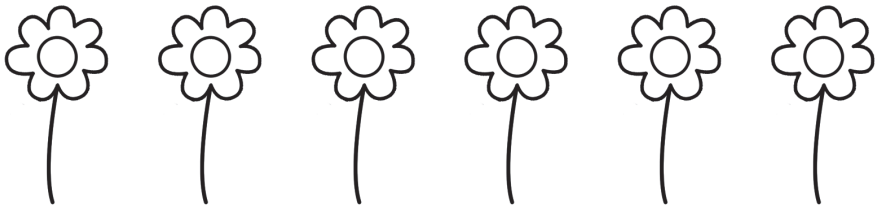

1

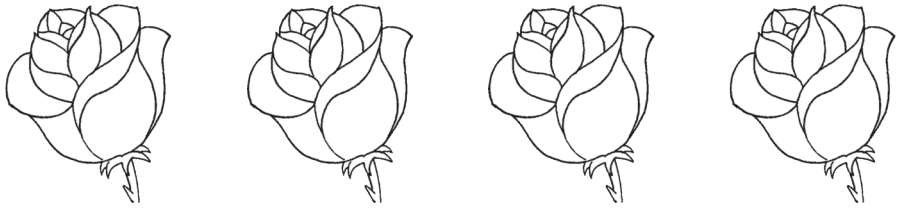

4

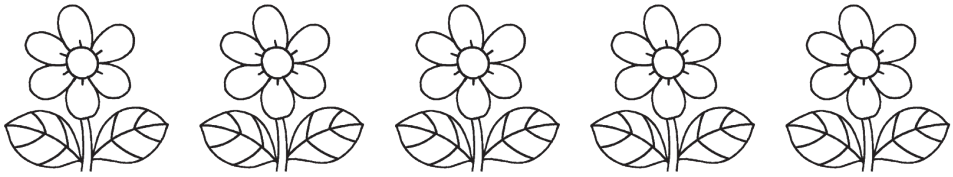

© Dickens Publishing Ltd

H. 以一个对一个连起来。然后，在正确的答案下画线。

Match one to one. Then, underline the correct answer.

8

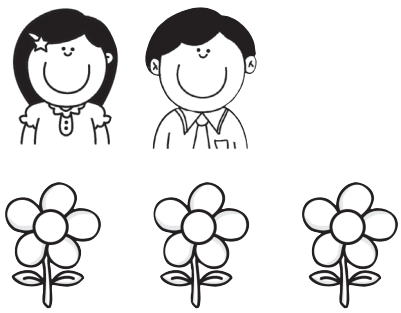

相等
equal

不相等
not equal

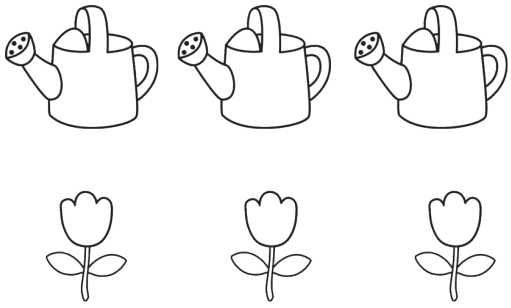

相等
equal

不相等
not equal

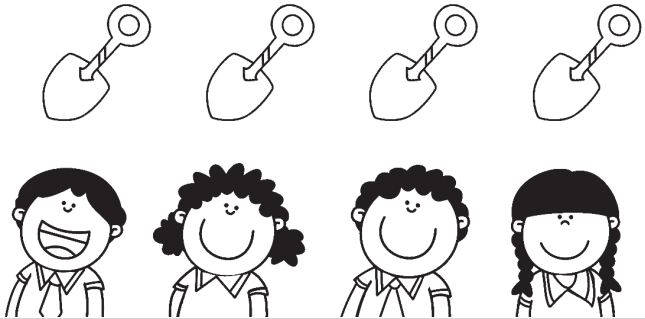

相等
equal

不相等
not equal

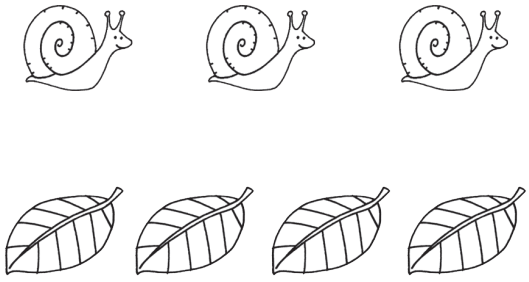

相等
equal

不相等
not equal

© Dickens Publishing Ltd

I.

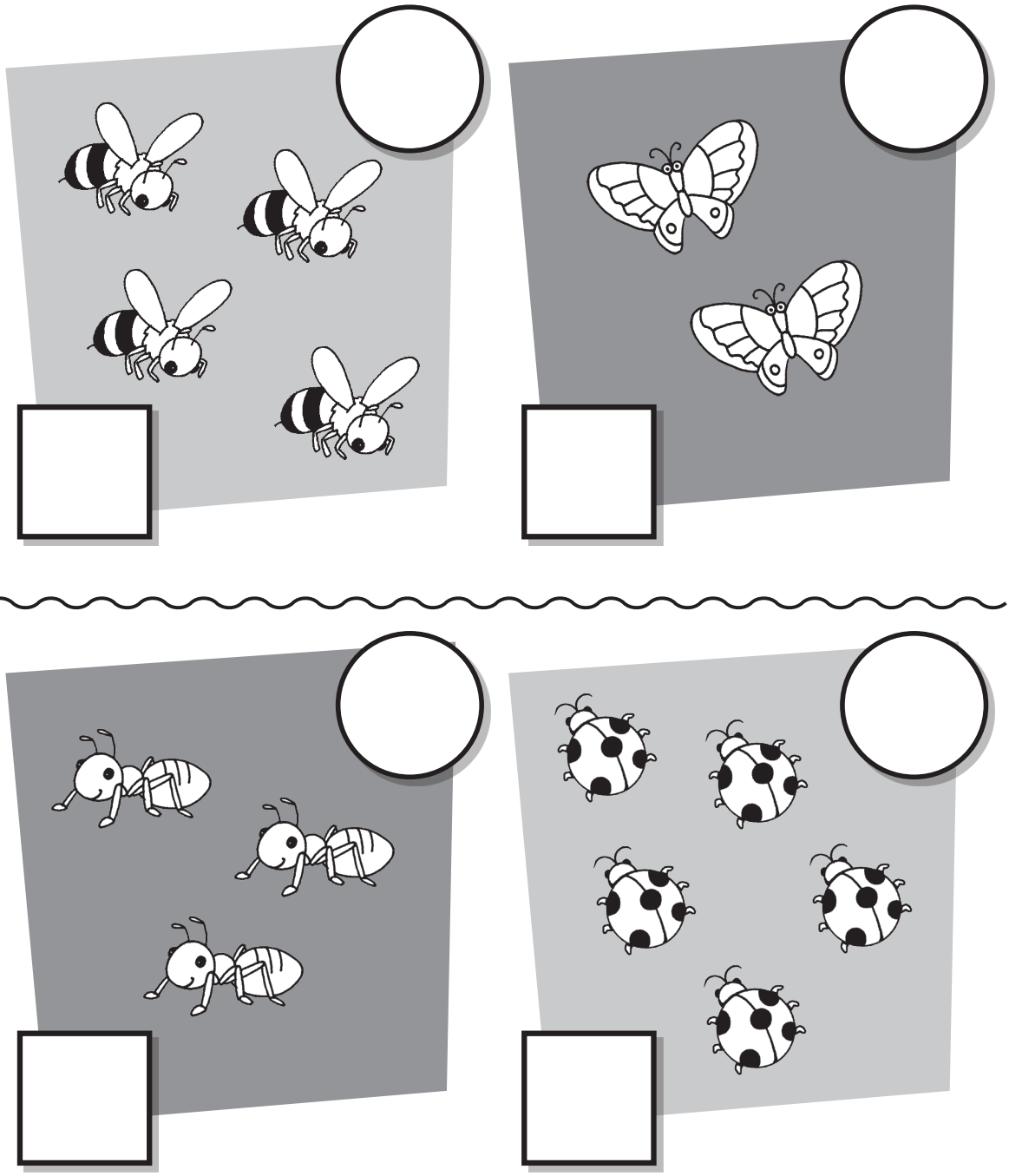

数一数并在每个圆圈写下数字。哪一组比较多？在空格中写下“**M**”。哪一组比较少？在空格中写下“**L**”。

8

Count and write the number in each circle. Which set has more? Write 'M' in the box. Which set has less? Write 'L' in the box.

© Dickens Publishing Ltd

J. 所给的形状是什么？为形状名称上色。然后，圈出与所给形状相同的东西。

What are the shapes given? Colour the names. Then, circle the things that are of the given shapes.

8

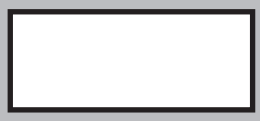

正方形
square

长方形
rectangle

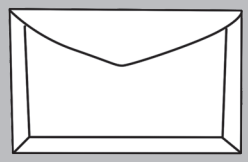

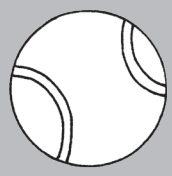

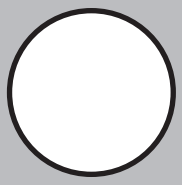

圆
circle

三角形
triangle

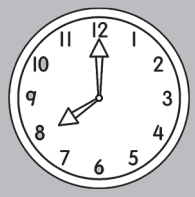

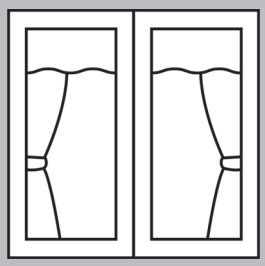

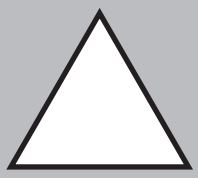

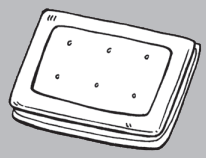

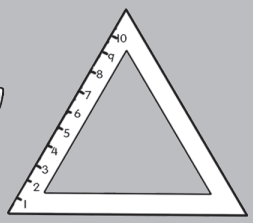

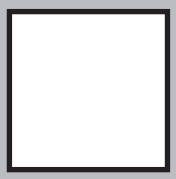

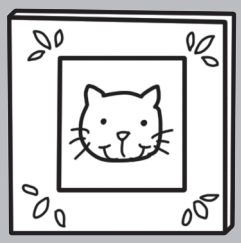

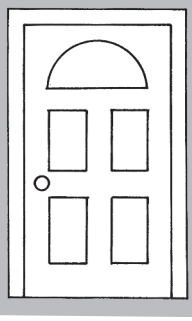

长方形
rectangle

三角形
triangle

正方形
square

长方形
rectangle

© Dickens Publishing Ltd

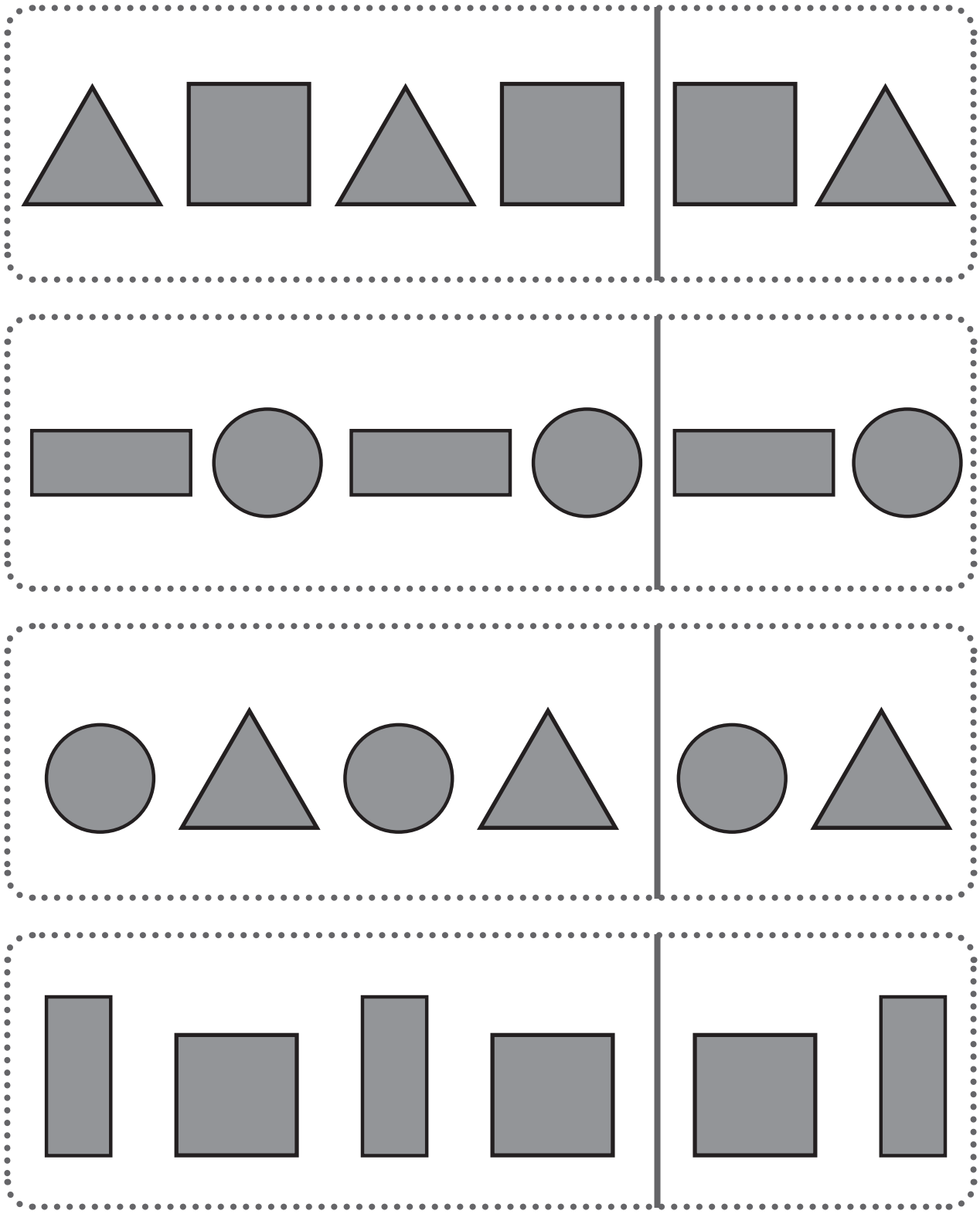

K. 完成每个模式。圈出下一个形状。

Complete each pattern. Circle the one that comes next.

/ 8

© Dickens Publishing Ltd

L. 数一数并沿着虚线写出正确的数字。
Count and trace the correct numbers.

/ 5

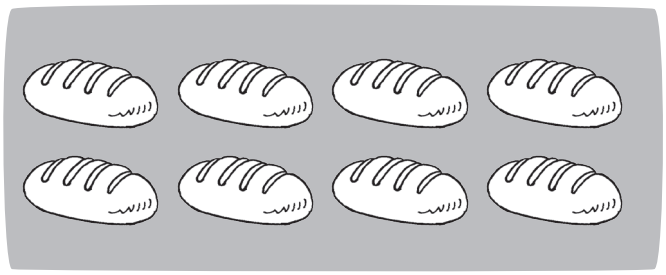

7 8

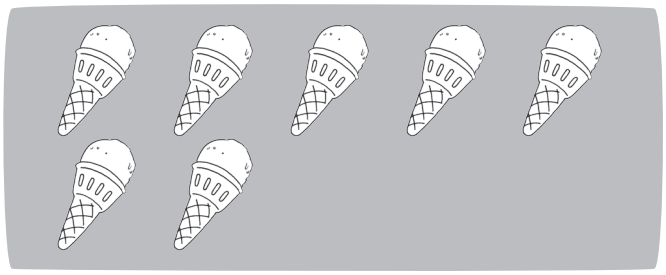

6 7

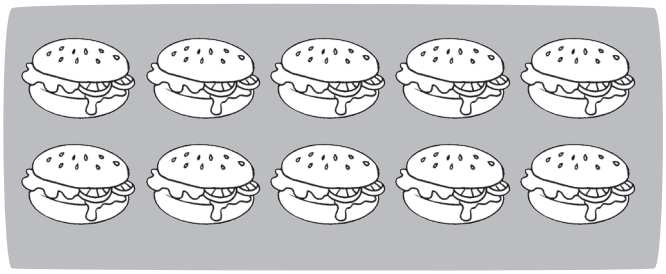

9 10

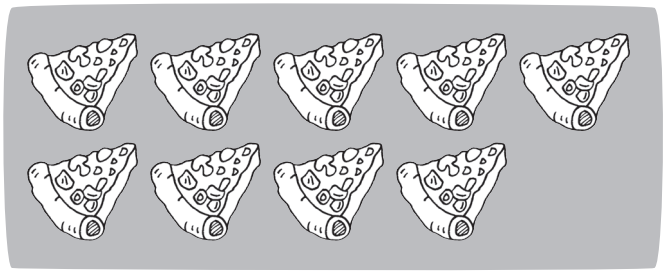

8 9

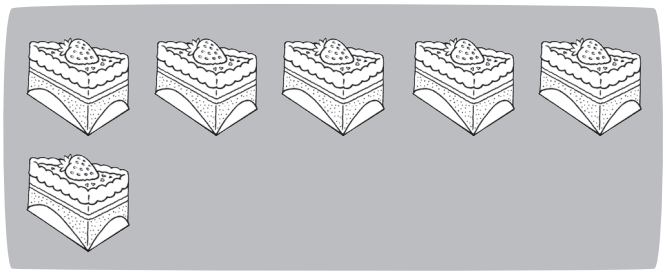

6 7

© Dickens Publishing Ltd

M. 根据所给数字，圈出正确数量的东西。

Circle the correct number of things based on the number given.

/ 5

10

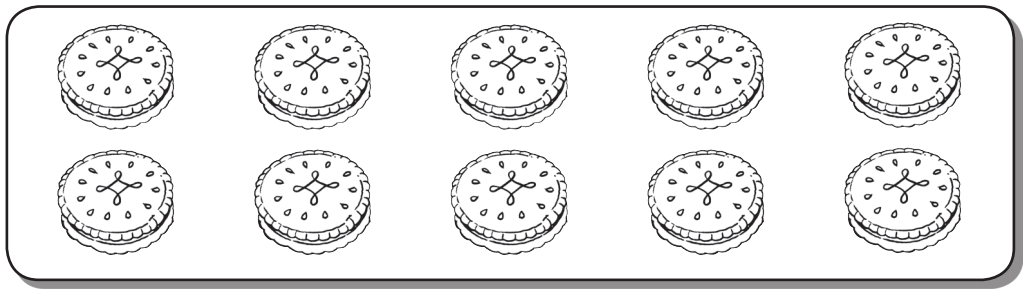

7

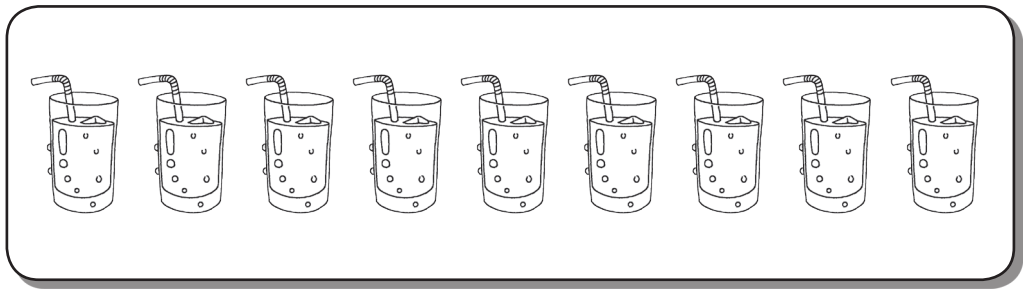

6

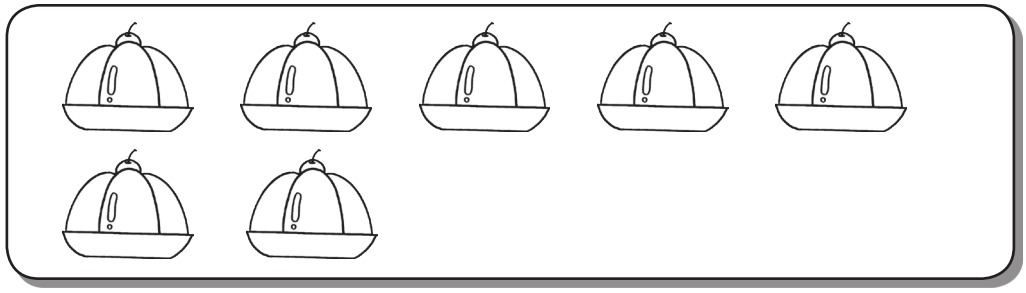

9

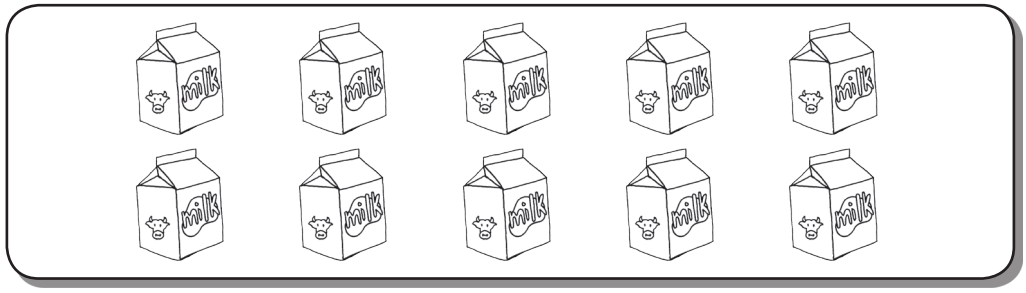

8

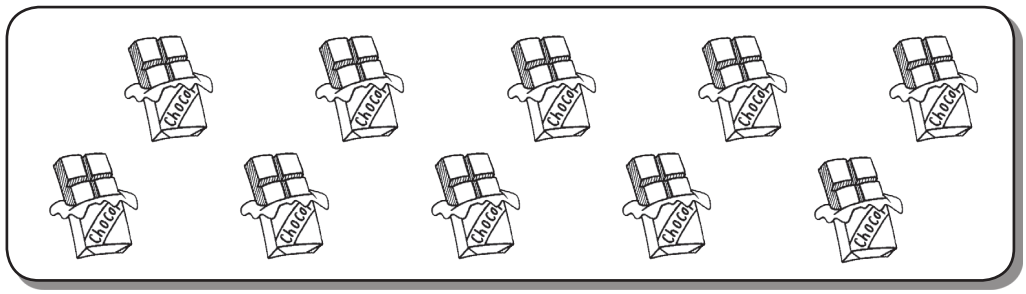

© Dickens Publishing Ltd

N. 下一个是什么数字？写一写。

What number comes next? Write.

4

9	
8	
6	
0	

O. 上一个是什么数字？写一写。

What number comes before? Write.

4

	5
	8
	6
	10

© Dickens Publishing Ltd