Midterm Progressive Assessment

KI Science

Name: _____

Class: _____

/100

© Dickens Publishing Ltd

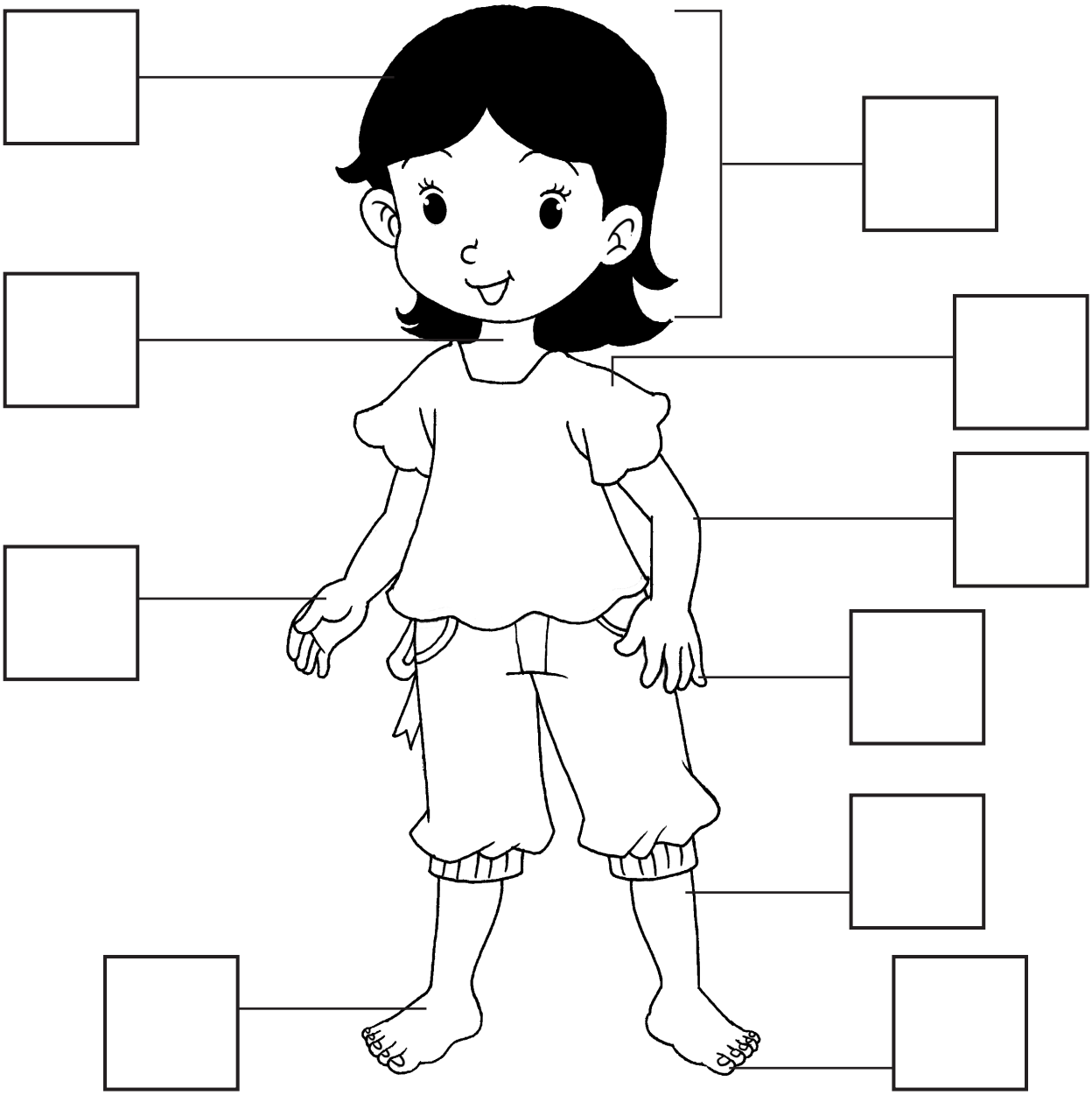

A. Fill in the boxes with the correct numbers.

/10

1 hair 2 shoulder 3 toe 4 neck 5 finger

6 elbow 7 foot 8 hand 9 head 10 leg

© Dickens Publishing Ltd

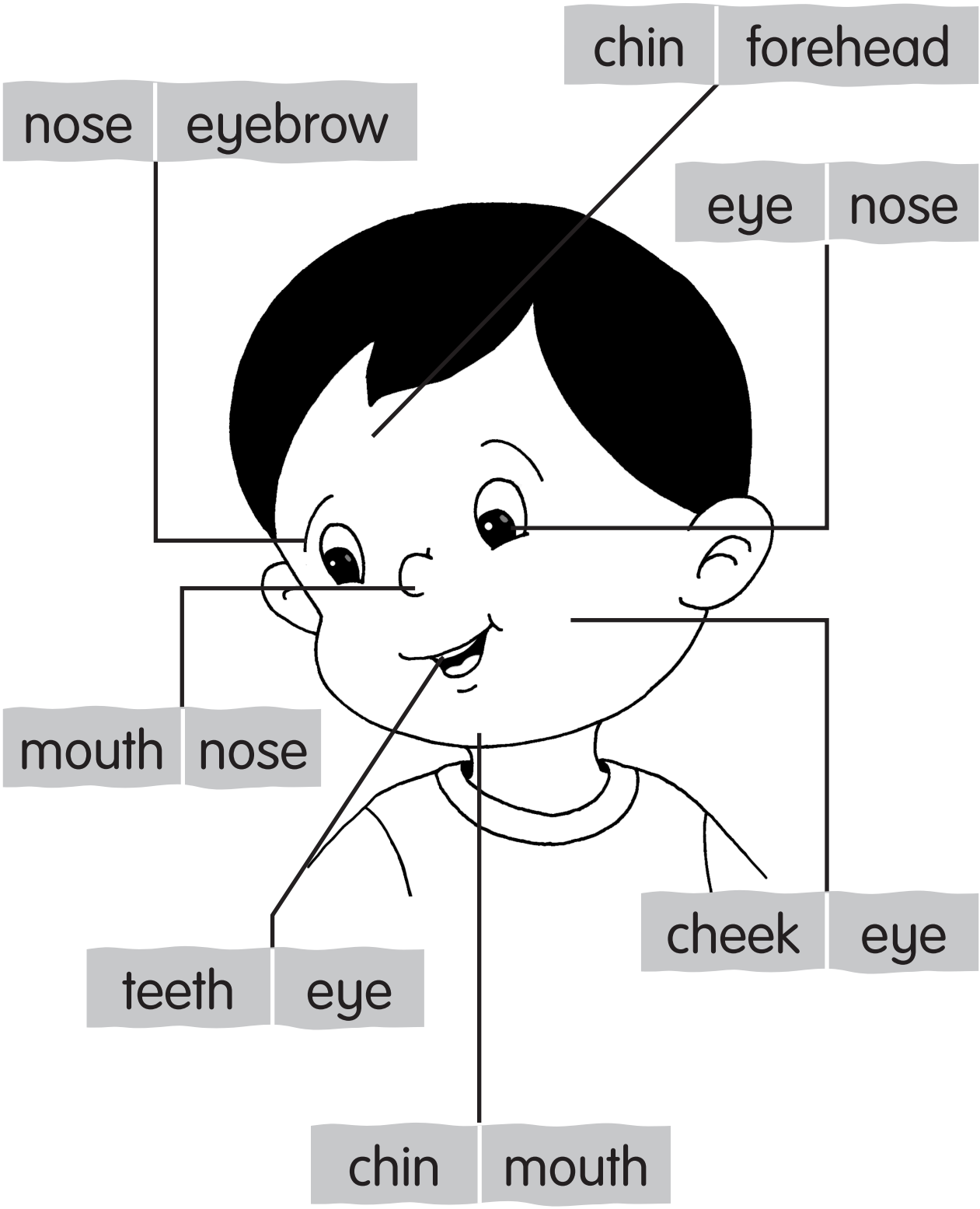

B. Circle the correct words for the face parts shown.

/ 7

© Dickens Publishing Ltd

C. Colour the pictures correctly.

/ 6

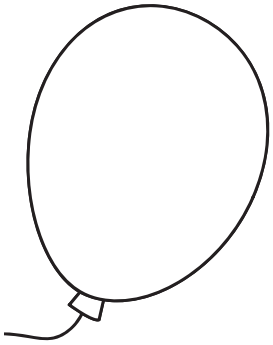

yellow

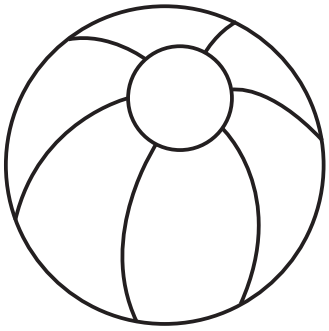

green

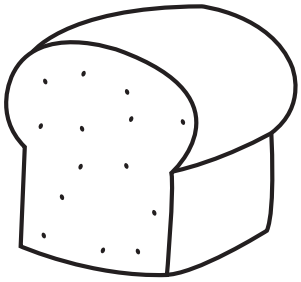

brown

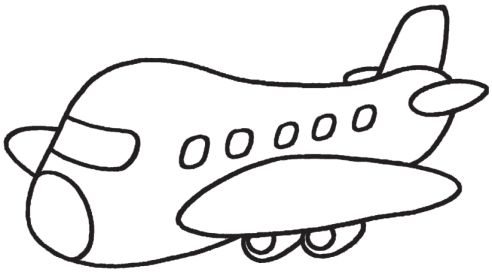

blue

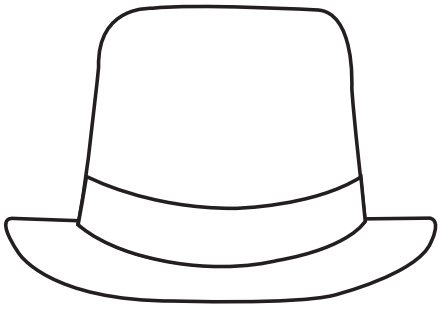

orange

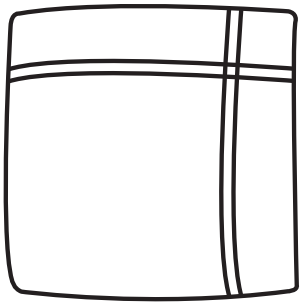

red

© Dickens Publishing Ltd

D. What are the two colours that form the colour given?
Colour the empty boxes with the two different colours.

3

orange = ☐ + ☐

purple = ☐ + ☐

green = ☐ + ☐

© Dickens Publishing Ltd

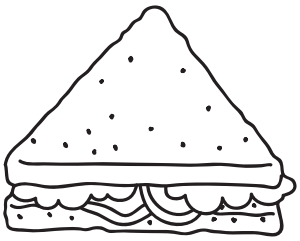

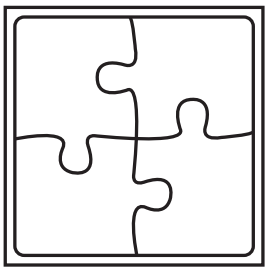

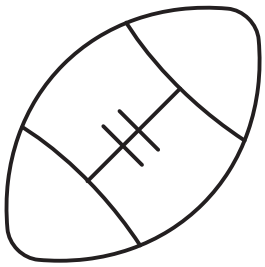

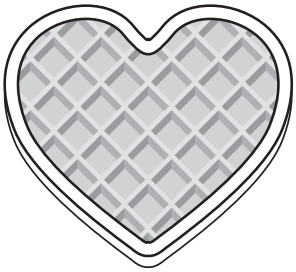

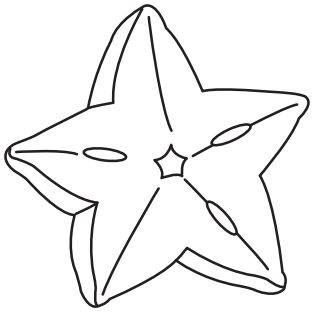

E. Match the pictures to the correct shapes.

/ 5

- square
- heart
- triangle
- star
- oval

© Dickens Publishing Ltd

F. Compare the things in each group. Circle the thing that is small and cross out (X) the thing that is big.

8

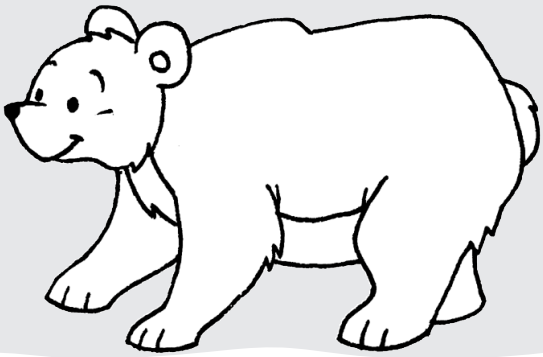

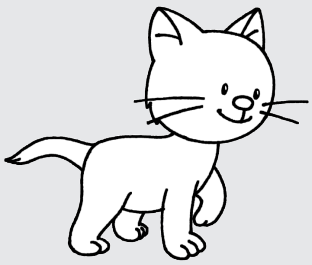

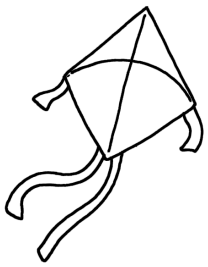

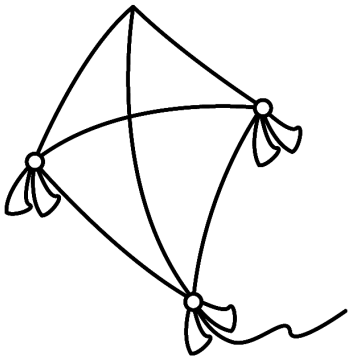

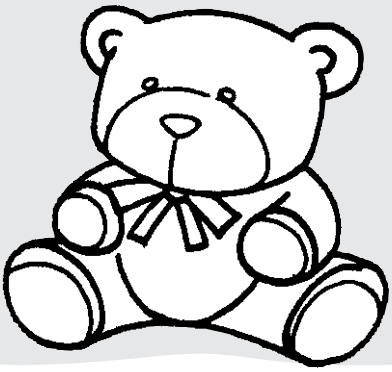

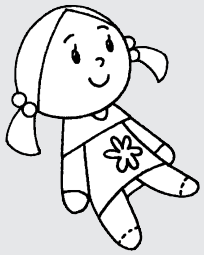

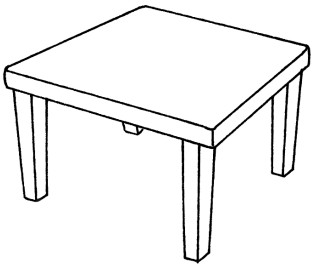

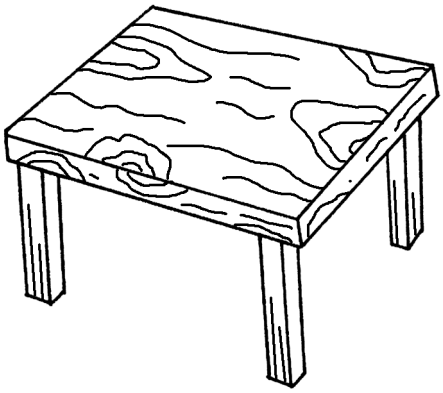

© Dickens Publishing Ltd

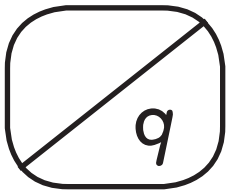

G. Which things are hard? Tick (✓). Which things are soft? Put a cross (✗).

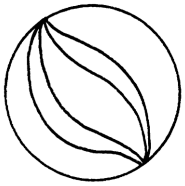

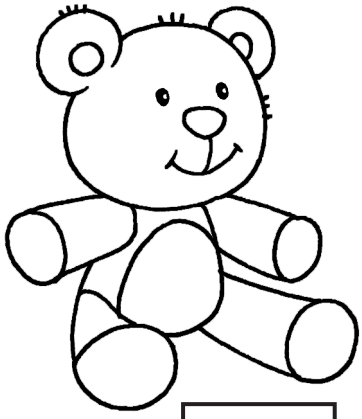

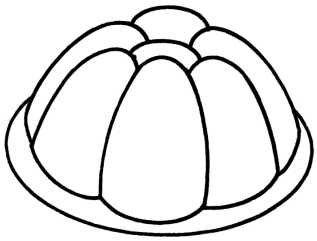

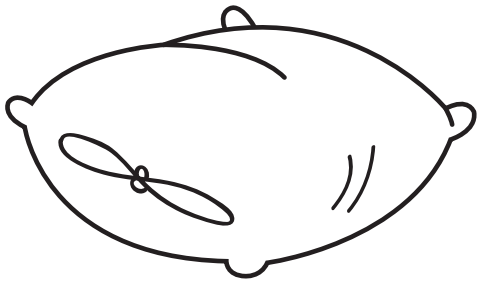

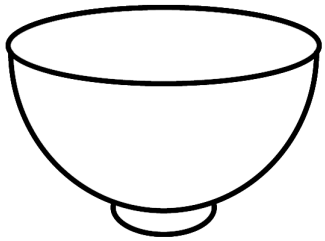

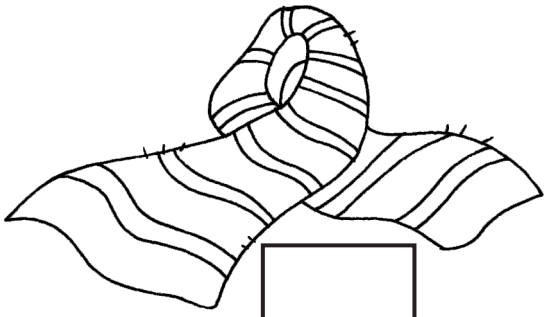

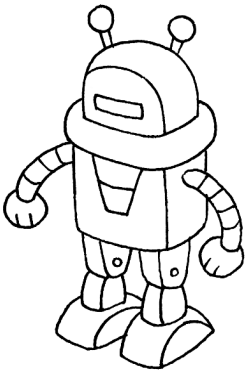

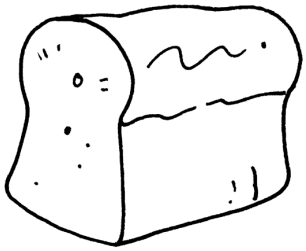

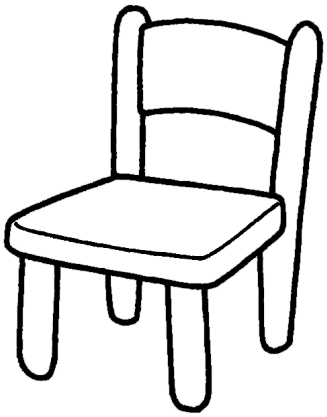

© Dickens Publishing Ltd

H. Look at the pictures. Circle the correct words.

/ 6

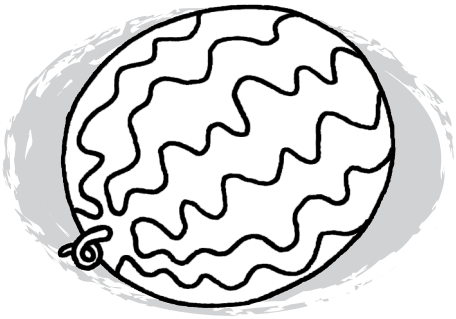

rough | smooth

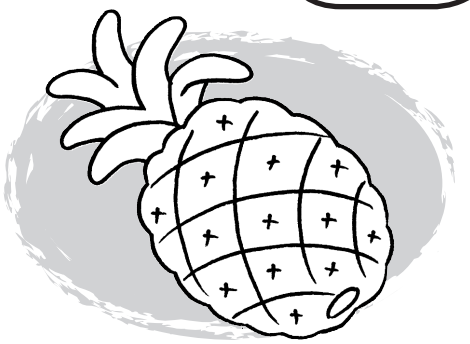

rough | smooth

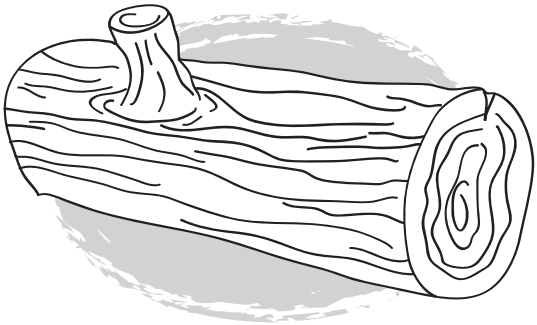

rough | smooth

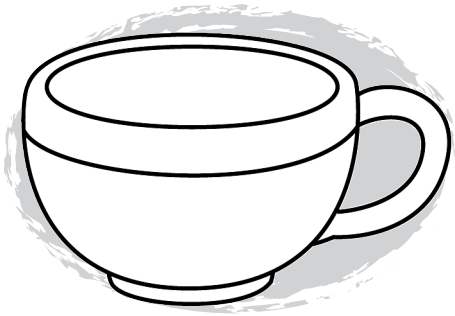

rough | smooth

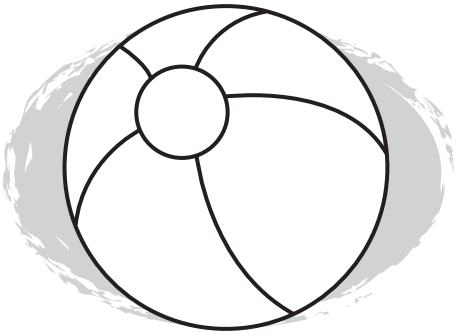

rough | smooth

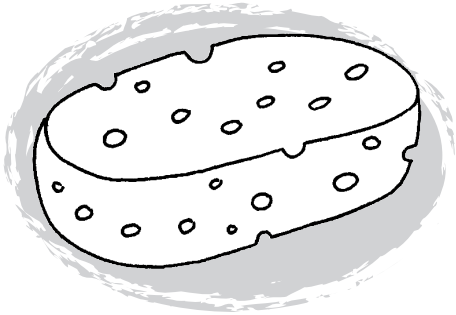

rough | smooth

© Dickens Publishing Ltd

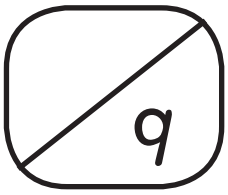

I.

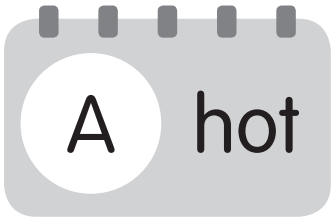

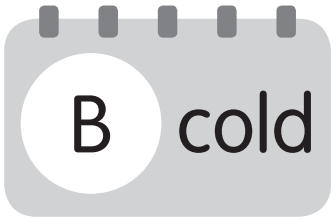

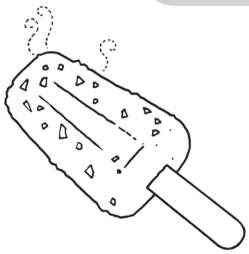

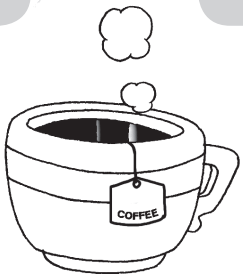

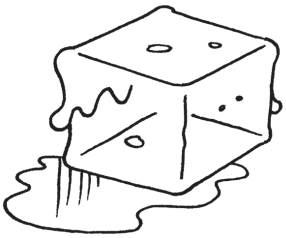

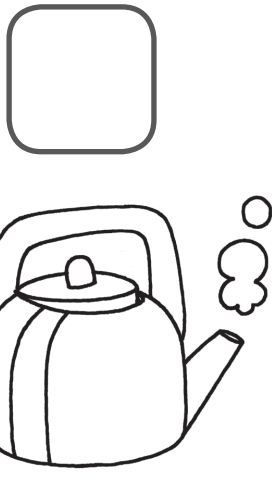

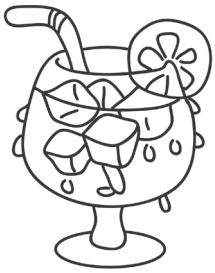

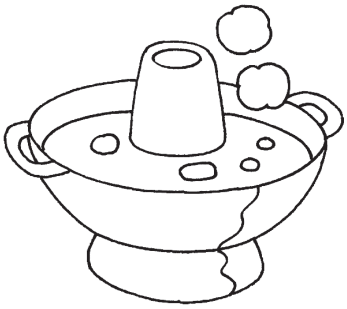

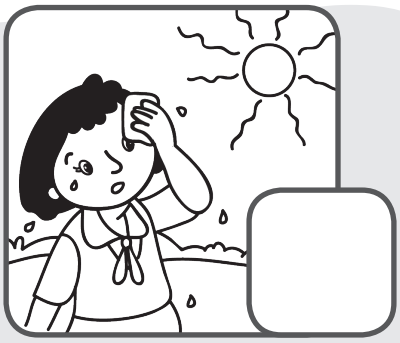

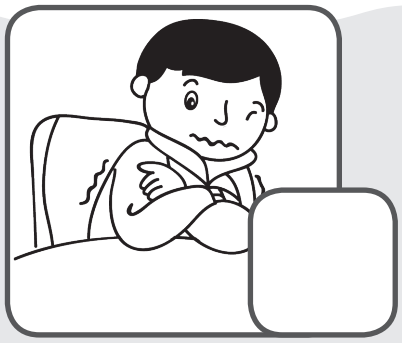

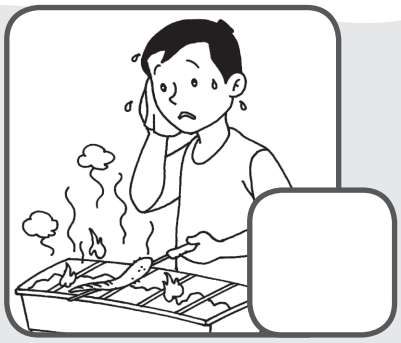

Look at the pictures. Are they hot or cold?
Fill in the boxes with the correct letters.

© Dickens Publishing Ltd

J. Which are living things? Which are non-living things? Write the letters in the correct columns.

/ 8

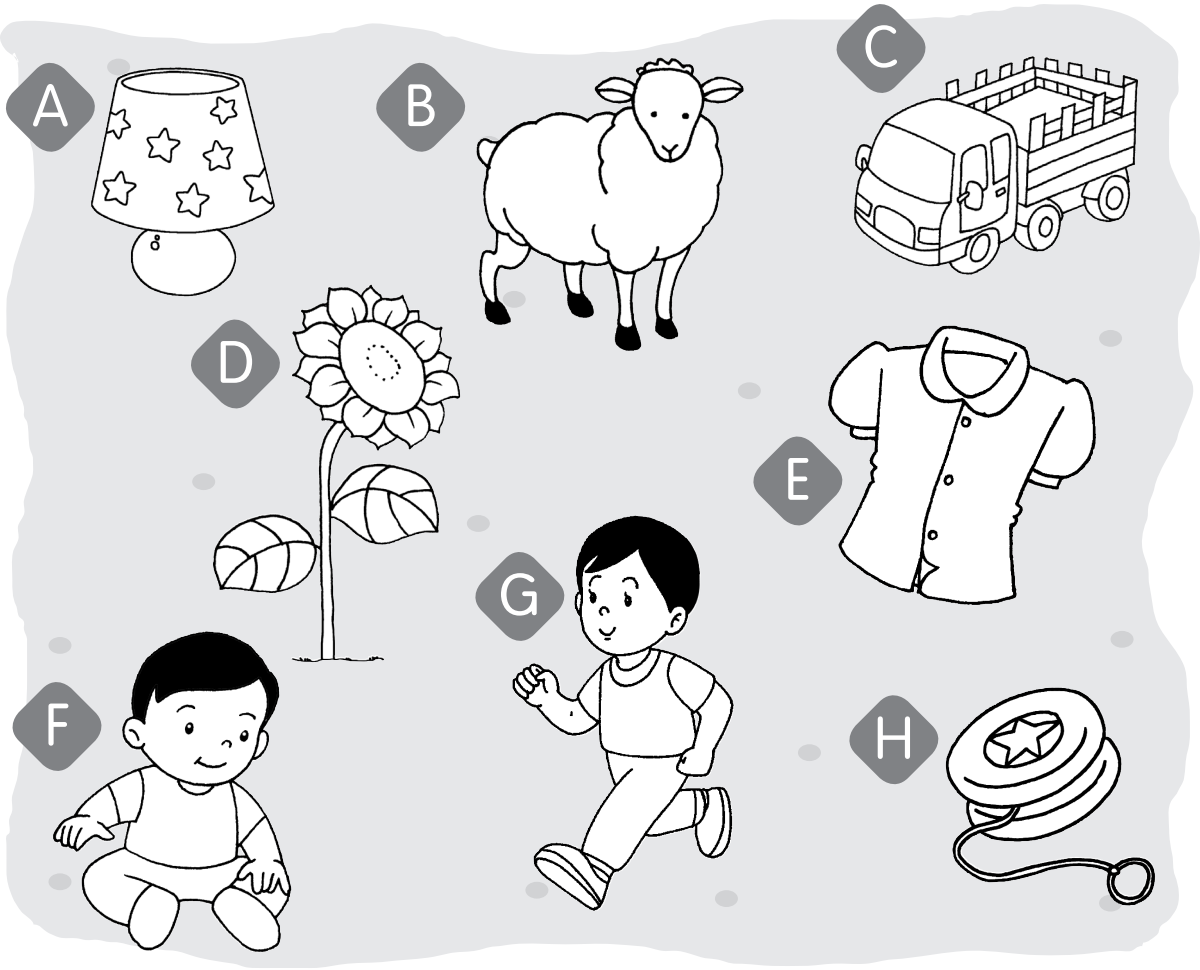

living things	non-living things

© Dickens Publishing Ltd

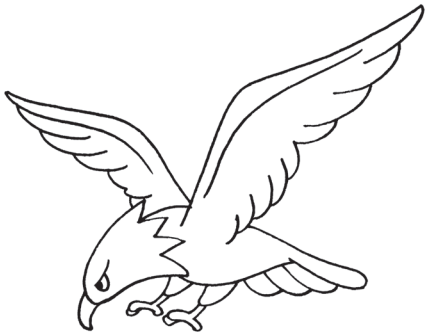

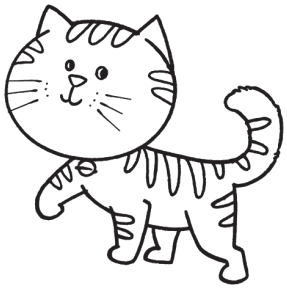

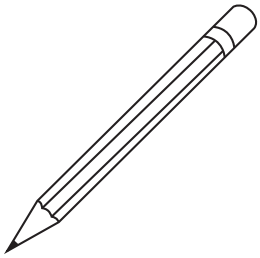

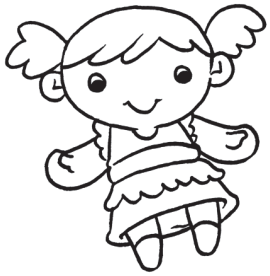

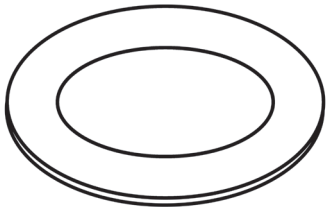

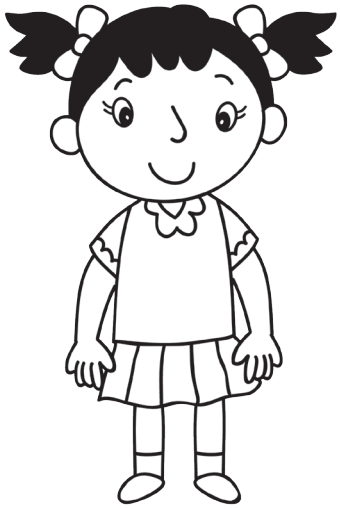

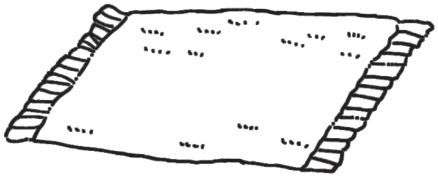

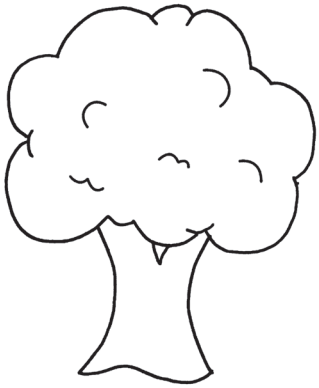

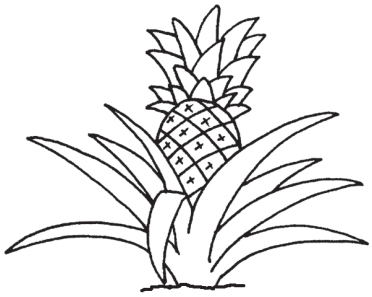

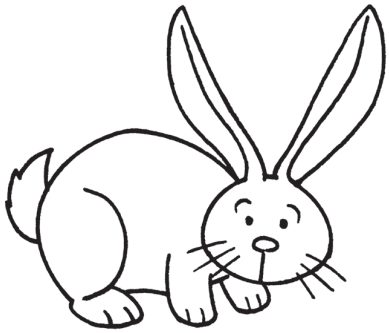

K. Read the words in the boxes. Circle the ones that need all of them to stay alive.

/ 6

food

water

air

© Dickens Publishing Ltd

L. What can living things do? Match the pictures to the correct sentences.

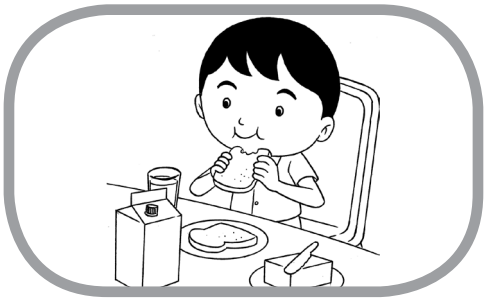

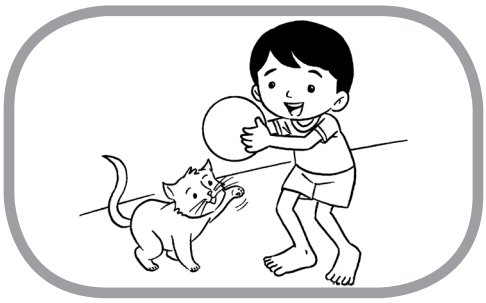

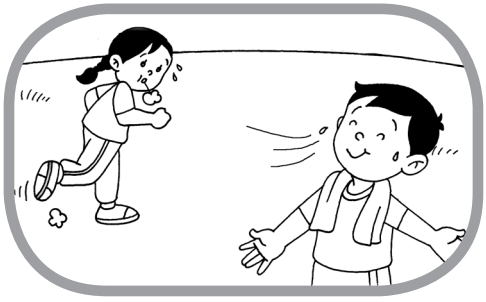

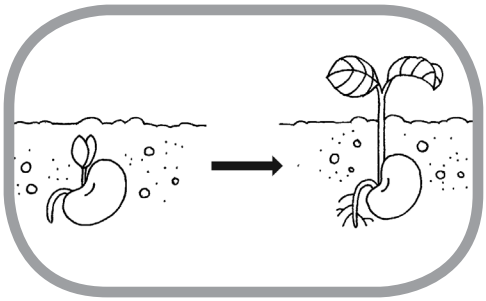

/ 5

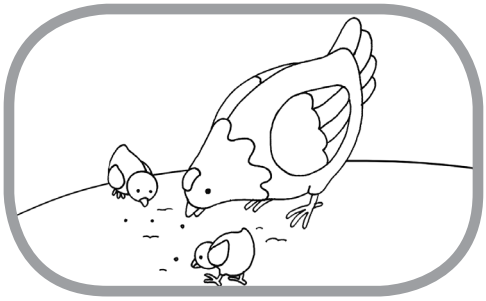

Living things can breathe.

Living things can grow.

Living things can eat and drink.

Living things can have young.

Living things can move by themselves.

© Dickens Publishing Ltd

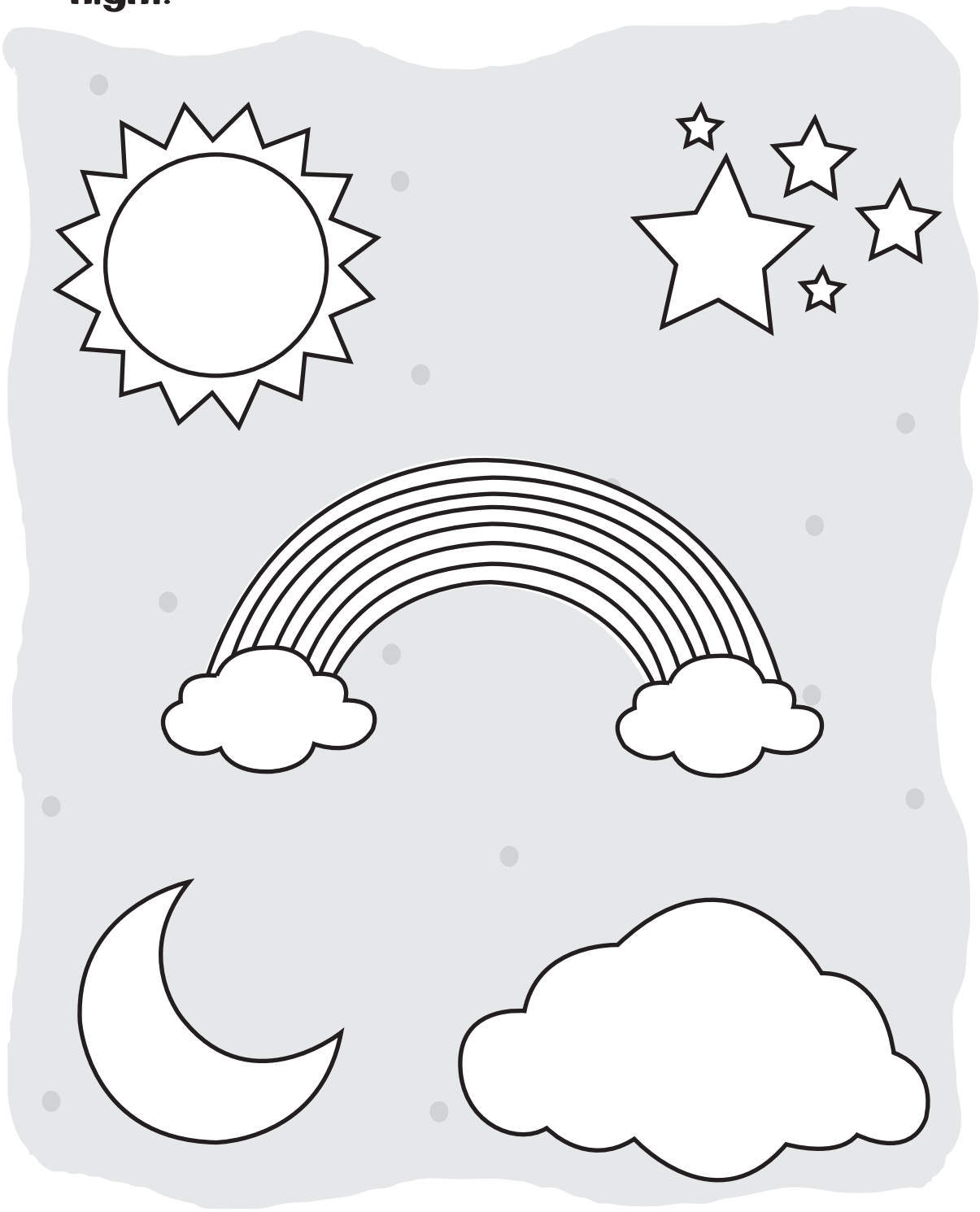

M. Cross out (X) the things you can see during the day.
Circle the things you can see at night.

5

© Dickens Publishing Ltd

N. Circle the vehicles that move on land.

/ 6

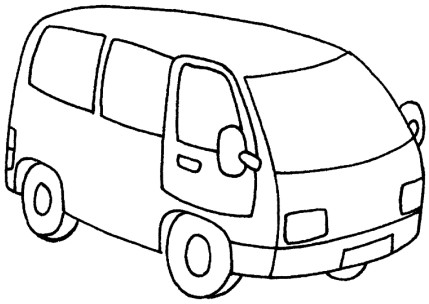

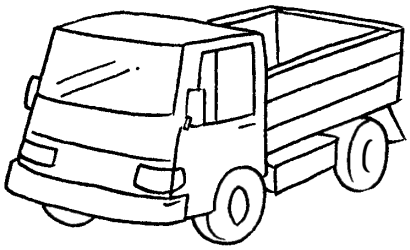

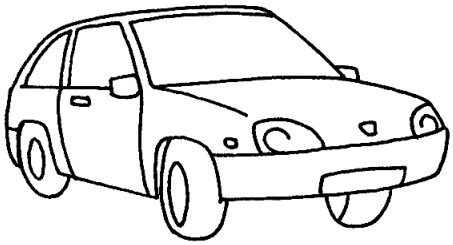

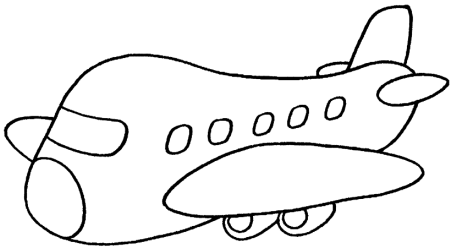

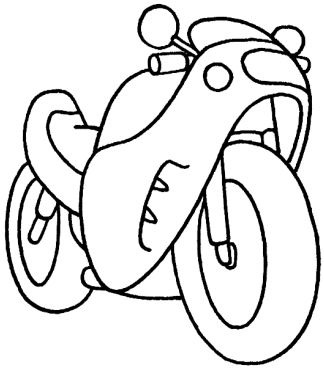

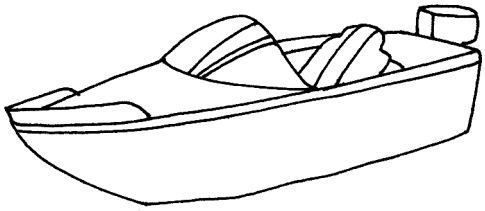

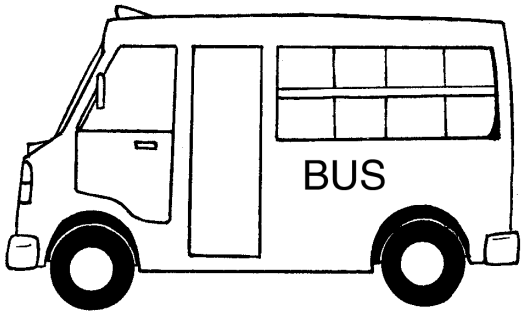

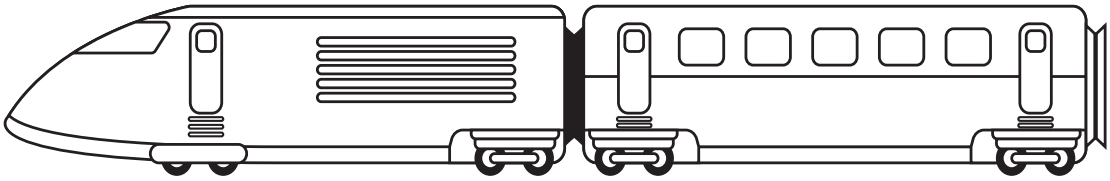

© Dickens Publishing Ltd

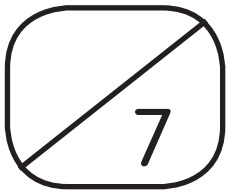

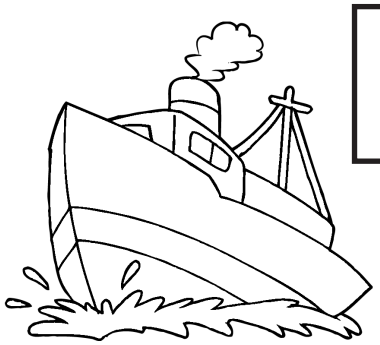

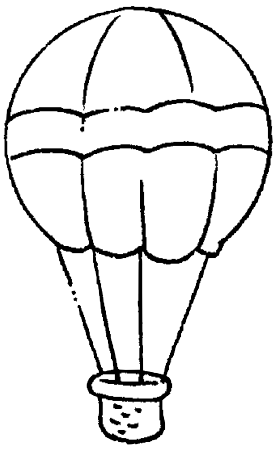

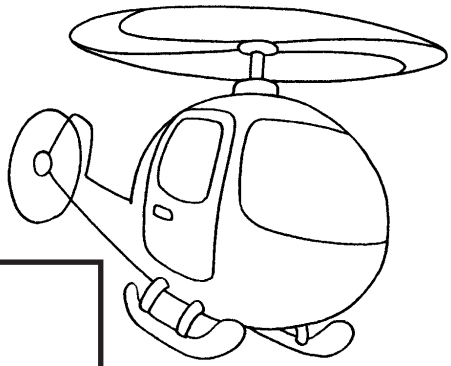

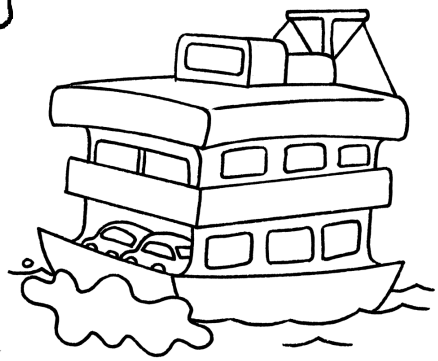

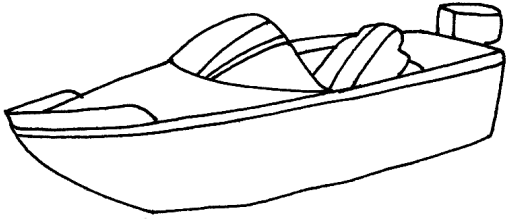

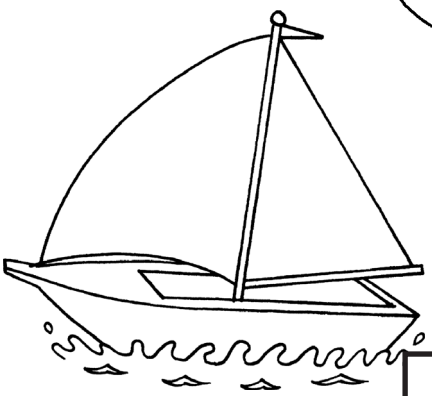

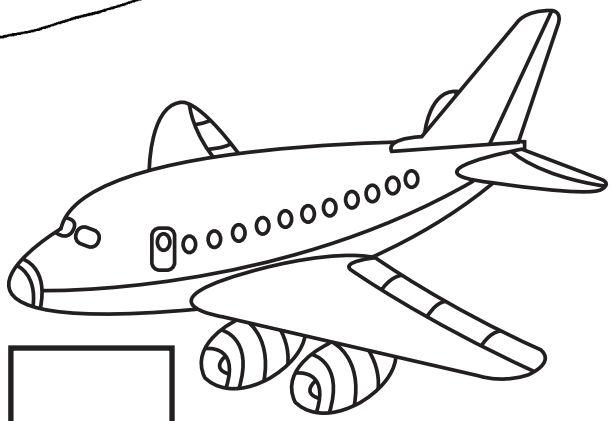

O. Which vehicles move in the air? Write 'A'.
Which vehicles move on water? Write 'W'.

© Dickens Publishing Ltd