Midterm Progressive Assessment

K2 Science

Name: _____

Class: _____

/100

© Dickens Publishing Ltd

A. Match correctly.

/10

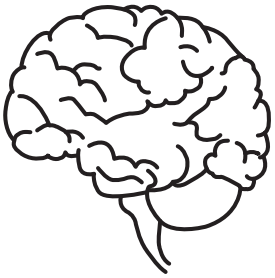

heart

Help us to breathe.

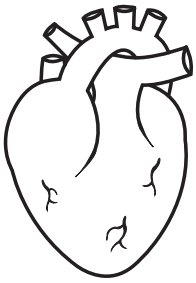

stomach

Helps us to think and do things.

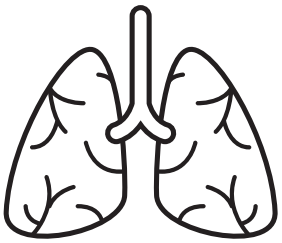

brain

Help us to digest food.

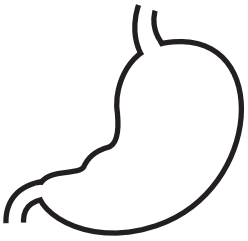

intestines

Pumps and sends blood throughout the body.

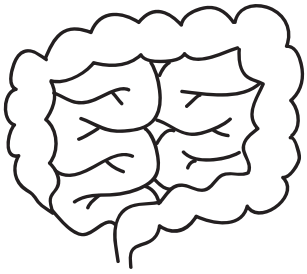

lungs

Crushes and mixes food.

© Dickens Publishing Ltd

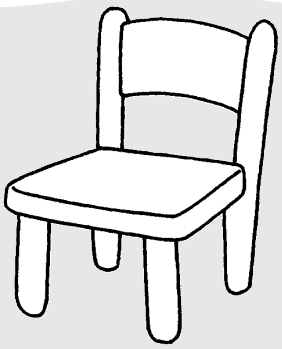

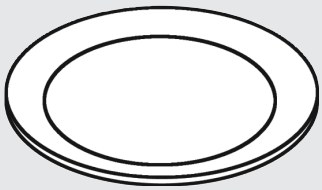

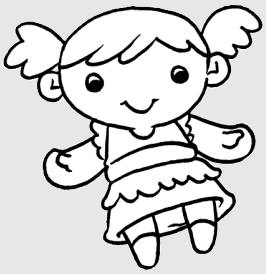

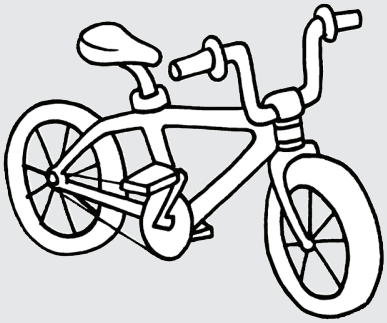

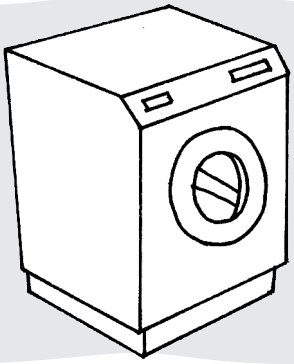

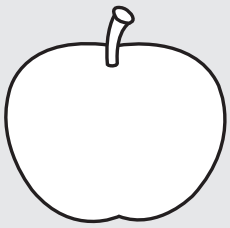

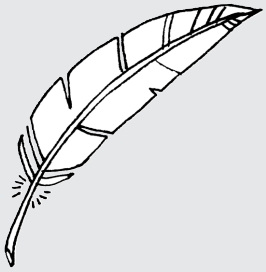

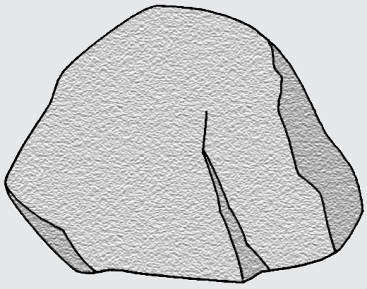

B. Compare the things in each group.
Circle the one that is heavy.
Cross out (X) the one that is light.

/8

© Dickens Publishing Ltd

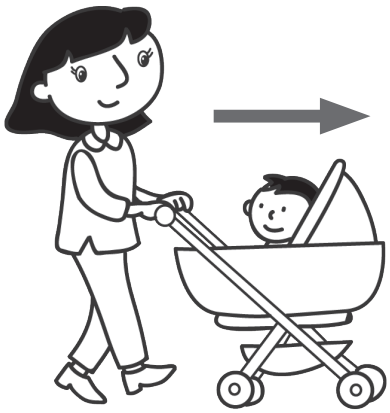

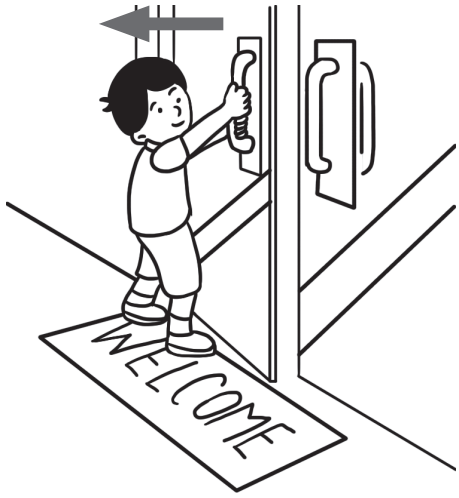

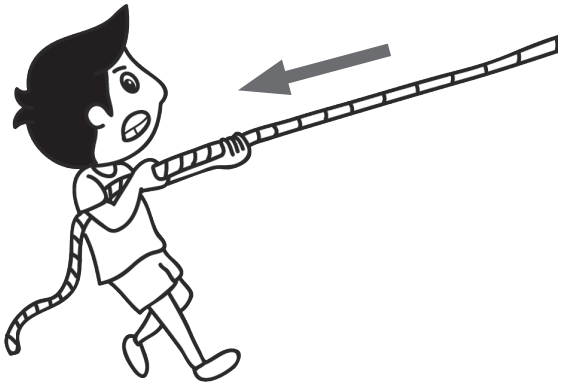

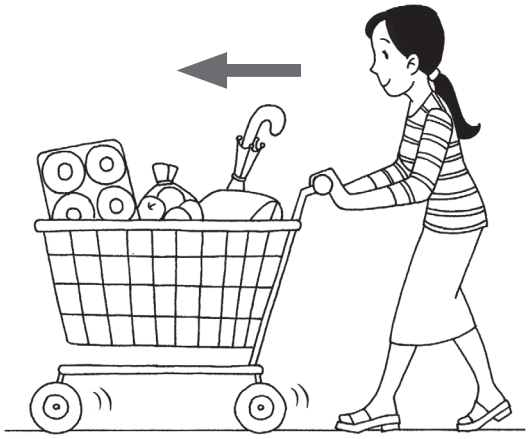

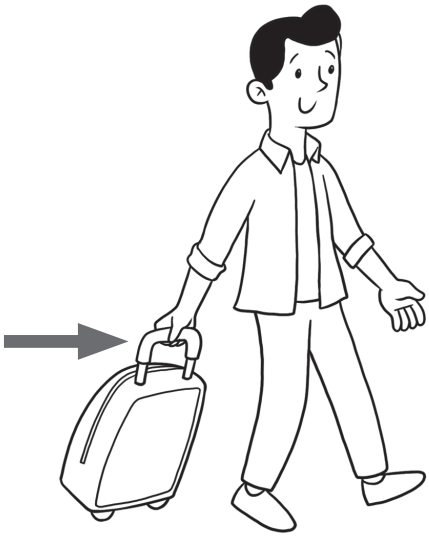

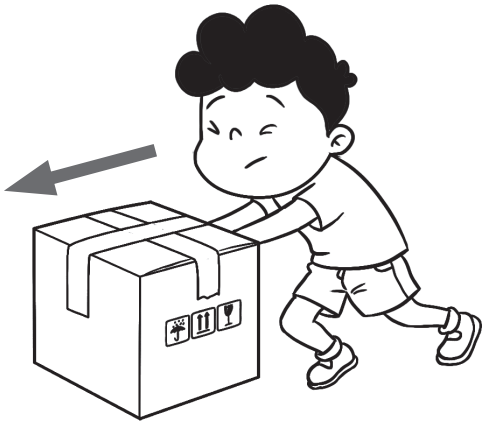

C. Tick (✓) the pictures that show 'push'.
Cross out (✗) the pictures that show 'pull'.

/ 6

© Dickens Publishing Ltd

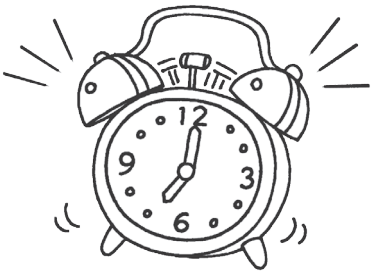

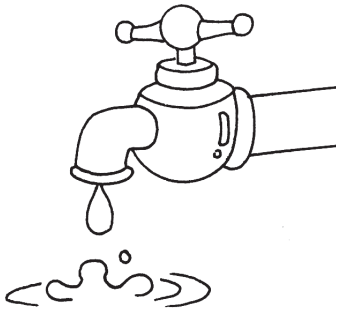

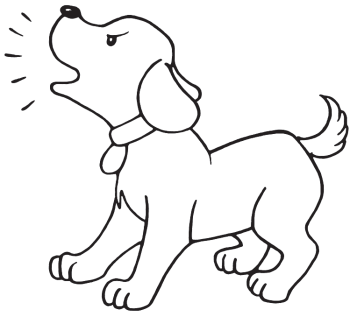

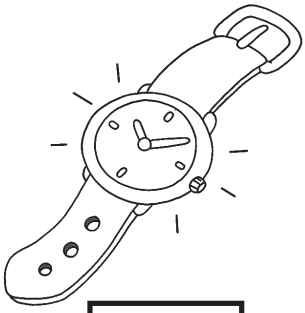

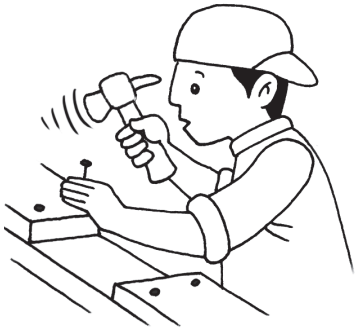

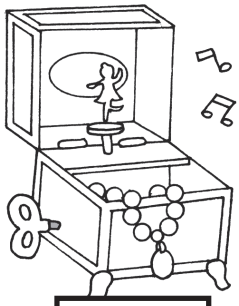

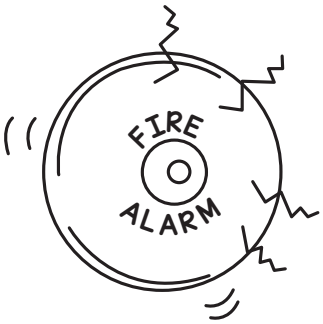

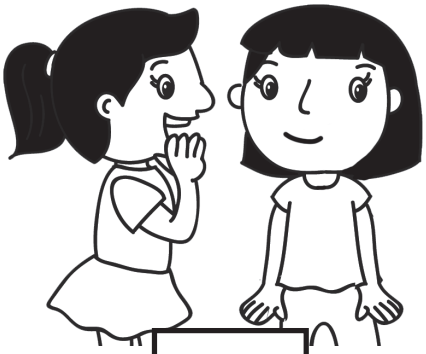

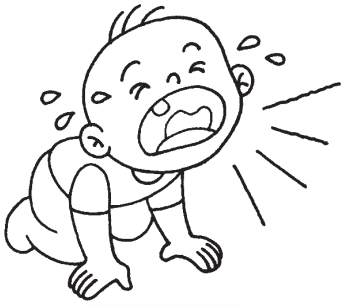

D. Are the sounds loud or soft?
Write 'L' for the loud sounds.
Write 'S' for the soft sounds.

© Dickens Publishing Ltd

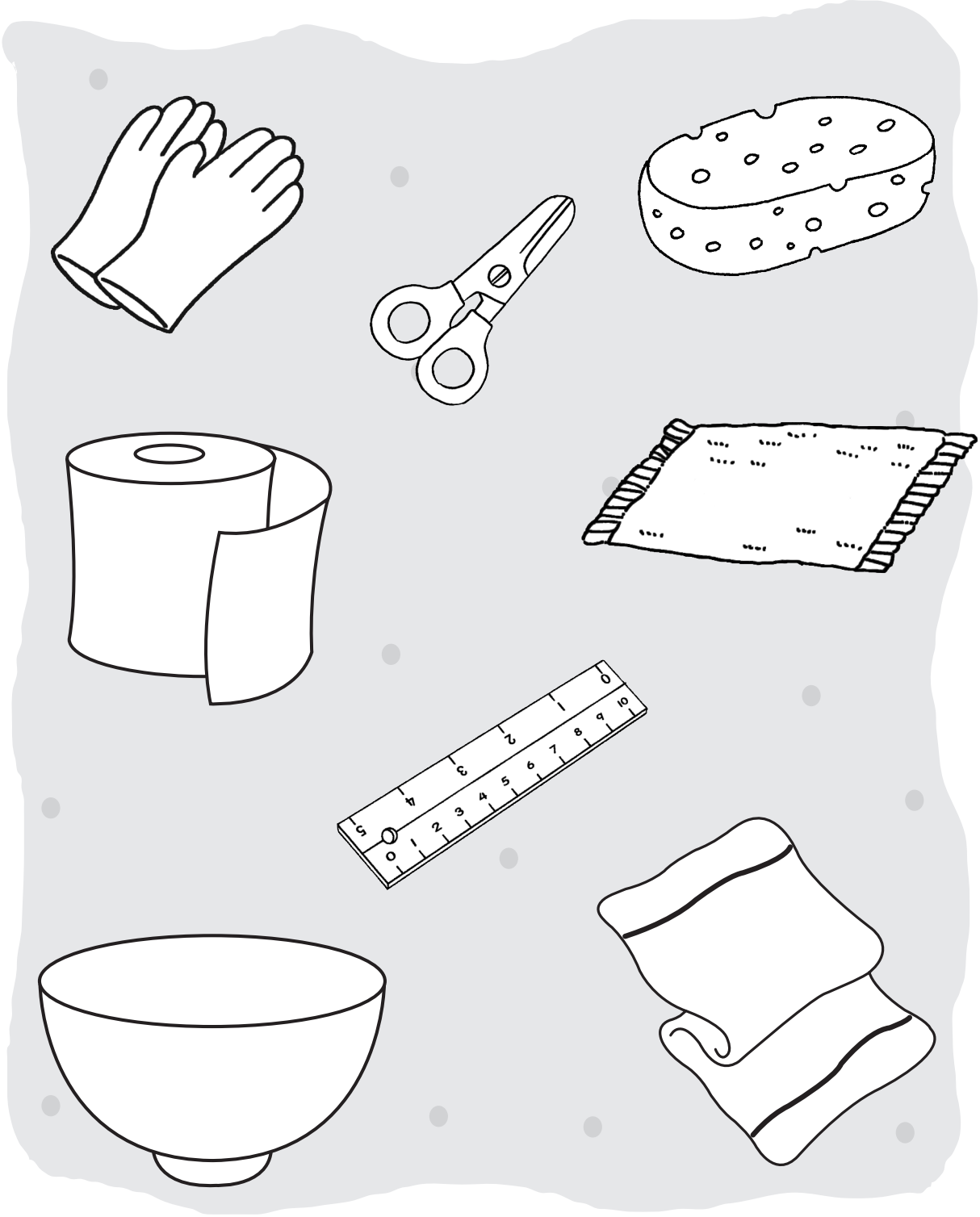

E. Colour the things that can absorb water.
Cross out (✗) the things that cannot absorb water.

8

© Dickens Publishing Ltd

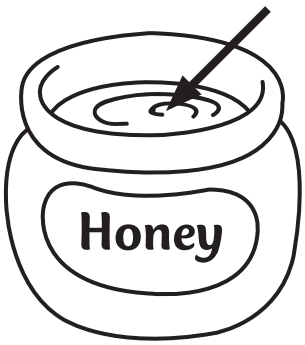

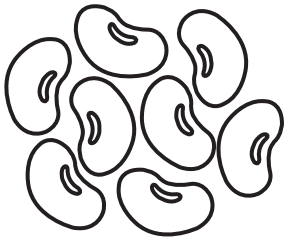

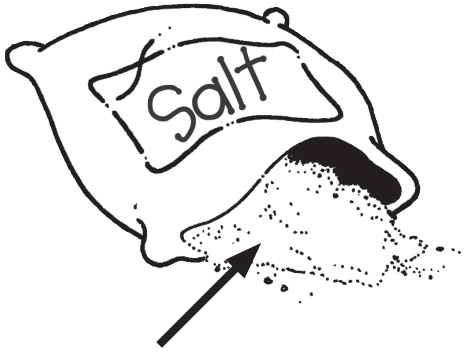

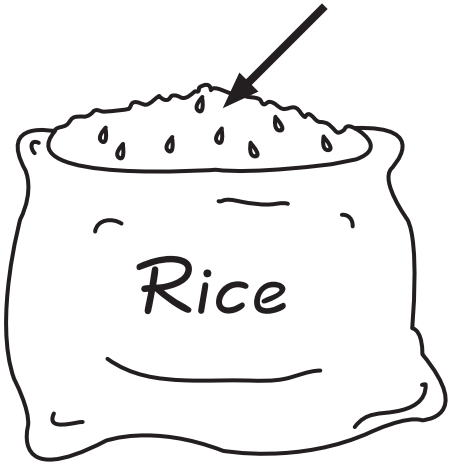

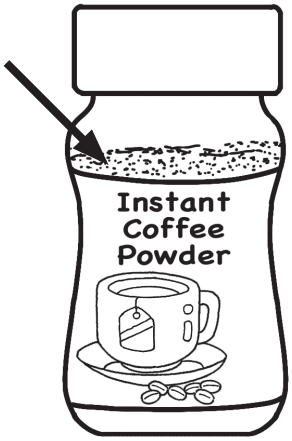

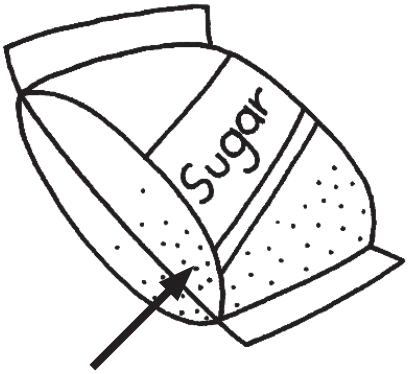

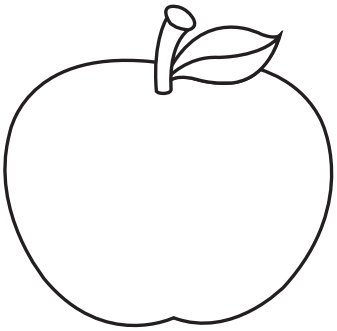

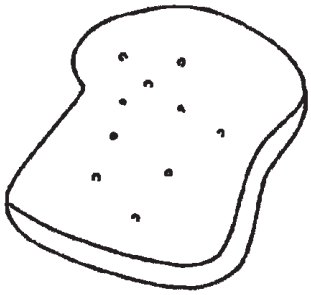

F. Circle the things that dissolve in water.
Cross out (X) the things that do not dissolve in water.

/8

© Dickens Publishing Ltd

G. Colour the correct answer.

/ 3

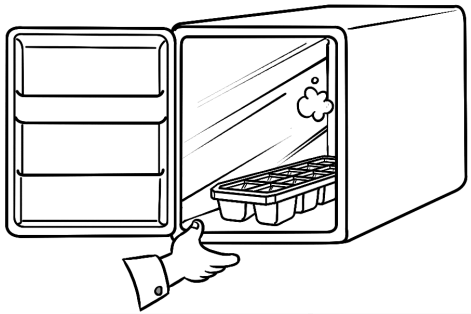

Water turns into | steam | ice | when it is very cold.

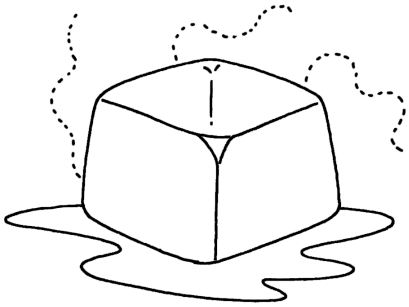

Ice turns into | water | steam | when it is not cold.

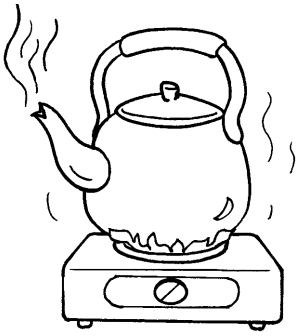

Water turns into | ice | steam | when it is very hot.

© Dickens Publishing Ltd

/ 9

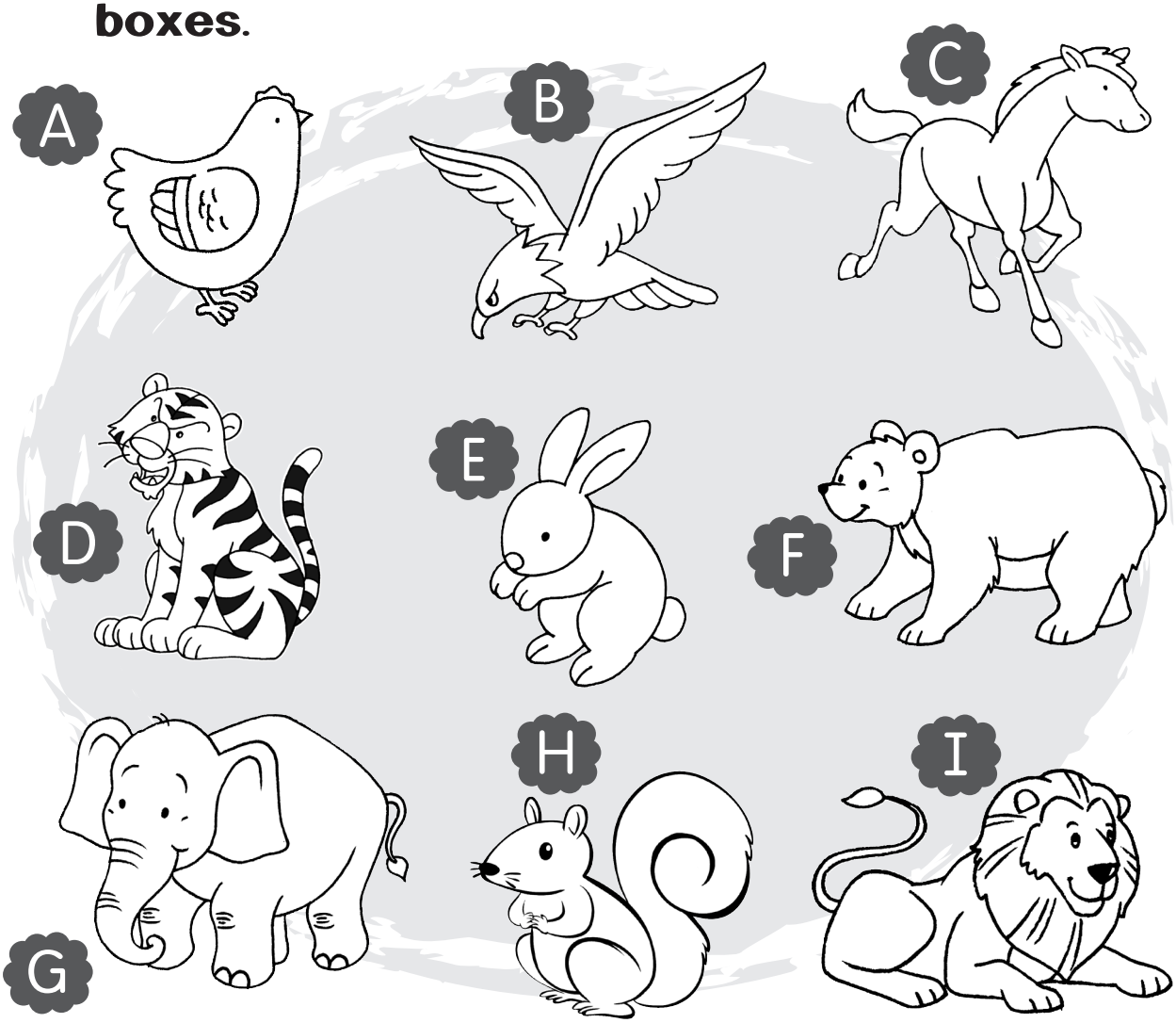

H. What do these animals eat? Write the letters in the correct boxes.

plants	meat	plants and meat

© Dickens Publishing Ltd

I.

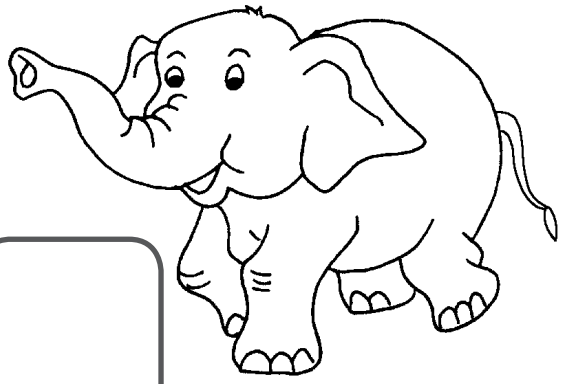

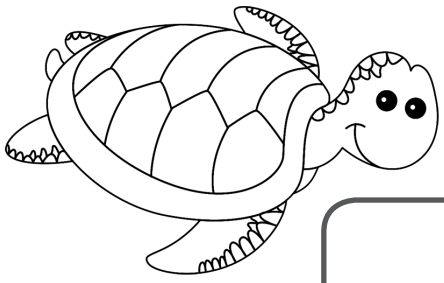

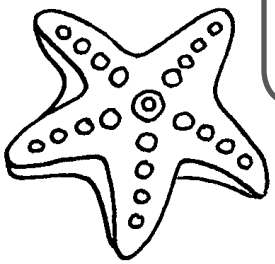

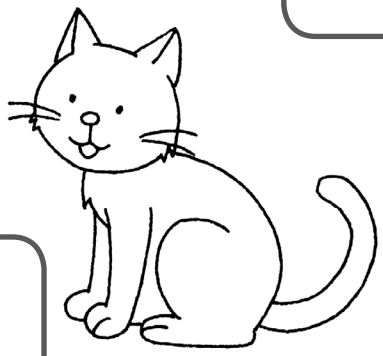

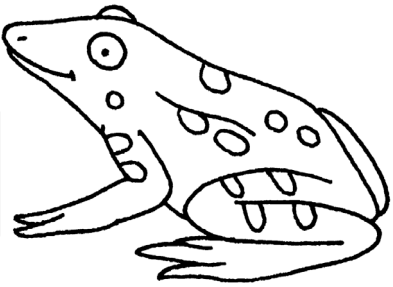

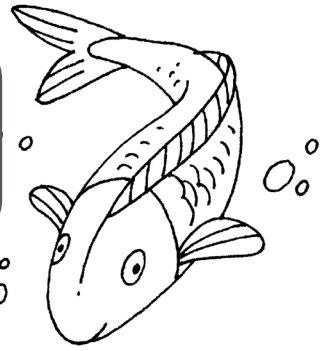

Where do these animals live? Fill in the boxes with the correct letters.

/ 6

A On land

B In water

C On land and in water

© Dickens Publishing Ltd

J. Look at the pictures. Circle the correct answer.

/10

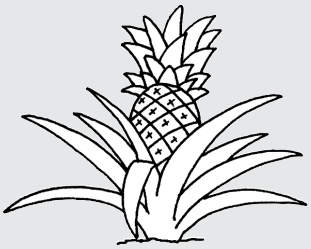

banana plant | pineapple plant

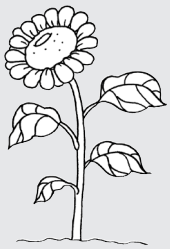

sunflower plant | coconut tree

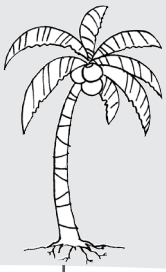

coconut tree | lemon tree

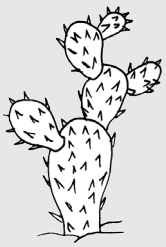

cactus | banana plant

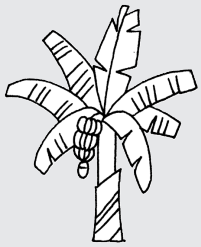

banana plant | lemon tree

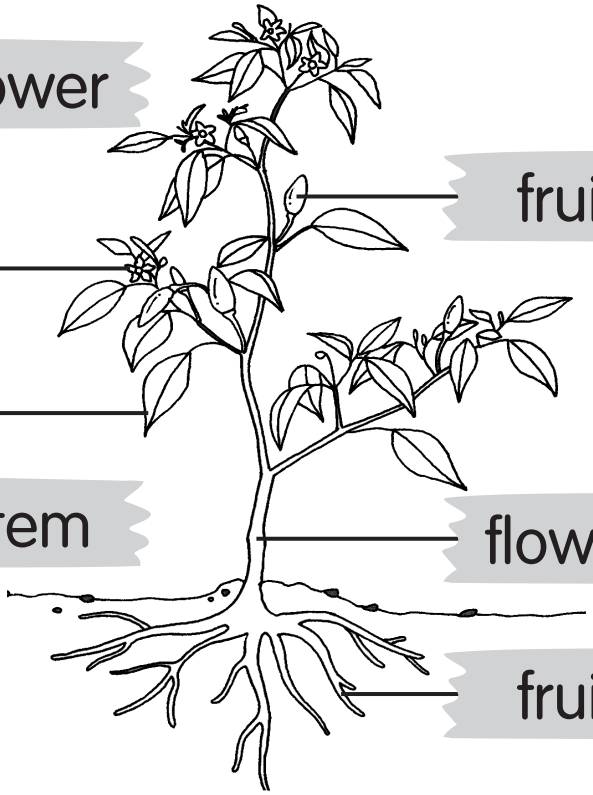

roots | flower

fruit | leaf

leaf | stem

flower | stem

fruit | roots

© Dickens Publishing Ltd

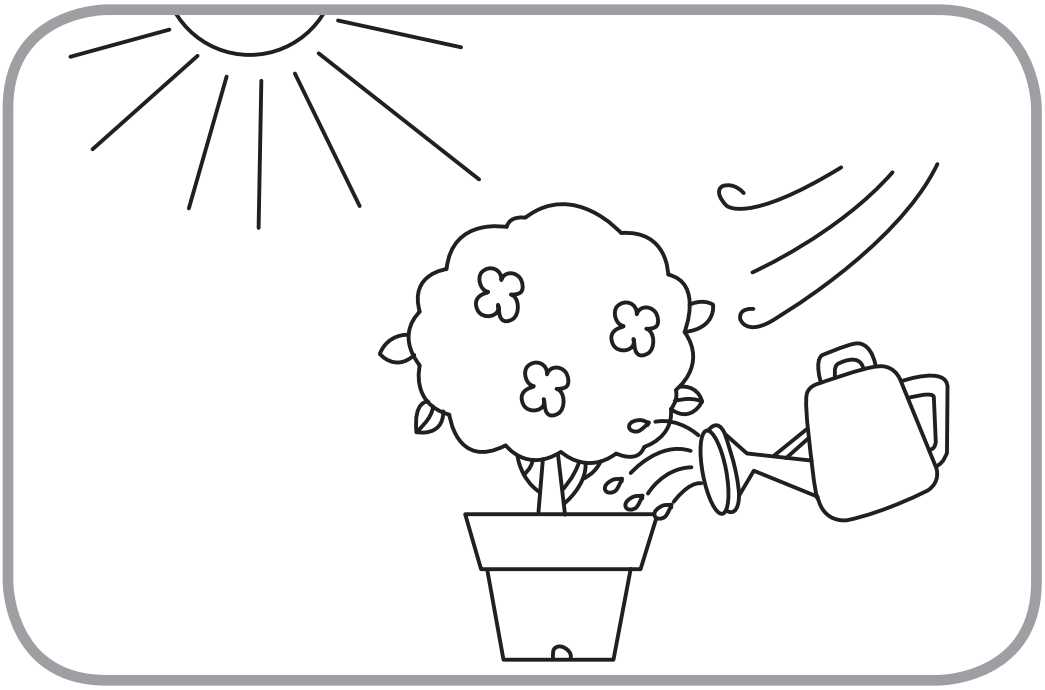

K. **Look at the picture. Fill in the blanks correctly.**
Then, tick (✓) the plants that will grow well.

/5

Plants need _____, _____ and

_____ to grow well.

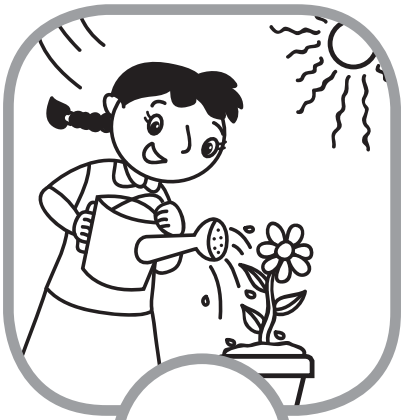

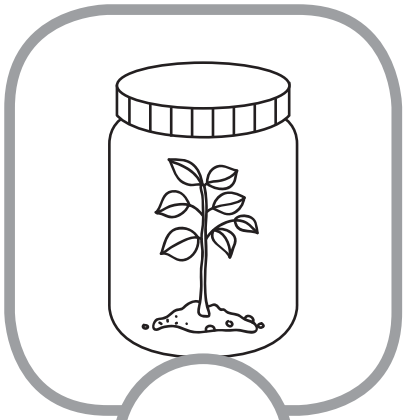

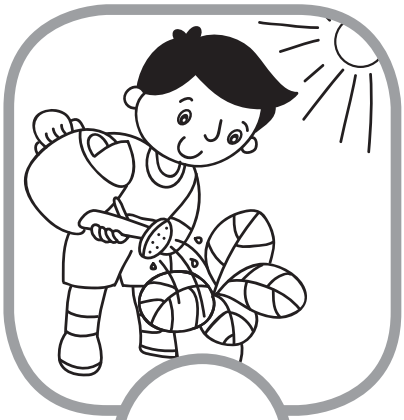

© Dickens Publishing Ltd

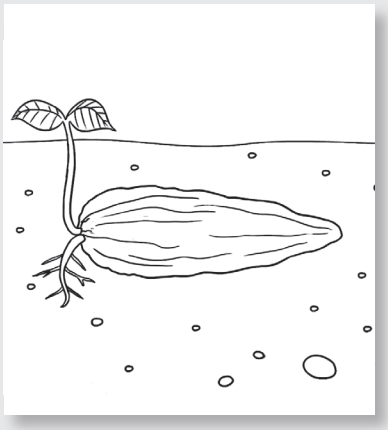

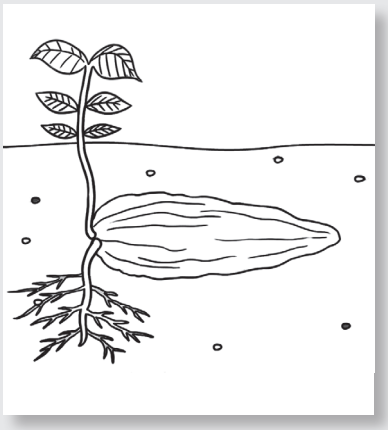

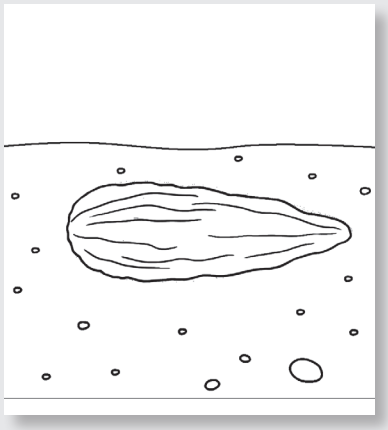

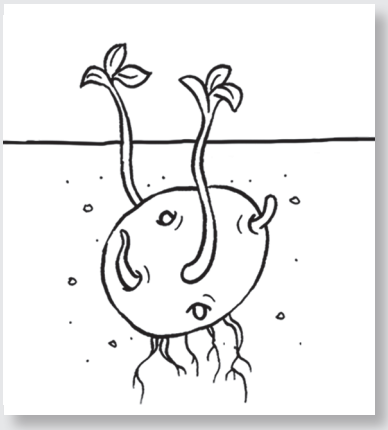

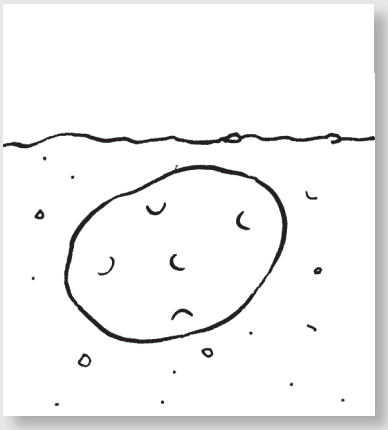

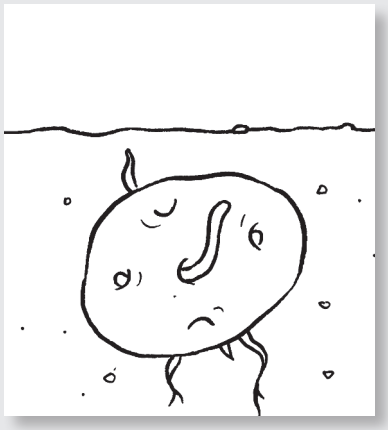

L. How do plants grow? Arrange the pictures in the correct order. Write 1, 2, or 3 in each box.

/6

© Dickens Publishing Ltd

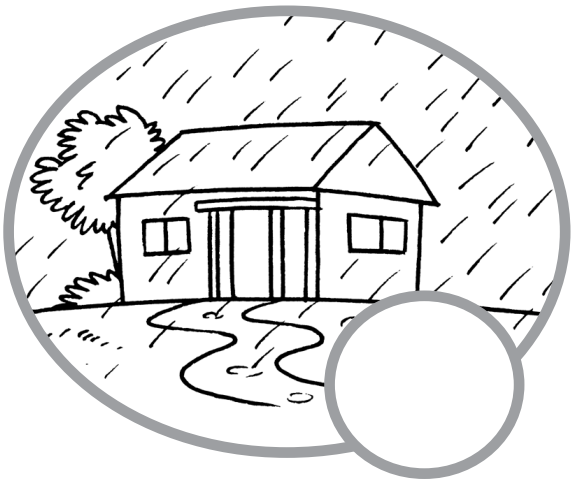

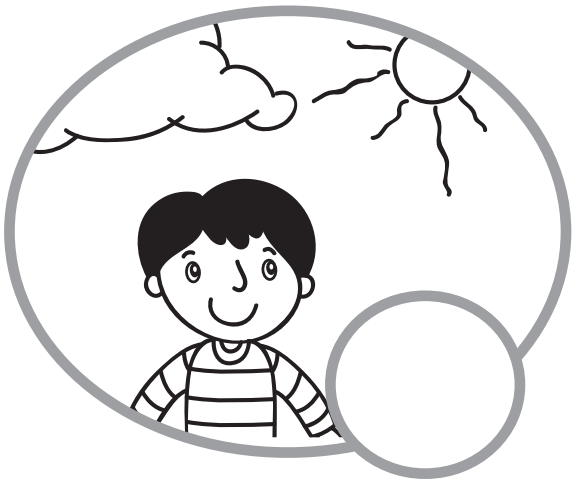

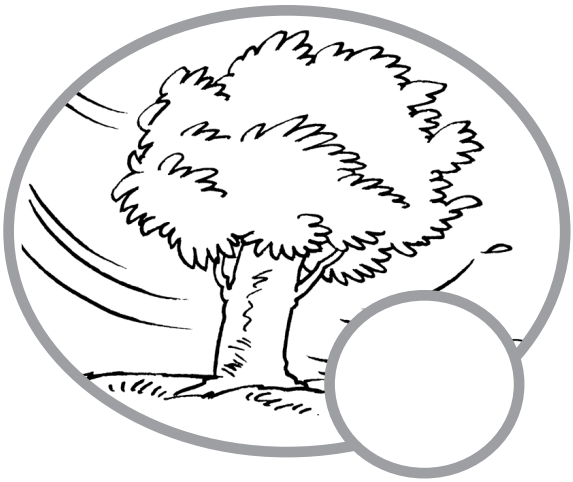

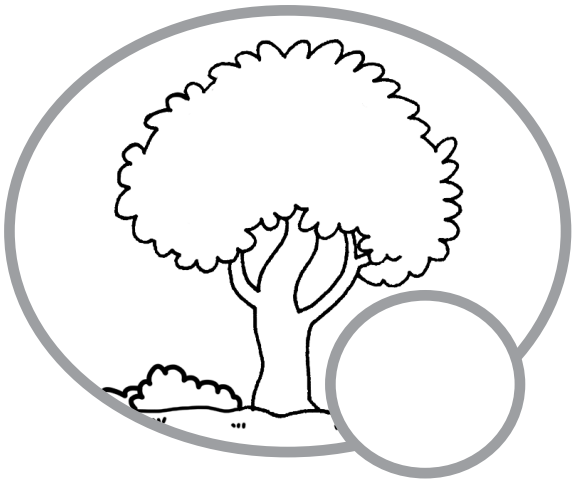

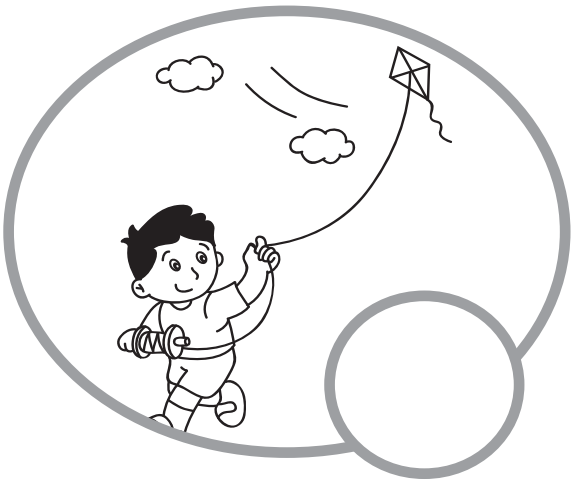

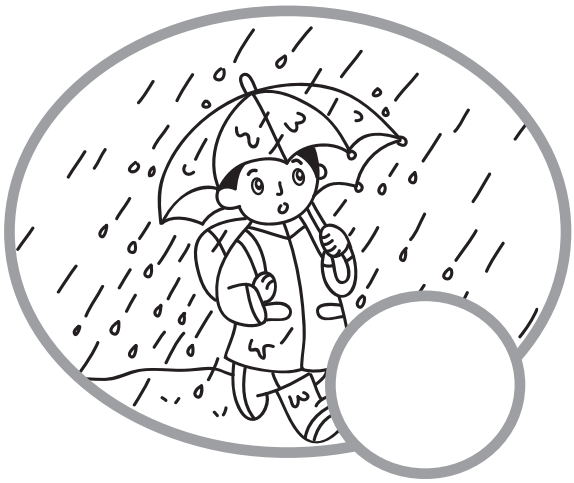

M. Which pictures show rain? Draw ☺.
Which pictures show the wind is strong? Draw ☹.

© Dickens Publishing Ltd

N. Match correctly.

8

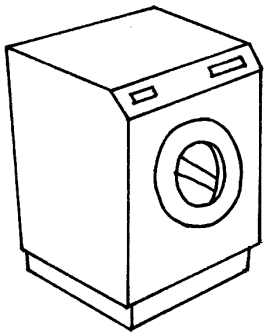

fan

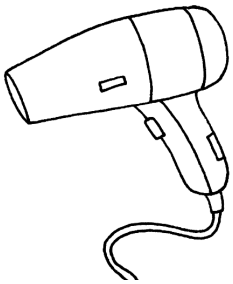

hairdryer

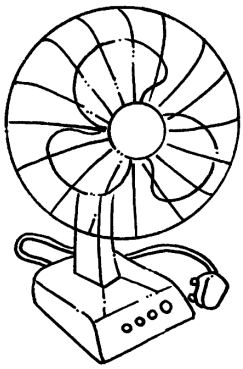

washing machine

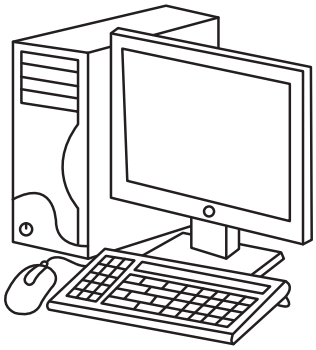

computer

keyboard

mouse

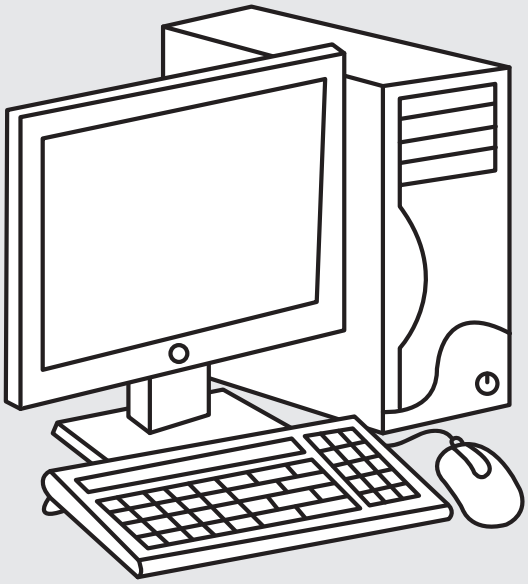

CPU (Central Processing Unit)

monitor

© Dickens Publishing Ltd