Midterm
Progressive Assessment

K2 Character Education

Name: _____

Class: _____

/100

© Dickens Publishing Ltd

A. Which child is kind to animals? Circle the correct answer based on each picture.

/ 8

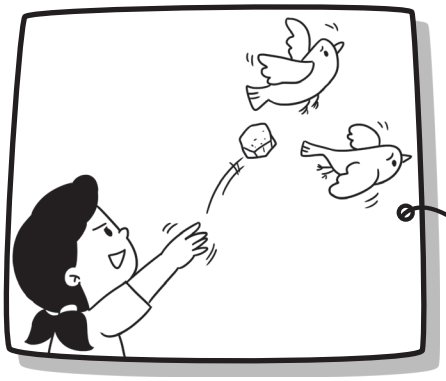

The girl is kind to the animals.

The girl is not kind to the animals.

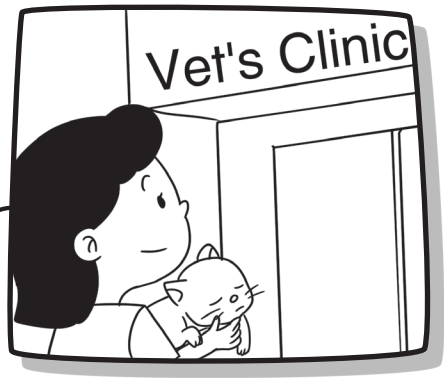

The girl is kind to the animals.

The girl is not kind to the animals.

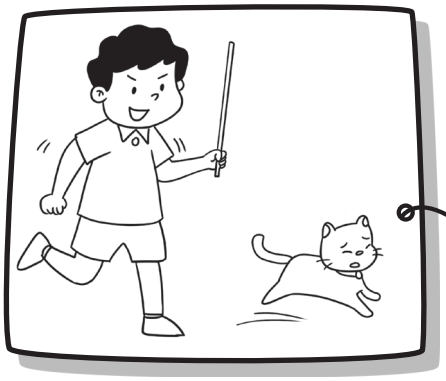

The boy is kind to the animals.

The boy is not kind to the animals.

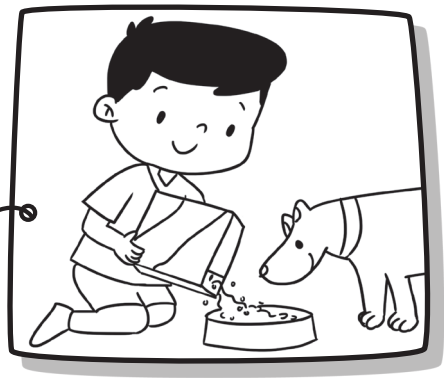

The boy is kind to the animals.

The boy is not kind to the animals.

© Dickens Publishing Ltd

B. Fill in the blanks with the correct words to complete the sentences below.

/10

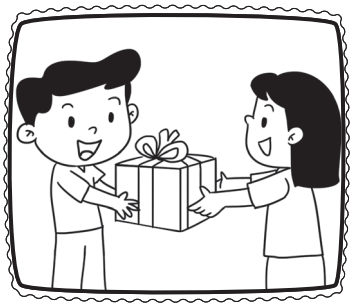

1. Toby is _____ with his gift.

angry happy

2.

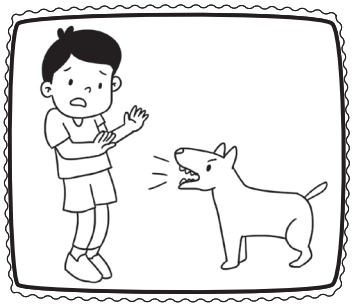

Tom is _____ of the dog.

sad scared

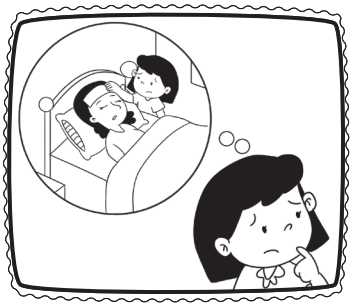

3. Olivia is _____ about her mother.

worried scared

4.

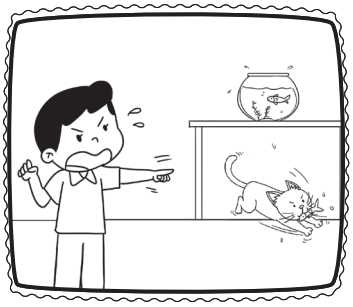

Lee is _____ with his cat.

worried angry

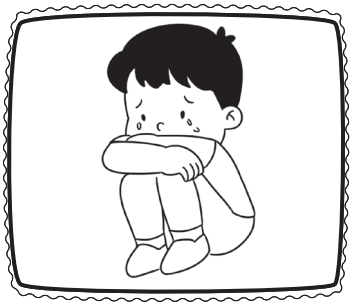

5. Greg is _____ and he is crying.

happy sad

© Dickens Publishing Ltd

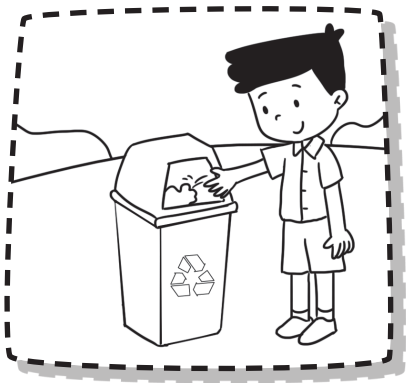

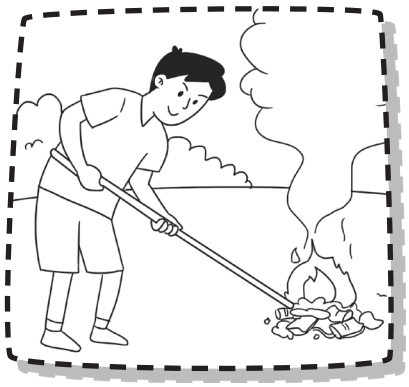

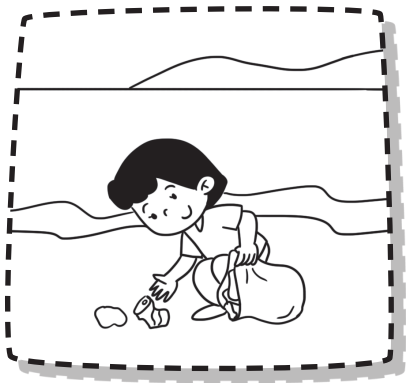

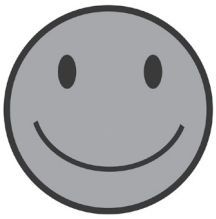

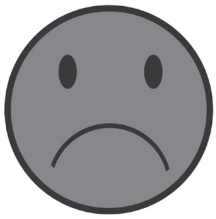

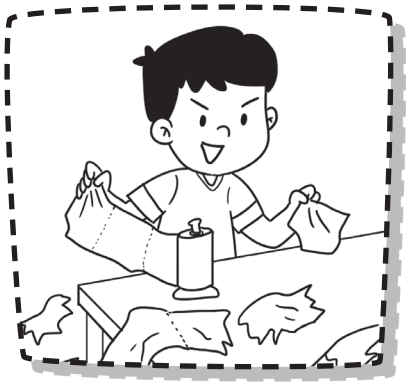

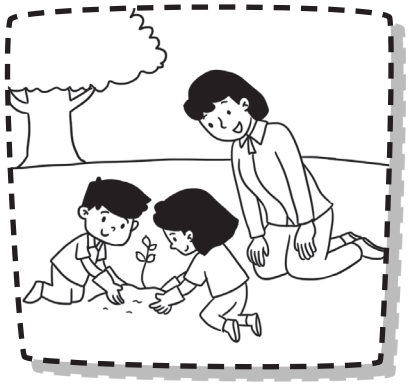

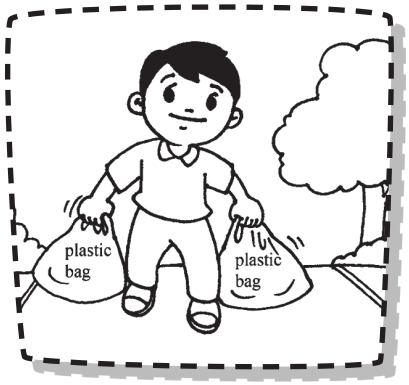

C. Is each person taking care of the environment? Match to the ☺ if 'Yes'. Match to the ☹ if 'No'.

© Dickens Publishing Ltd

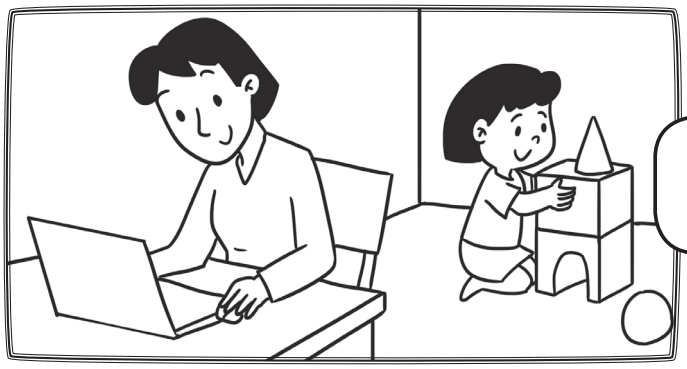

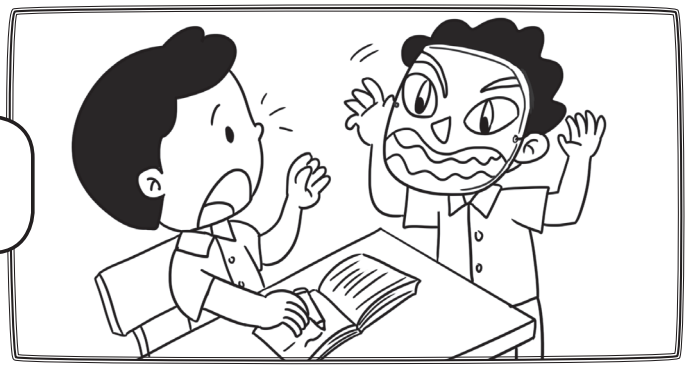

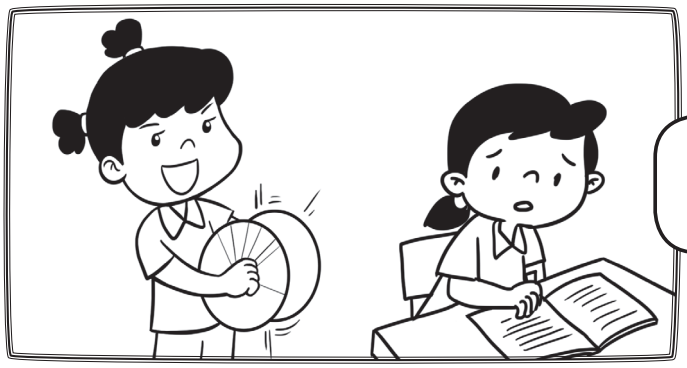

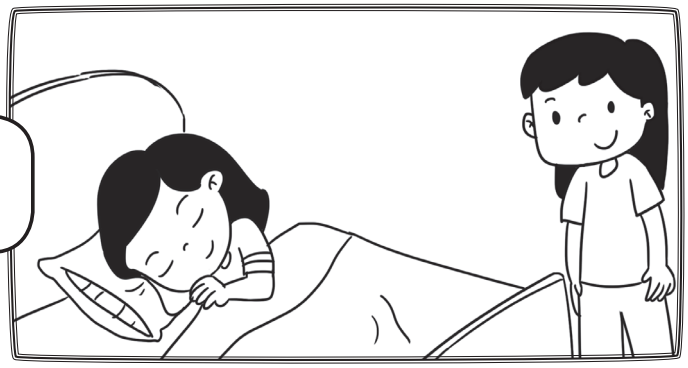

D. Are the children disturbing others? If 'Yes', put a cross (X). If 'No', put a tick (√).

/ 8

© Dickens Publishing Ltd

E. Can you identify the festivals celebrated in each picture? Underline the correct words to complete the sentences.

/ 8

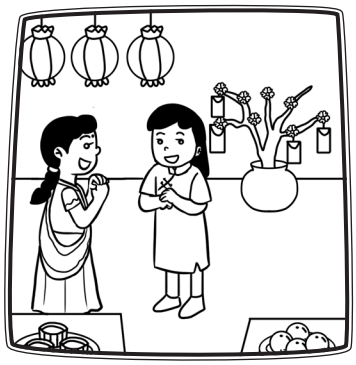

Devi visits Mei Ling on Deepavali / Chinese New Year.

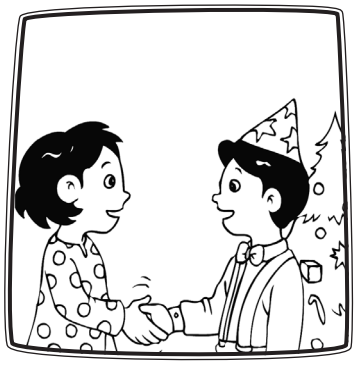

Eric invites Siti to his Christmas / Hari Raya open house.

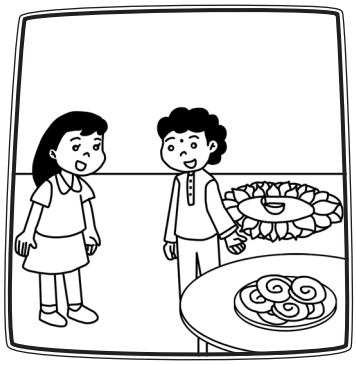

Raj welcomes Lina to his house on Christmas / Deepavali.

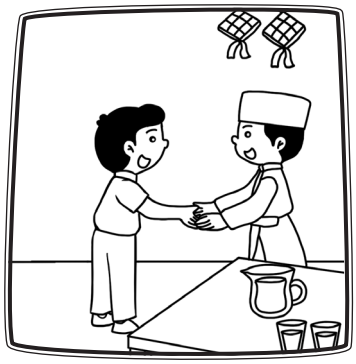

Ali invites Chee Wei to his open house during Hari Raya / Chinese New Year.

© Dickens Publishing Ltd

F. Who respects the places of worship? Write the letters in the space given below.

/ 8

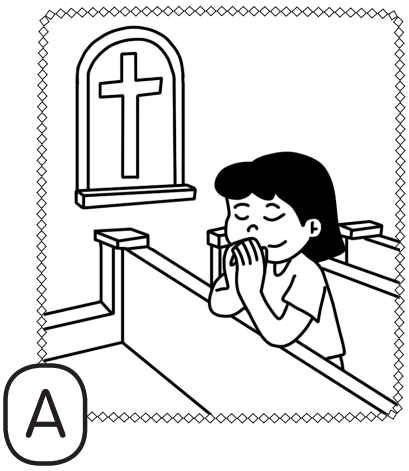
A

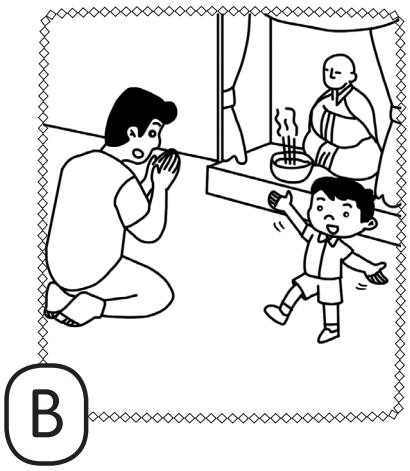
B

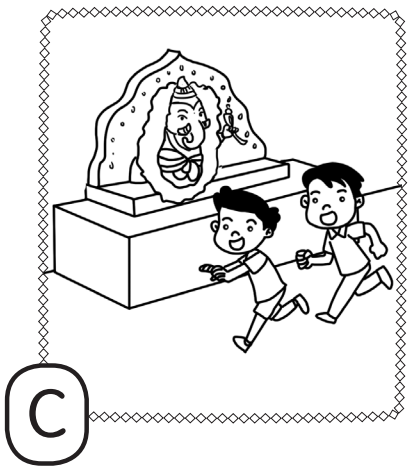
C

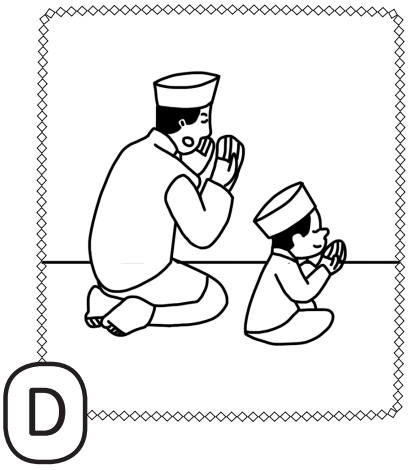
D

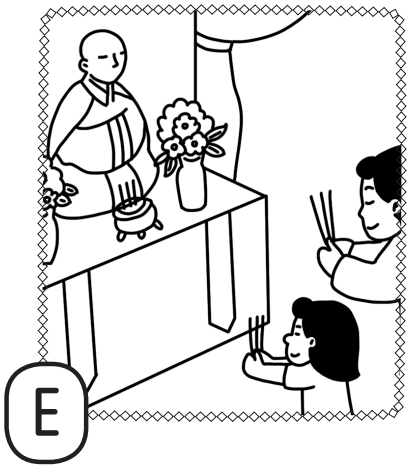
E

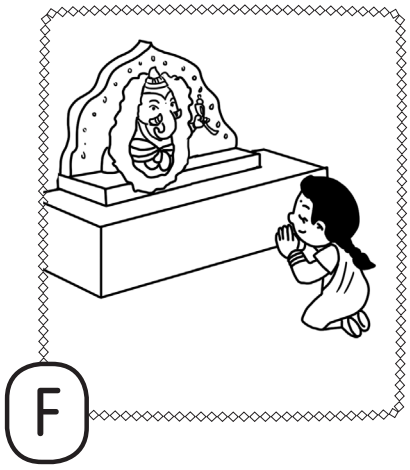
F

Respect places of worship

© Dickens Publishing Ltd

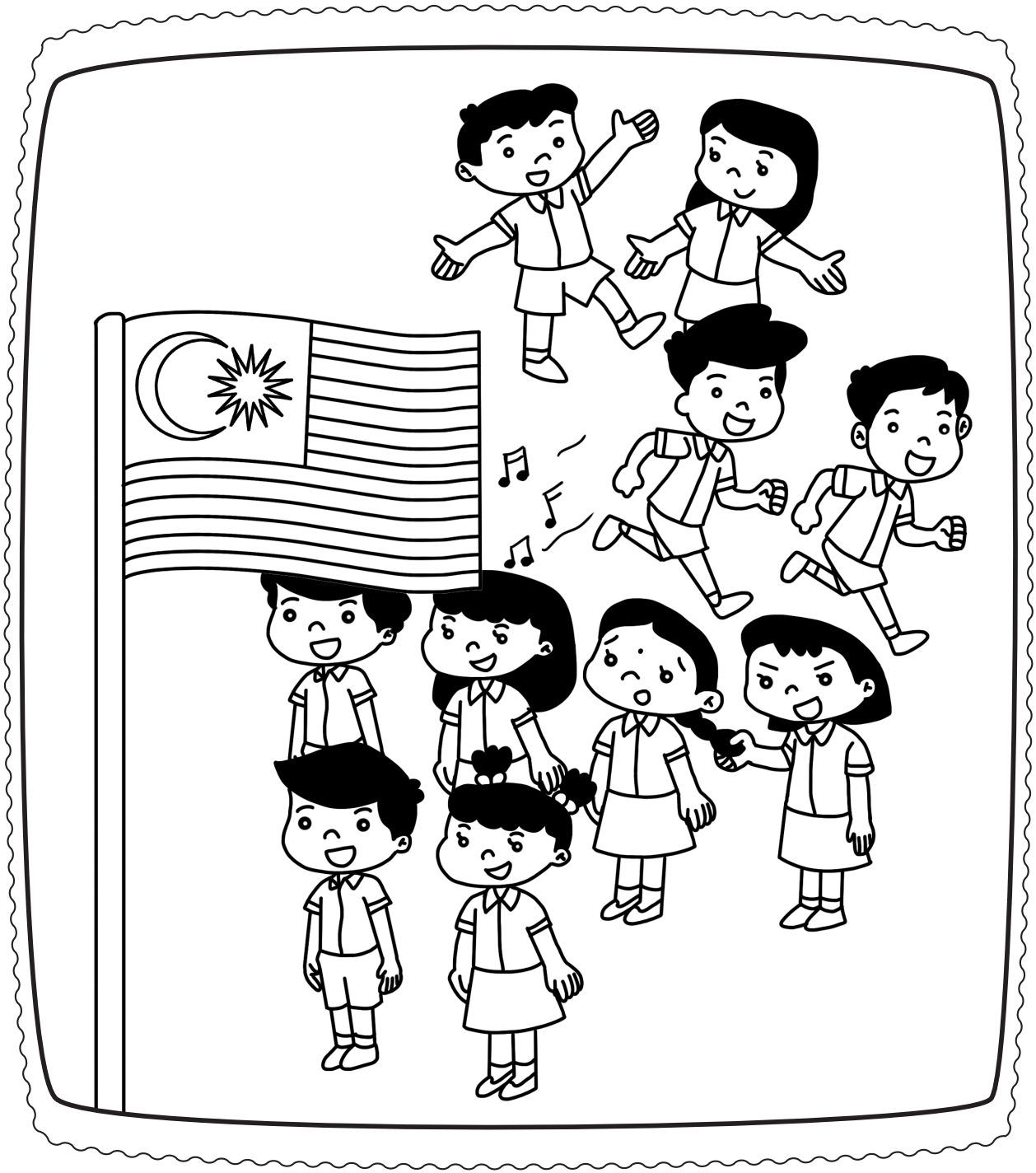

G. The national flag is being raised and the national anthem is being played. Circle the children who are respecting the national anthem, and cross out (X) those who are not.

/20

© Dickens Publishing Ltd

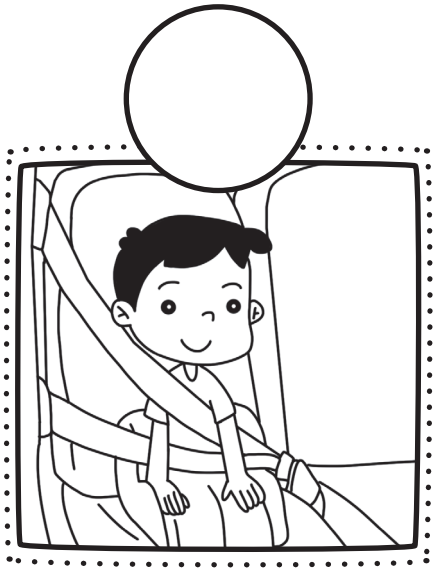

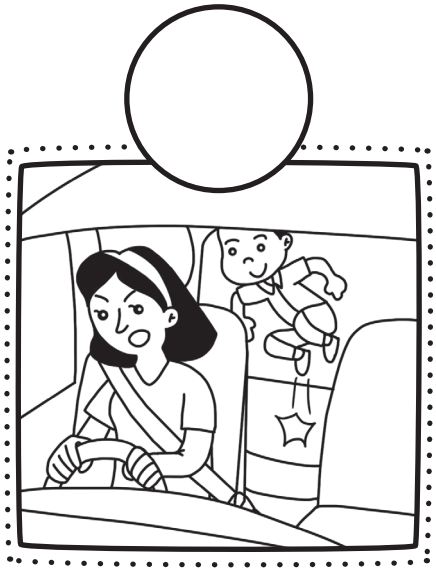

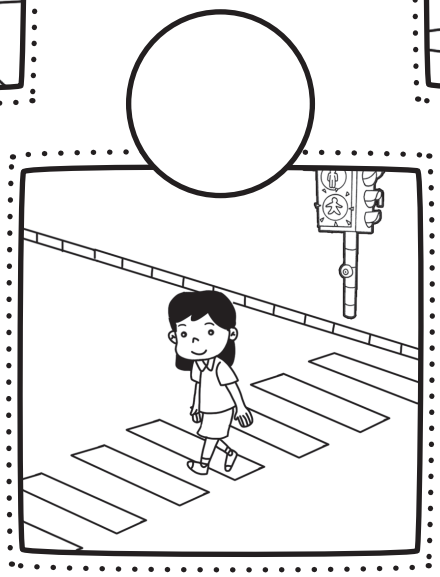

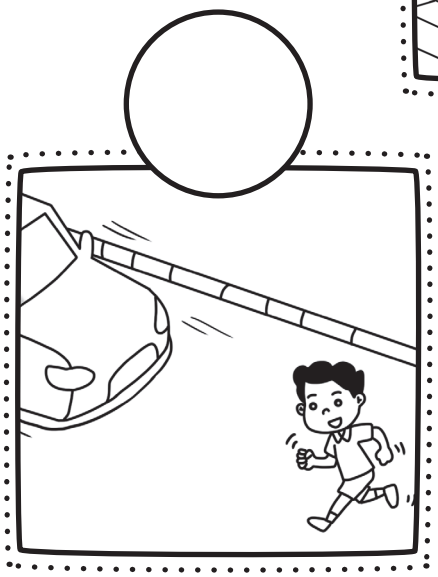

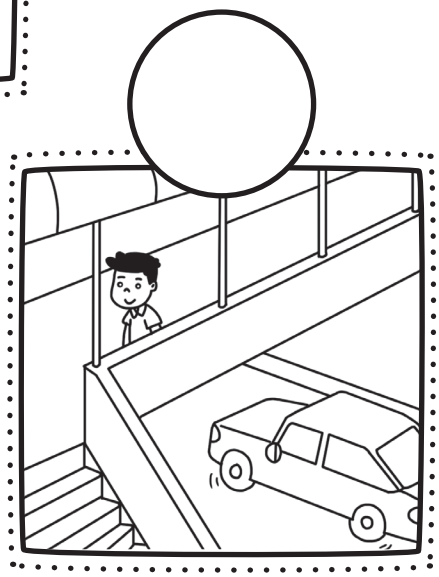

H. Are the children staying safe on the road? If yes, draw a ☆ in the space given below.

/ 6

© Dickens Publishing Ltd

1. Is each child staying safe? Put a tick (√) in the 'Yes' or 'No' boxes accordingly.

/10

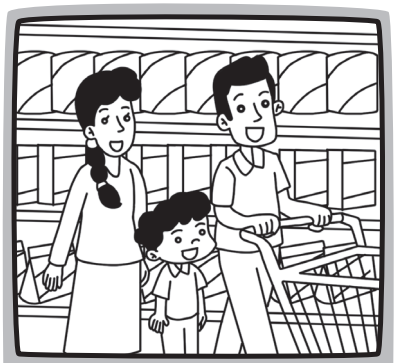

Yes	
No	

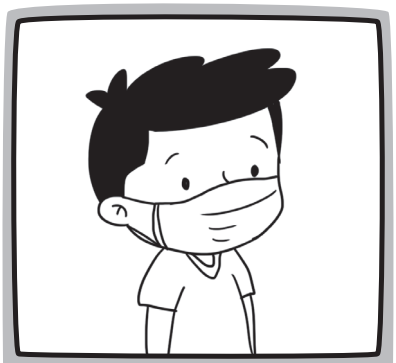

Yes	
No	

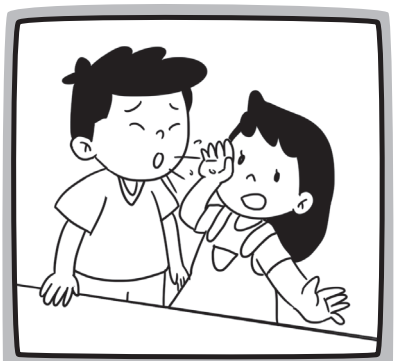

Yes	
No	

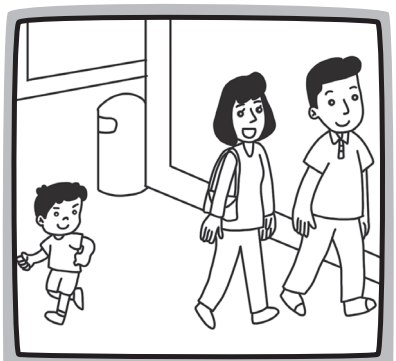

Yes	
No	

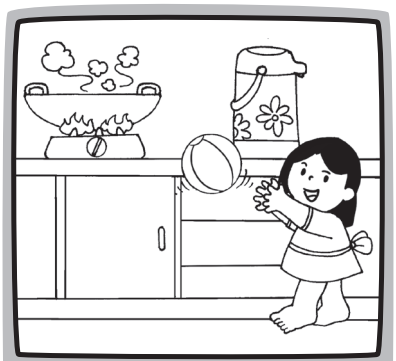

Yes	
No	

© Dickens Publishing Ltd

J. Match the things to the correct recycle bins.

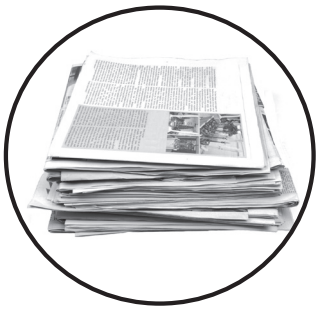

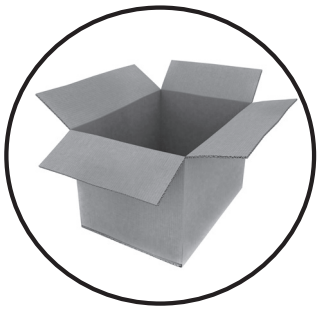

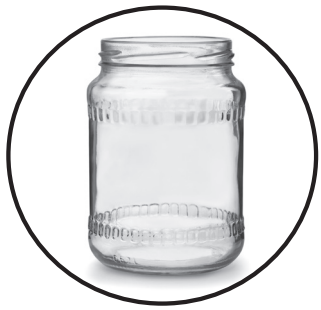

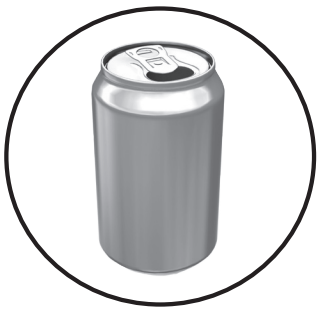

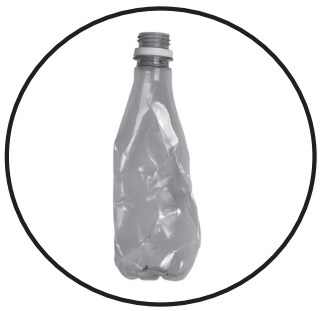

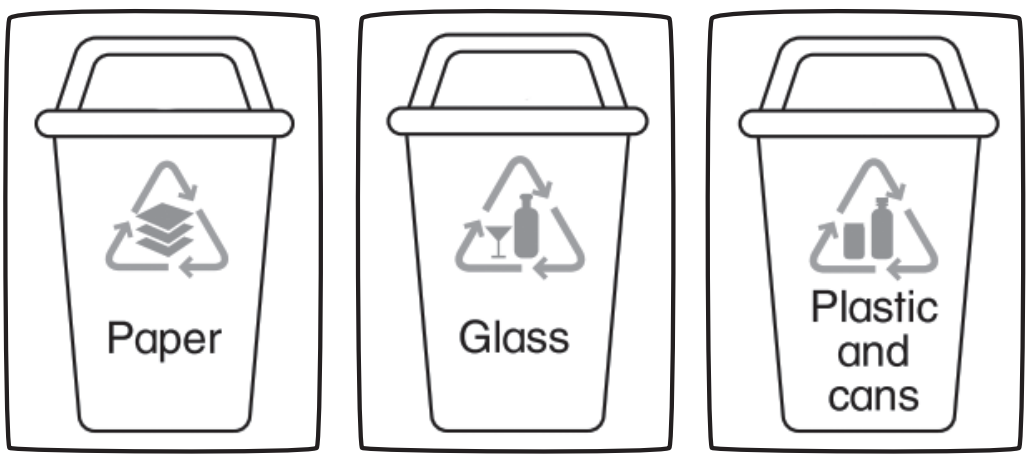

/10

© Dickens Publishing Ltd